White to move. Can you find the checkmatae in one move?

A.

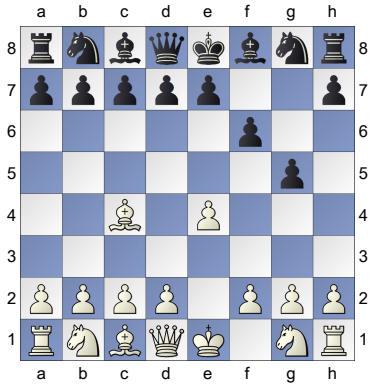

B.

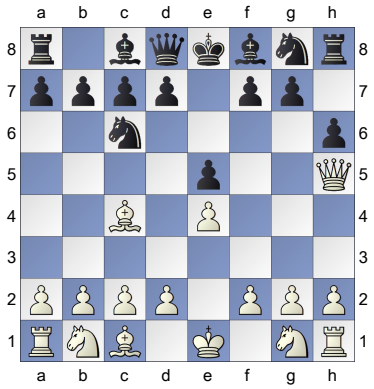

C.

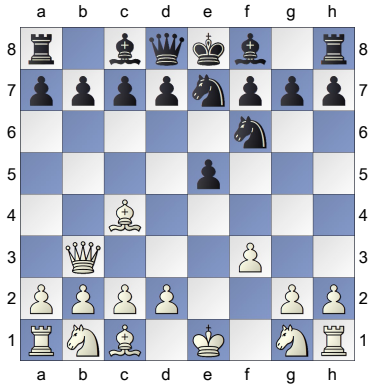

D.

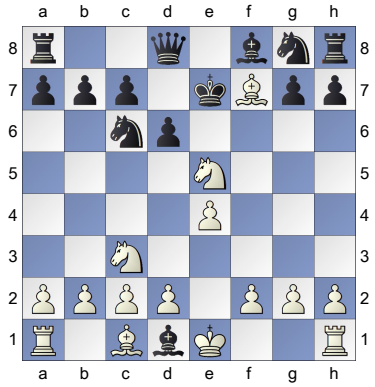

E.

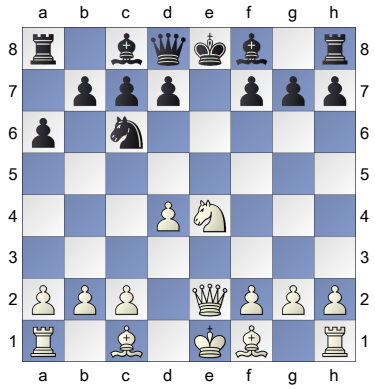

F.

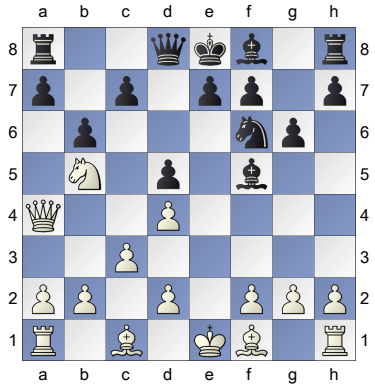

G.

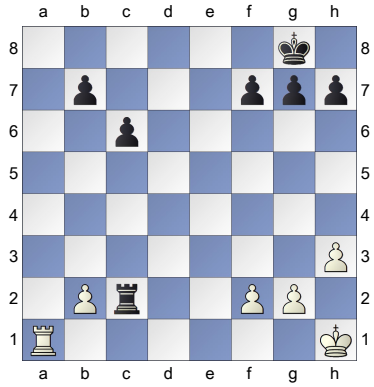

H.

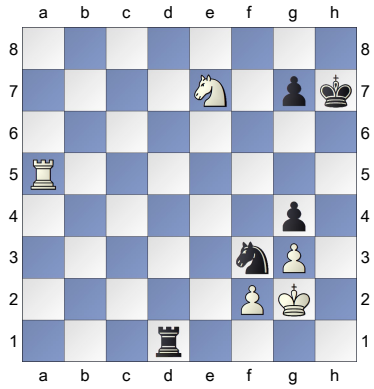

I.

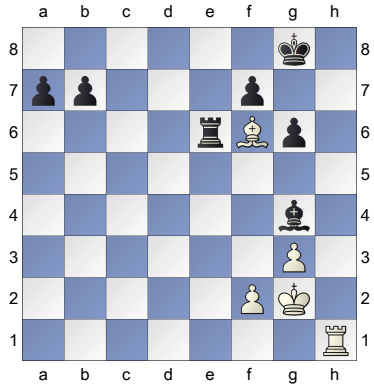

White to move. Can you find the checkmatae in one move?

J.

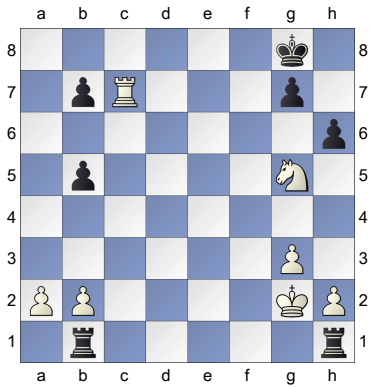

M.

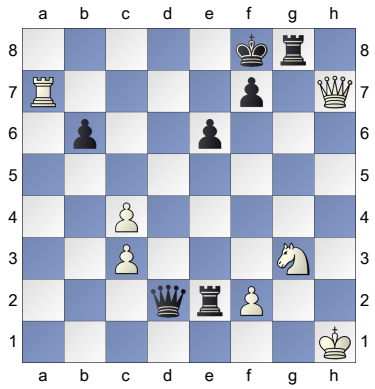

P.

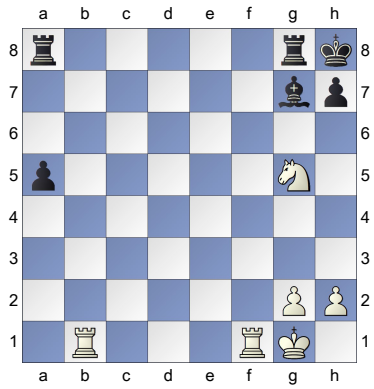

K.

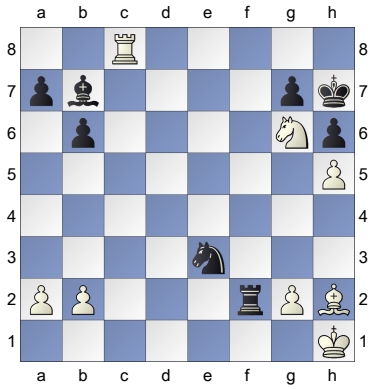

N.

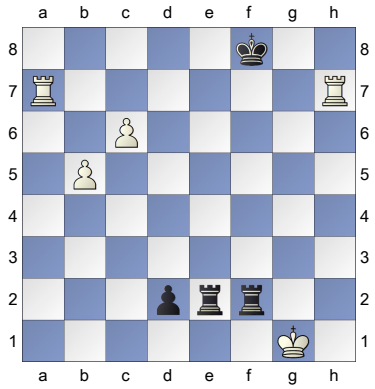

Q.

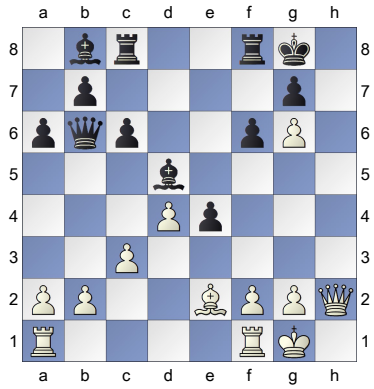

L.

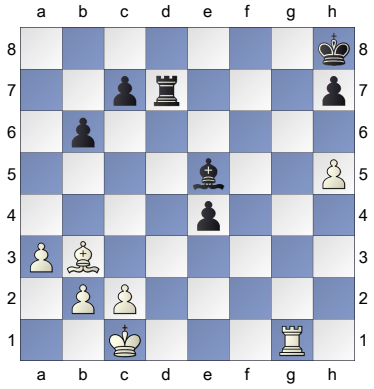

O.

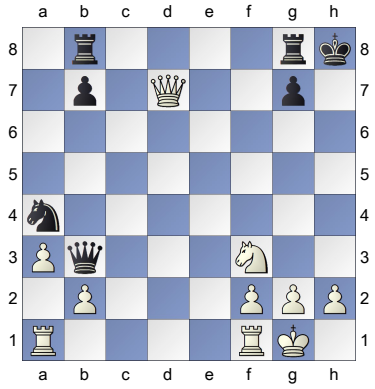

R.

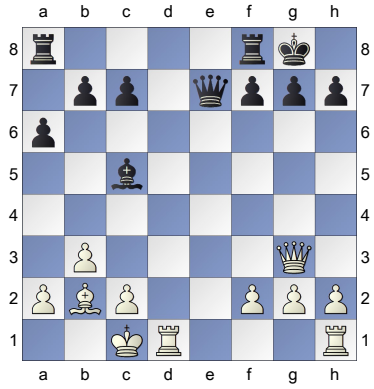

1.Rg4

White to move. Can you find the checkmatae in one move?

S.

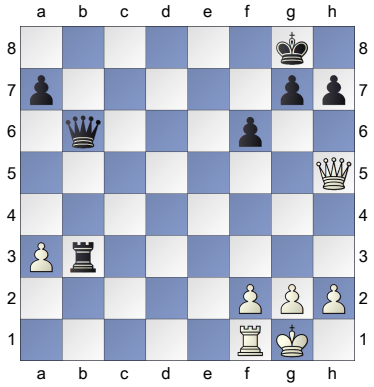

V.

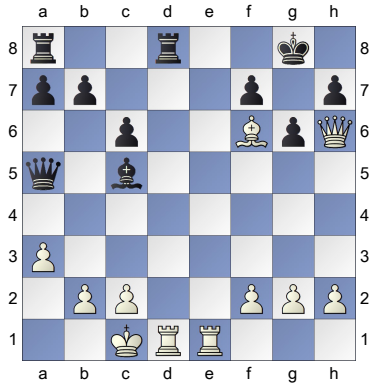

Y.

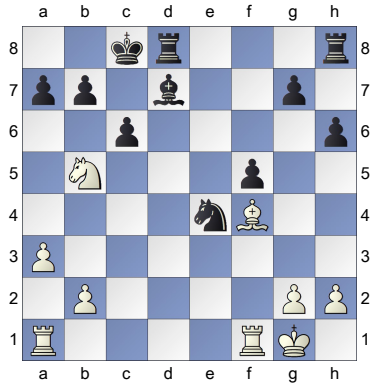

T.

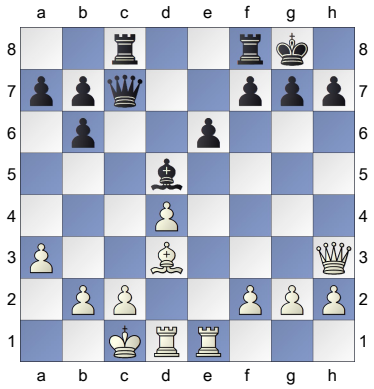

W.

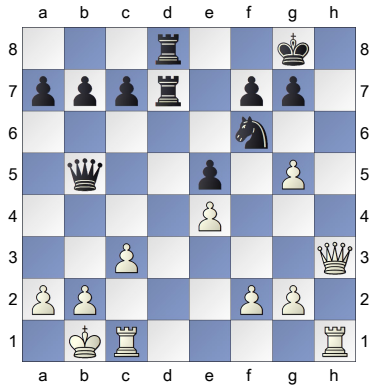

Z.

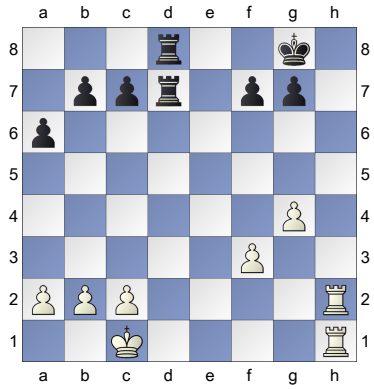

U.

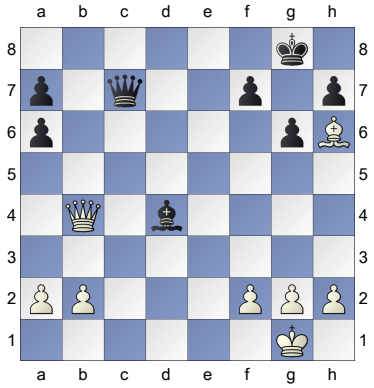

X.

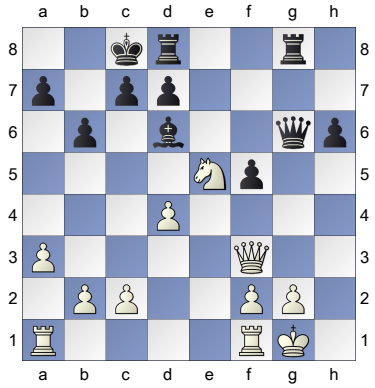

Aa.

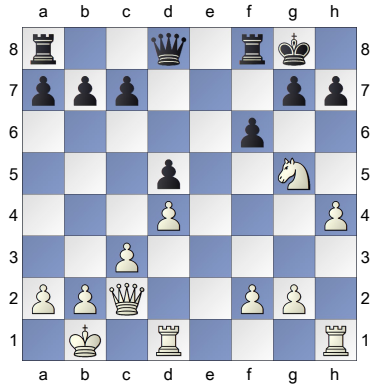

White to move. Can you find the checkmatae in one move?

Bb.

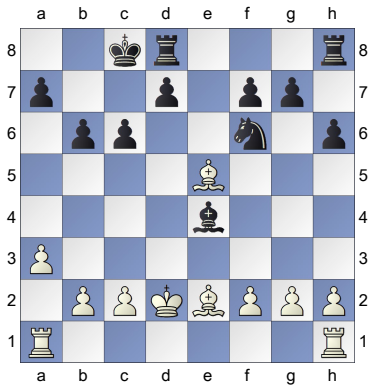

Ee.

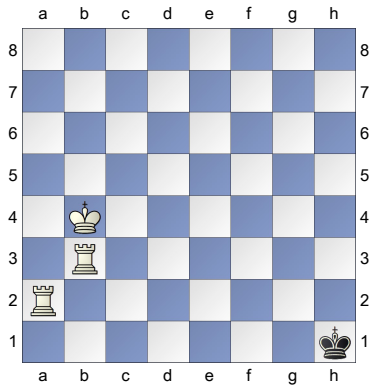

Hh.

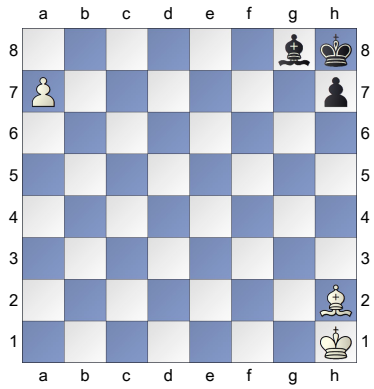

Cc.

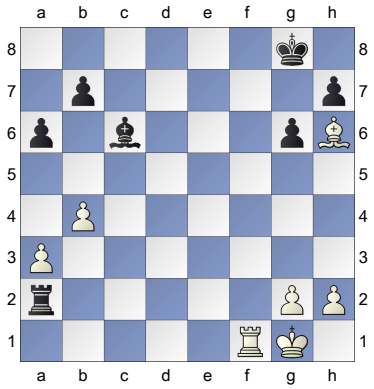

Ff.

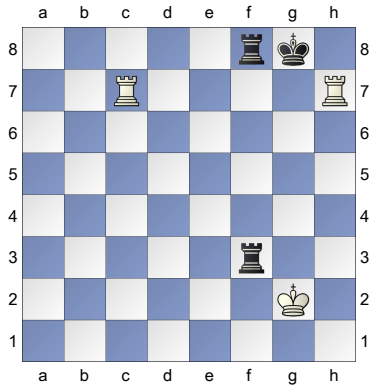

Ii.

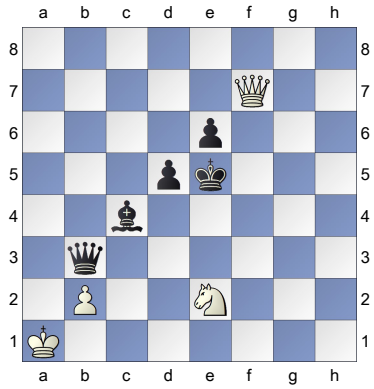

Dd.

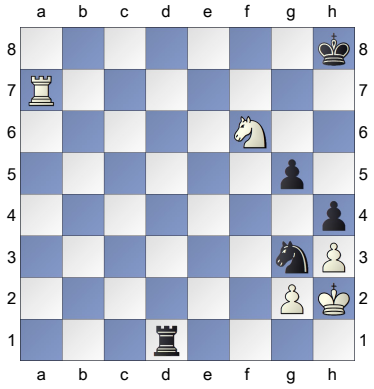

Gg.

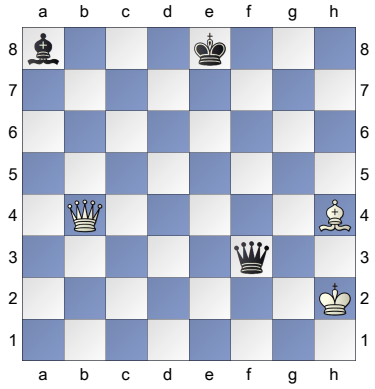

Jj.

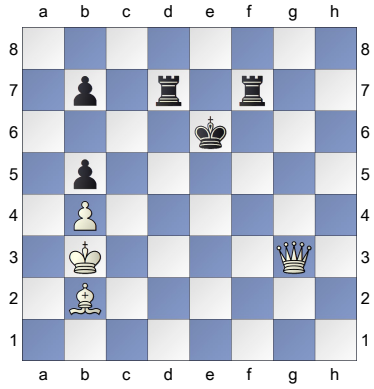