Name _____

Match the analog clock with the digital time.

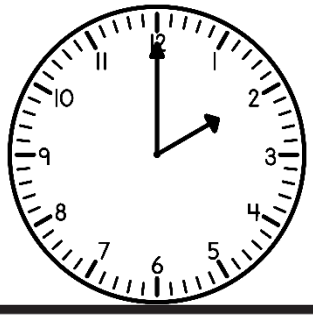		**5:00**
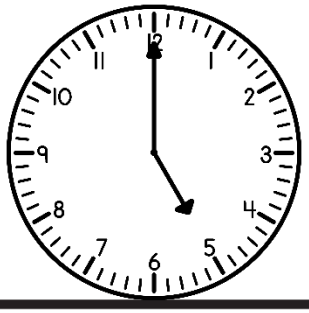		**7:00**
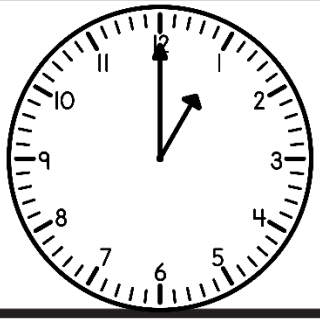		**2:00**
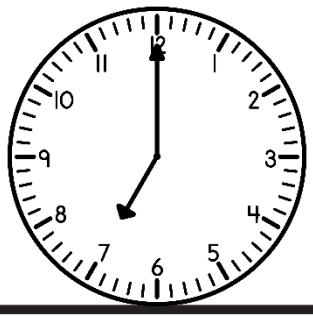		**10:00**
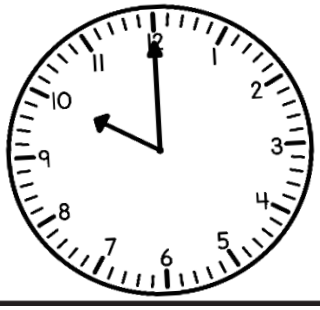		**1:00**

© 2025 https://www.LearningWorkroom.com
Clipart by https://www.teacherspayteachers.com/store/hidesys-clipart