Name …….. Date ……..

# Elapsed Time.

Draw and write the times to show 1 hour earlier and 1 hour later than the time shown on the clock in the middle.

## 2 o' clock

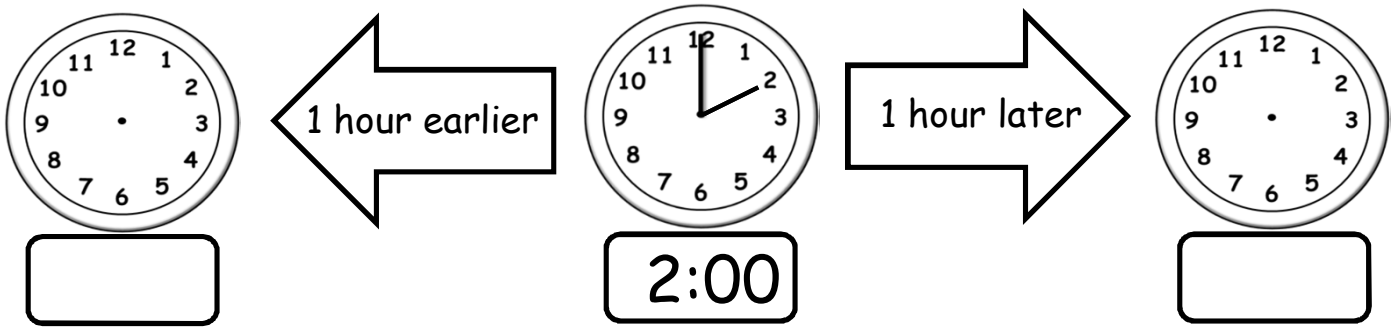

…… …….

## 4 o' clock

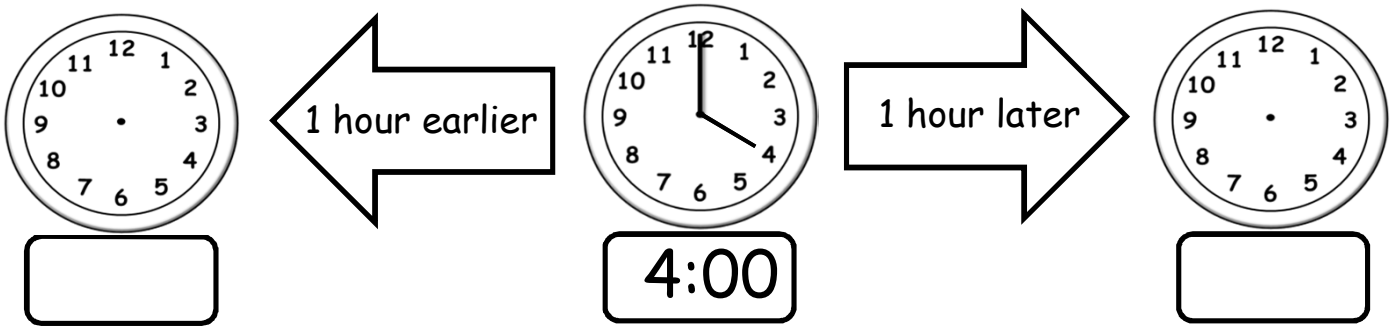

…… …….

## 7 o' clock

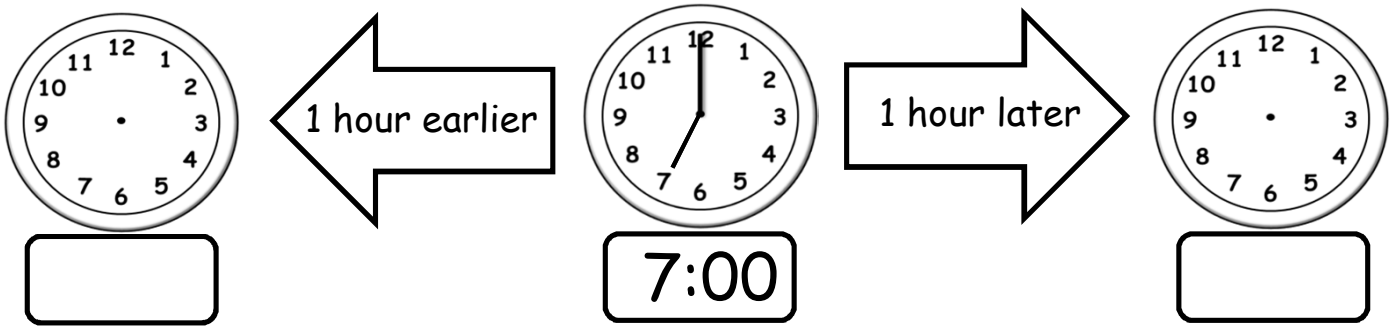

…… …….

## 10 o' clock

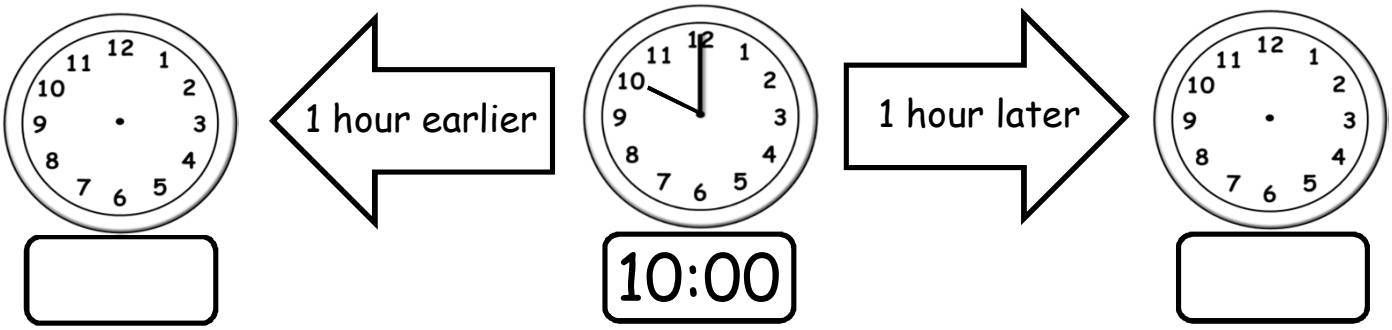

…… …….

©123 Math www.123math.co.uk

Name …….. Date ……..

# Elapsed Time.

Draw and write the times to show 1 hour earlier and 1 hour later than the time shown on the clock in the middle.

## 3 o' clock

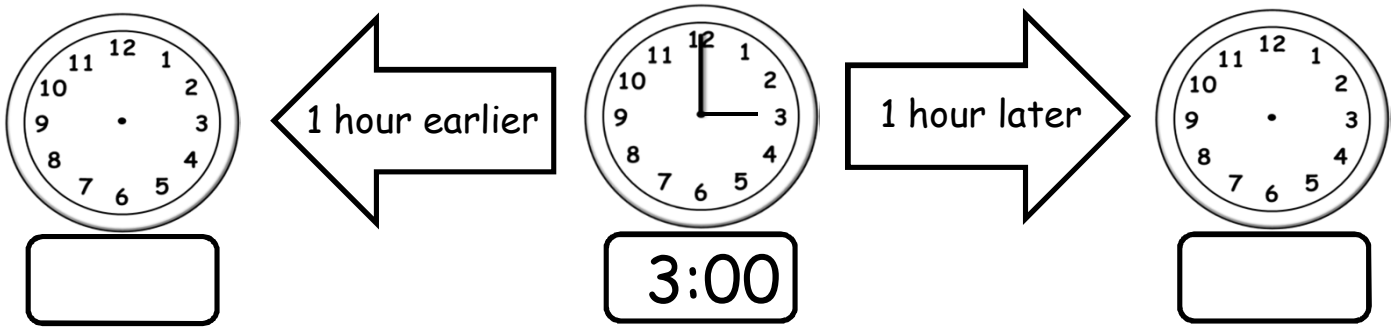

…… …….

## 6 o' clock

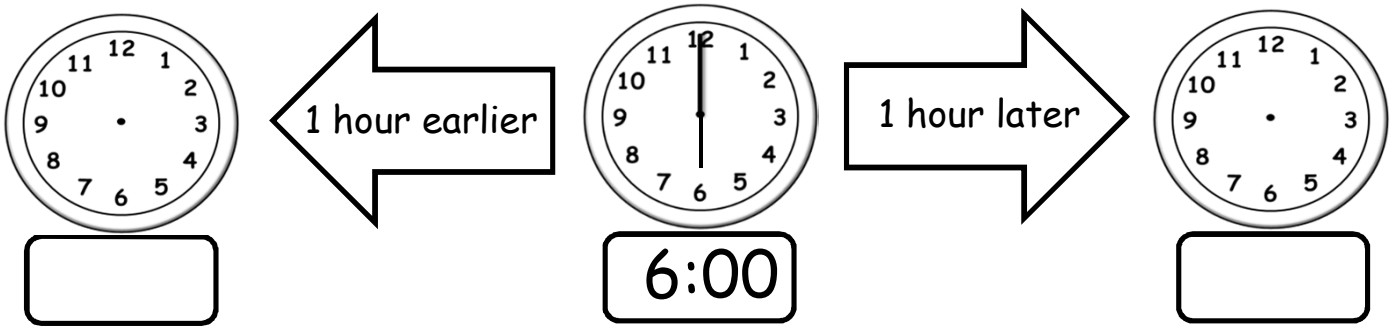

…… …….

## 8 o' clock

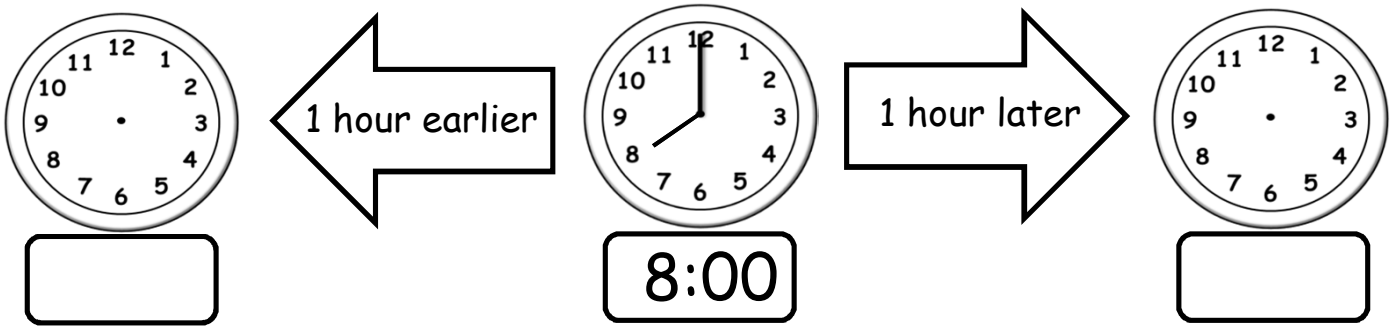

…… …….

## 11 o' clock

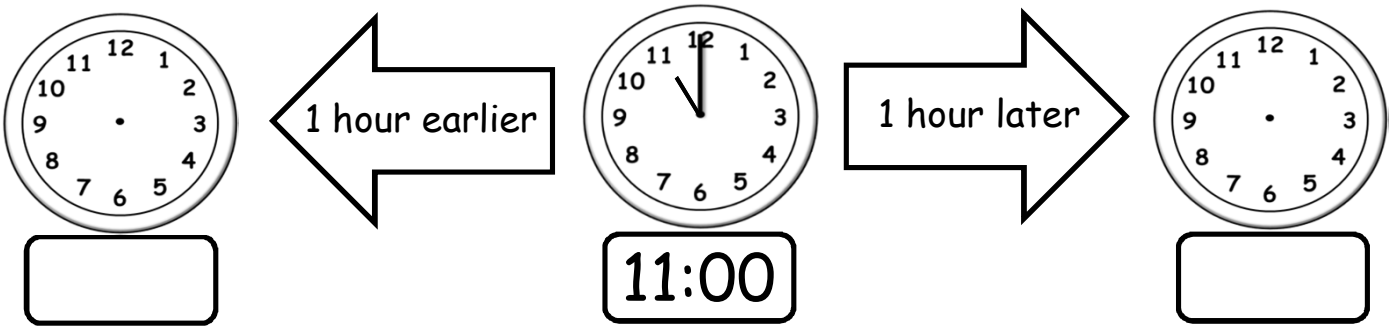

…… …….

©123 Math www.123math.co.uk

Name …….. Date ……..

# Elapsed Time.

Draw and write the times to show 1 hour earlier and 1 hour later than the time shown on the clock in the middle.

## half past 1

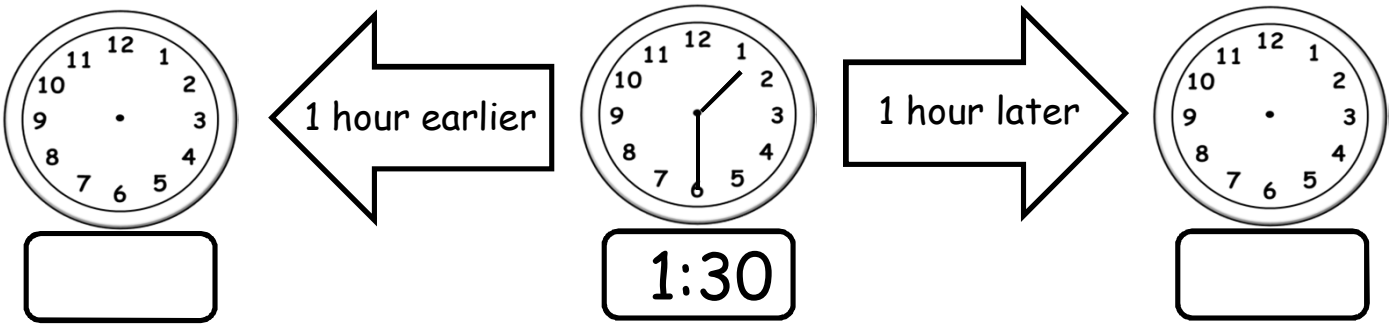

…… …….

## half past 3

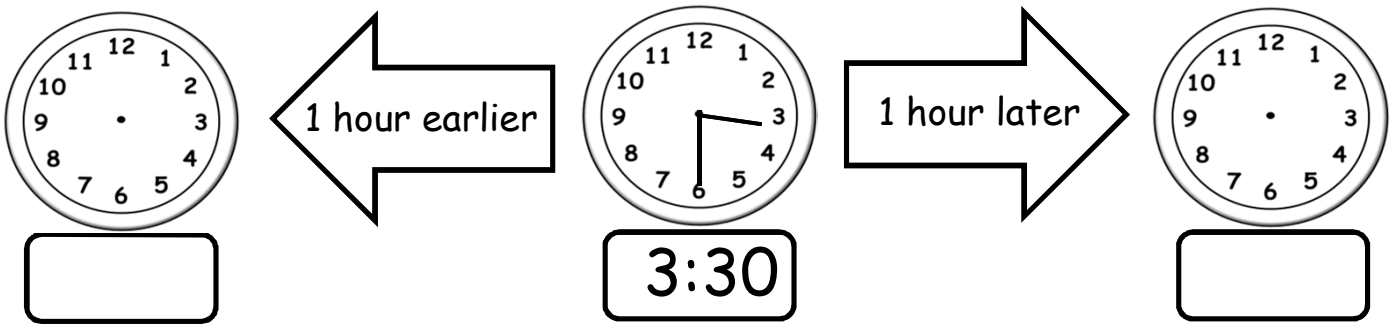

…… …….

## half past 9

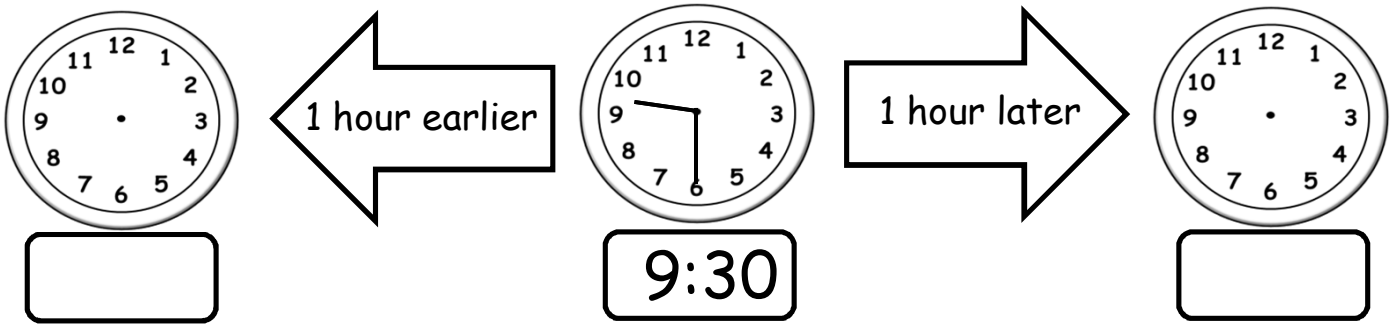

…… …….

## half past 12

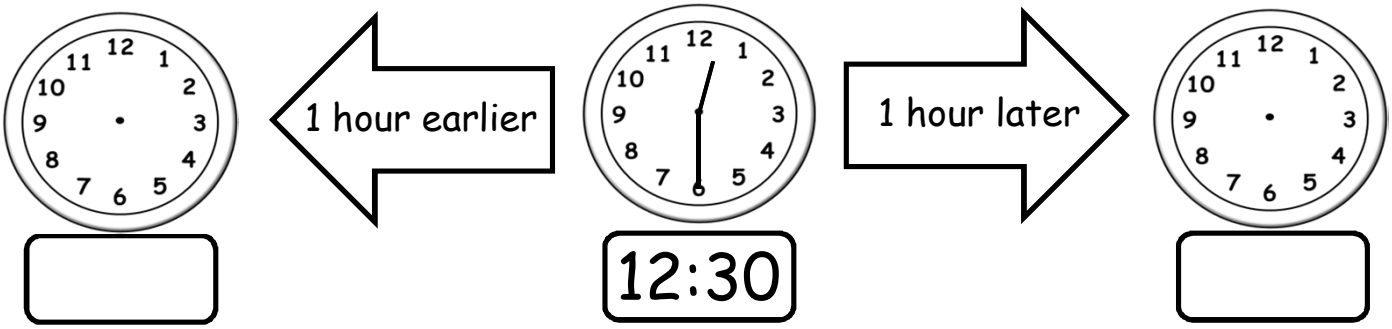

…… …….

©123 Math www.123math.co.uk

Name …….. Date ……..

# Elapsed Time.

Draw and write the times to show 1 hour earlier and 1 hour later than the time shown on the clock in the middle.

## half past 2

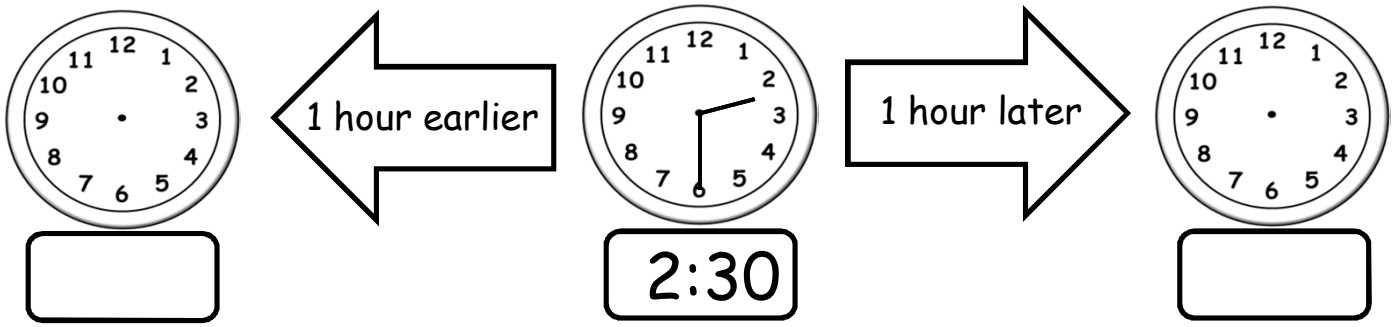

…… …….

## half past 5

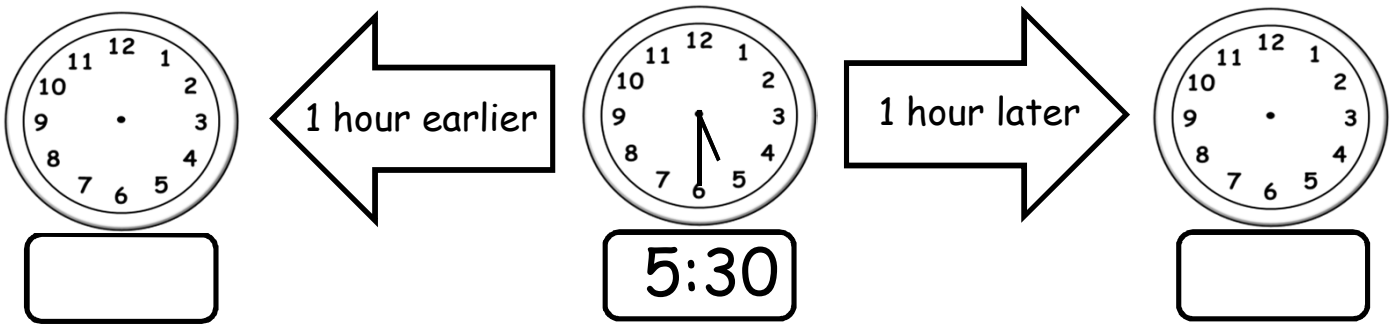

…… …….

## half past 8

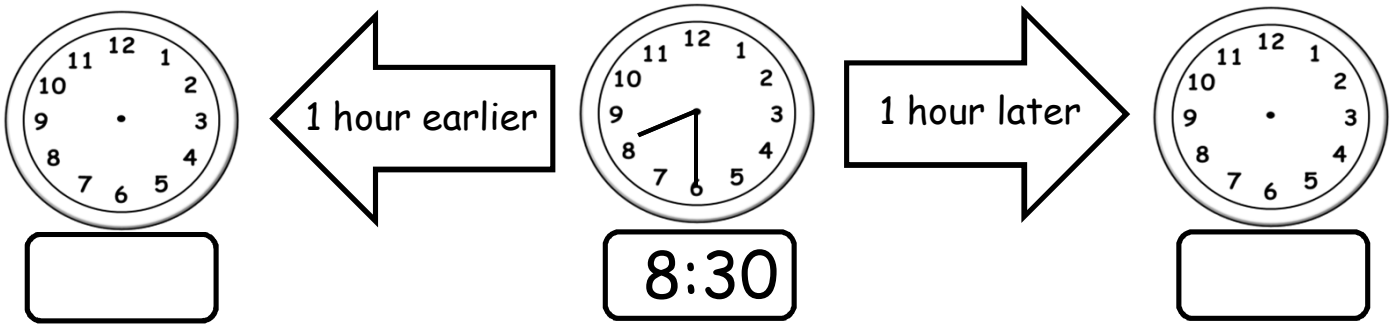

…… …….

## half past 11

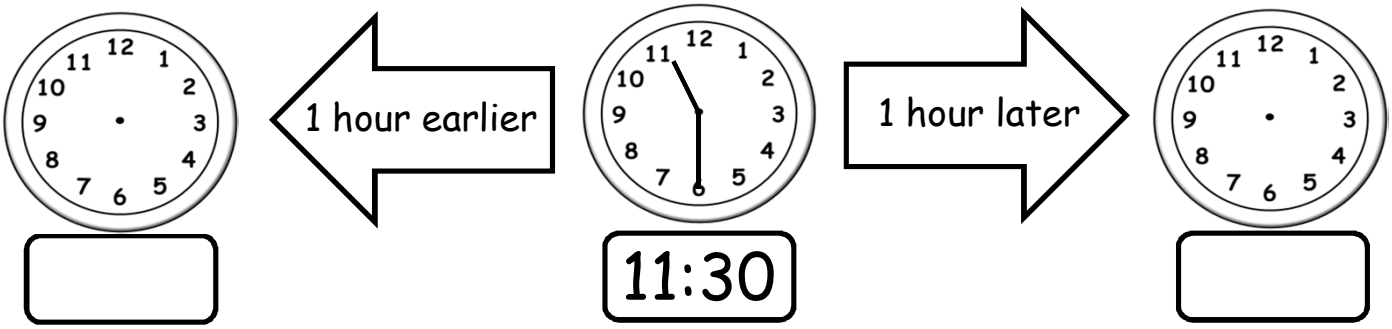

…… …….

©123 Math www.123math.co.uk

Name …….. Date ……..

# Elapsed Time.

Draw and write the times to show 1 hour earlier and 1 hour later than the time shown on the clock in the middle.

## 5 o' clock

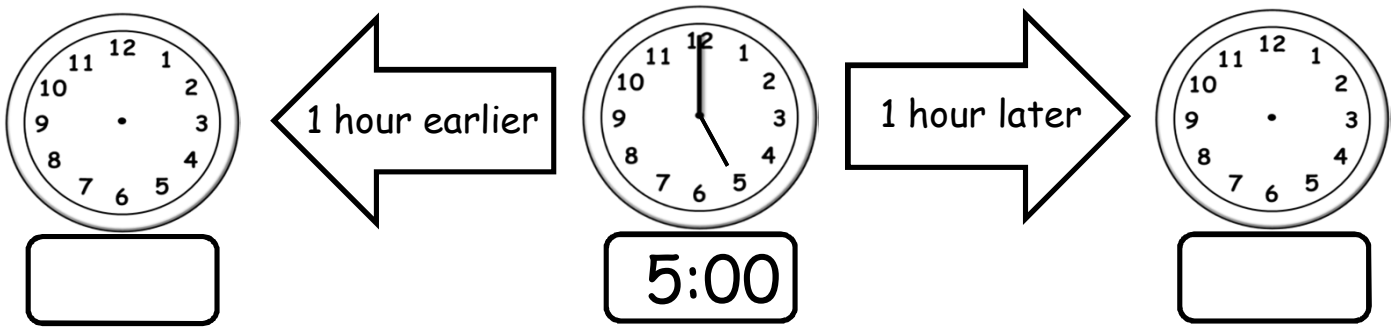

…… …….

## half past 4

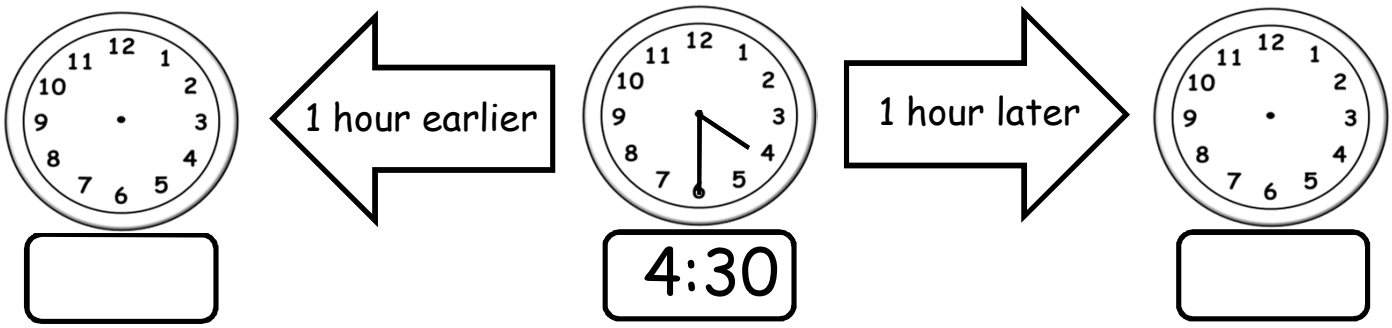

…… …….

## half past 7

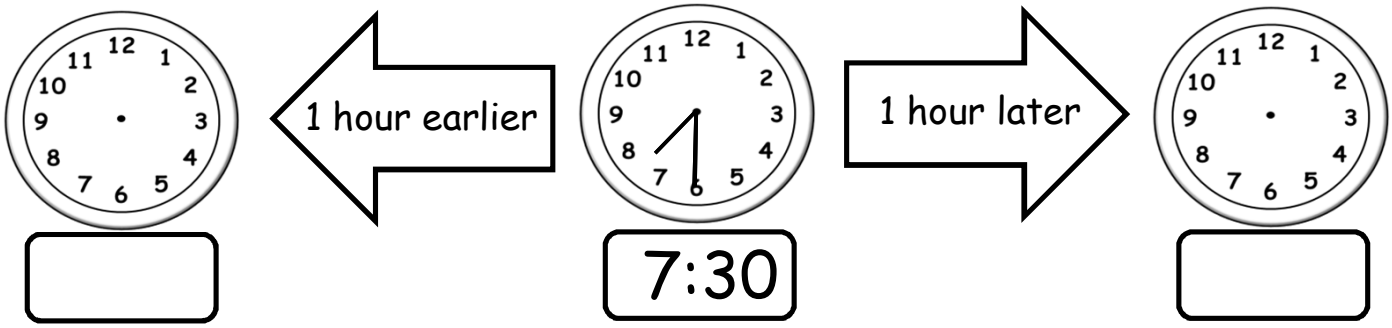

…… …….

## 12 o' clock

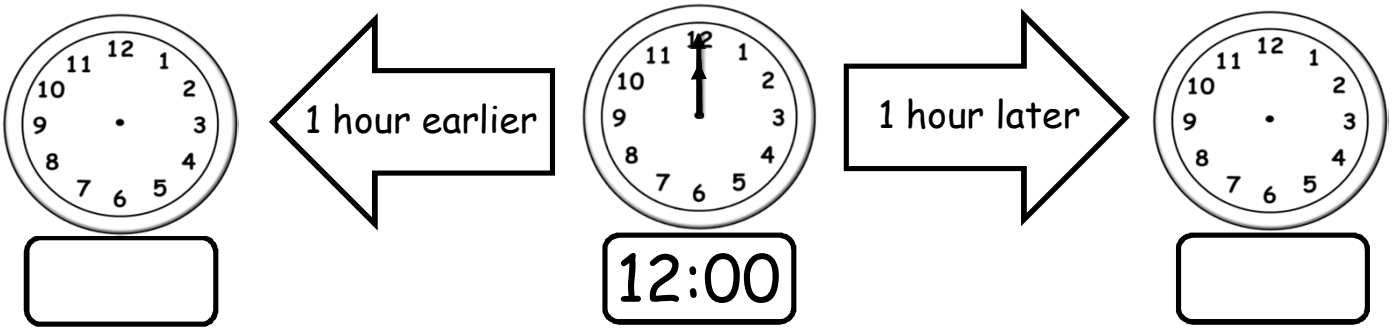

…… …….

©123 Math www.123math.co.uk

Name …….. Date ……..

# Elapsed Time.

Draw and write the times to show 1 hour earlier and 1 hour later than the time shown on the clock in the middle.

## 1 o' clock

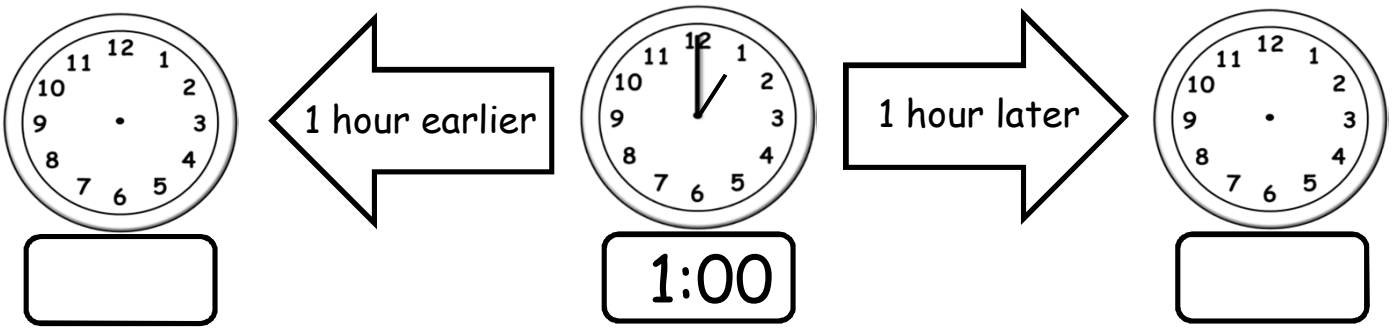

…… …….

## half past 6

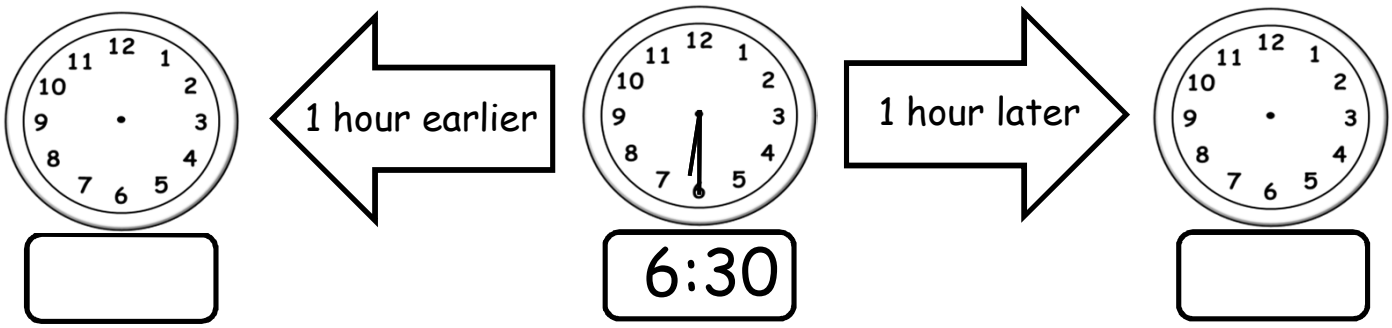

…… …….

## half past 10

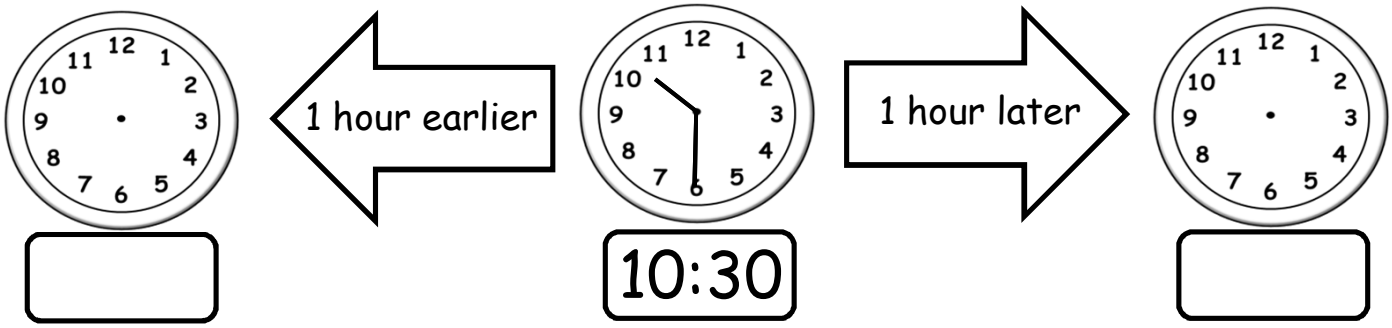

…… …….

## 9 o' clock

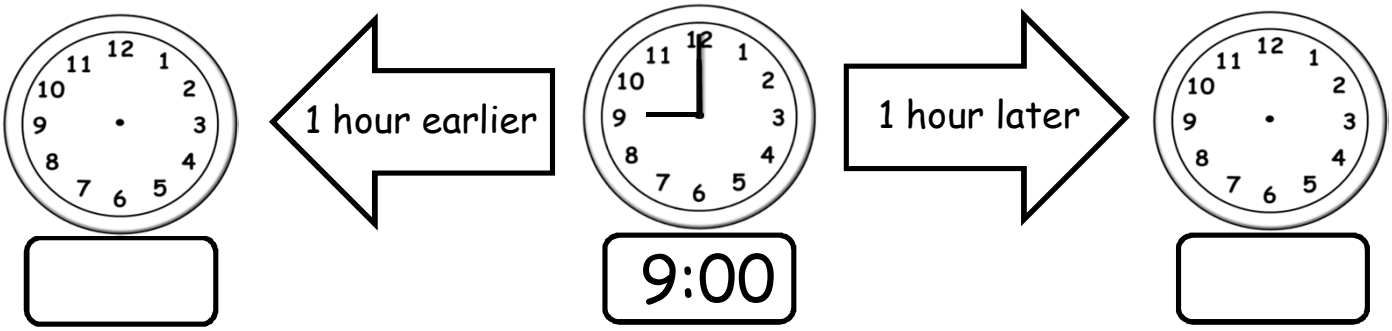

…… …….

©123 Math www.123math.co.uk