Look at the number "1". Use your finger to trace the number.
Say what are the things you can find on this page.

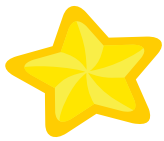

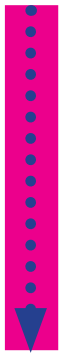

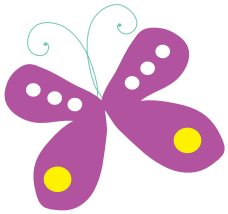

one

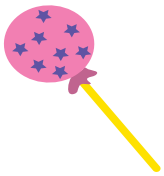

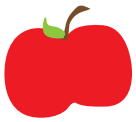

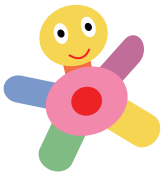

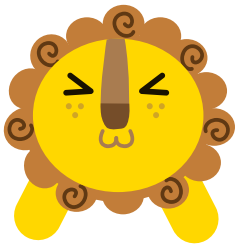

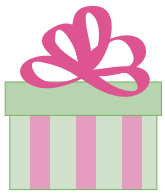

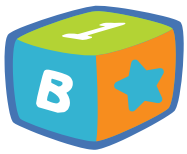

© BUNNYMINDS SDN BHD

Trace the dotted lines and write the number "1" .

© BUNNYMINDS SDN BHD

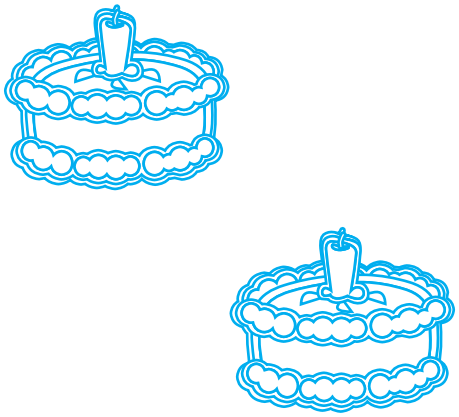

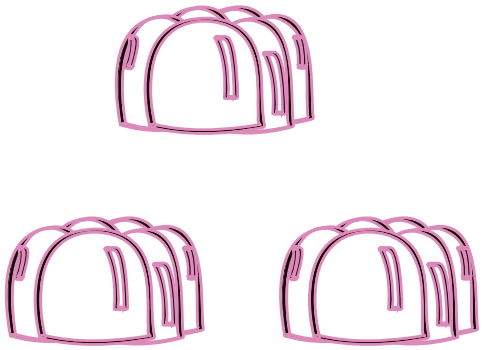

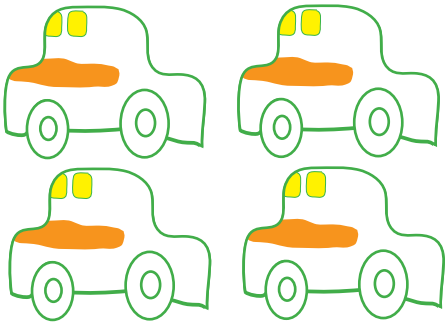

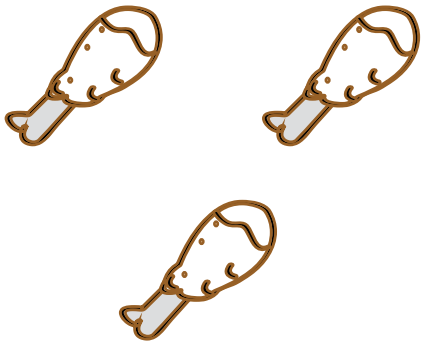

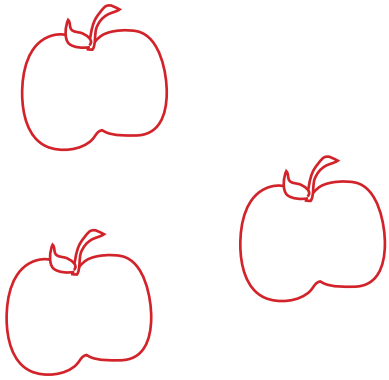

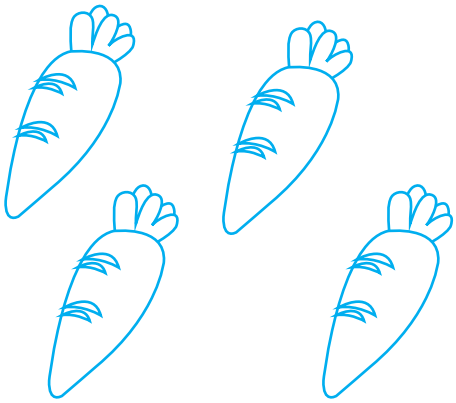

Count and colour 1 object.

© BUNNYMINDS SDN BHD

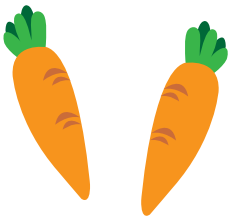

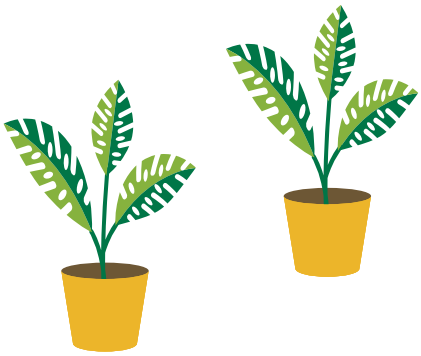

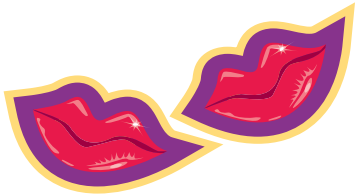

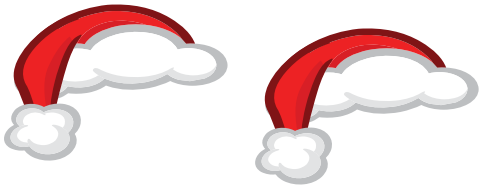

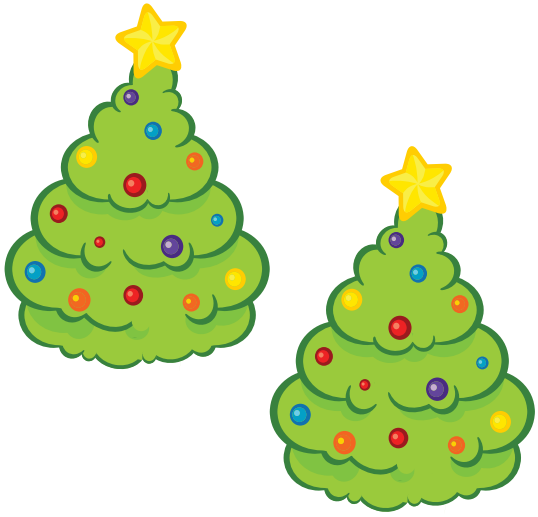

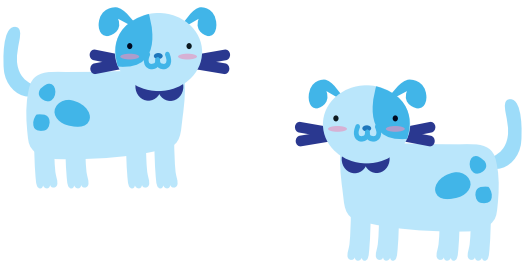

Look at the number "2". Use your finger to trace the number.
Say what are the things you can find on this page.

2

two

© BUNNYMINDS SDN BHD

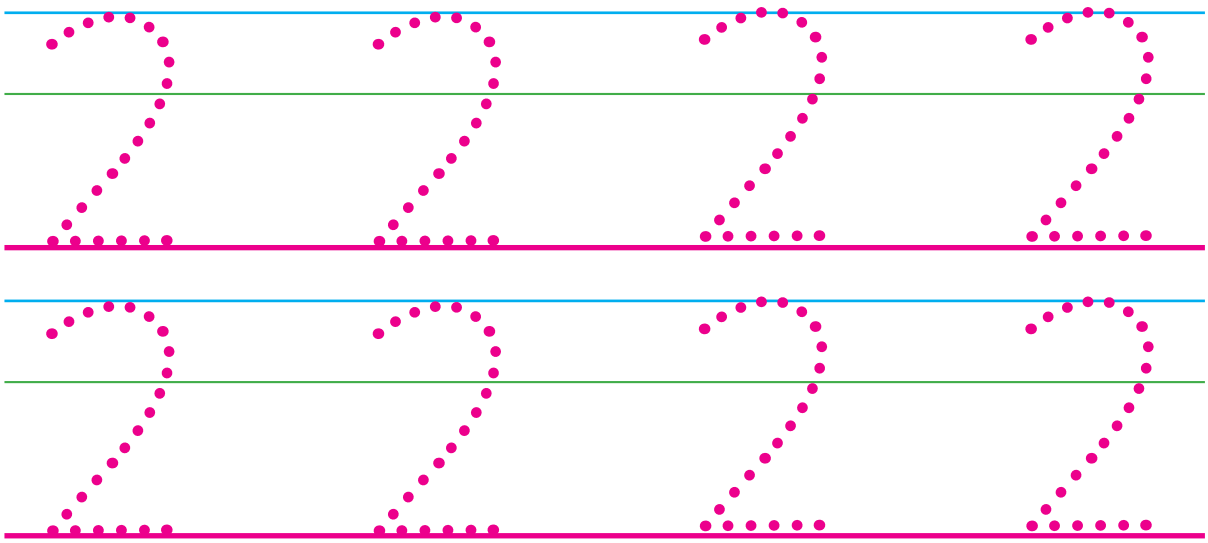

Trace the dotted lines and write the number "2" .

2

2

2

© BUNNYMINDS SDN BHD

★ Read and follow the instructions.

Draw 2 on the shirt.

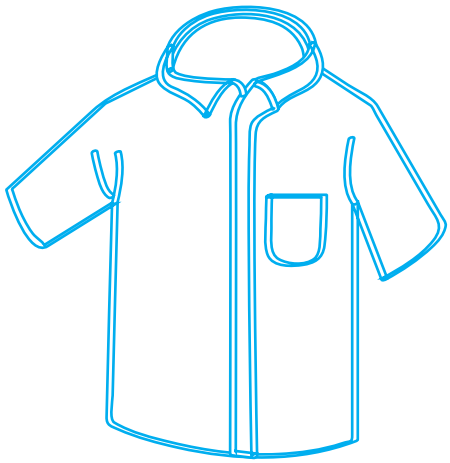

Draw 1

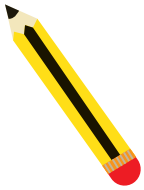

Draw 1

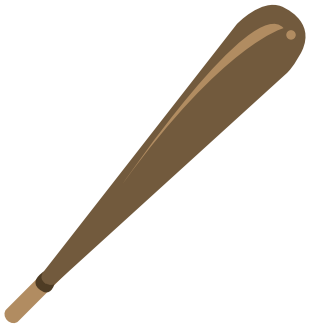

Draw 2

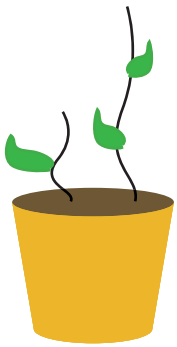

© BUNNYMINDS SDN BHD

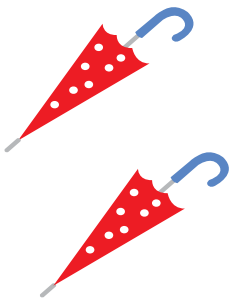

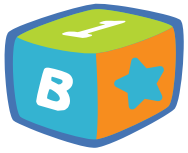

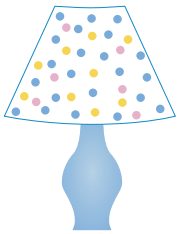

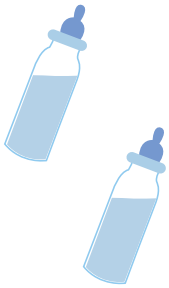

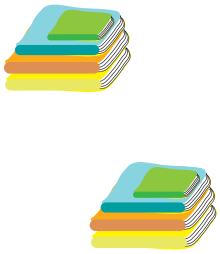

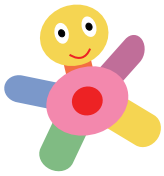

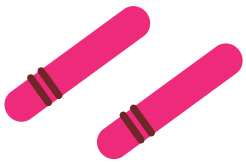

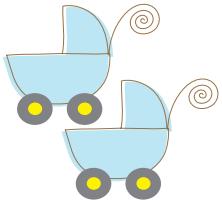

★ Count and fill in the blanks with the correct numbers.

© BUNNYMINDS SDN BHD

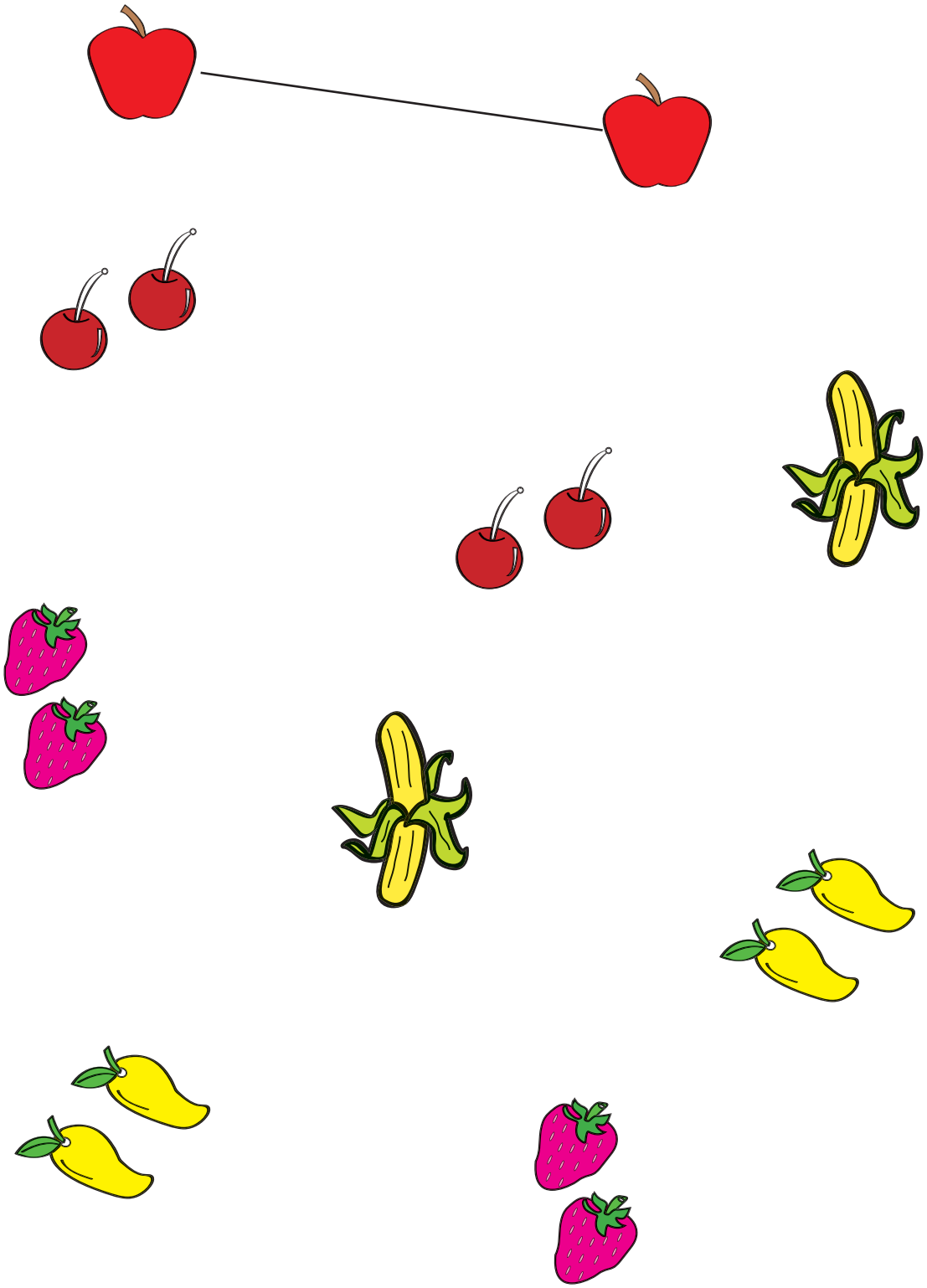

Draw lines to match the same number of fruits.

© BUNNYMINDS SDN BHD

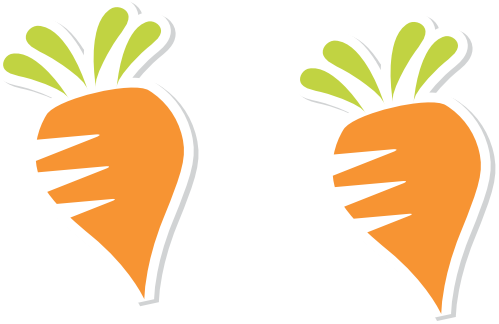

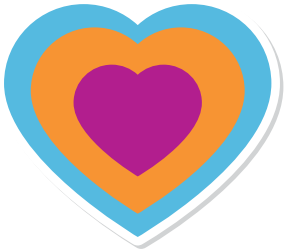

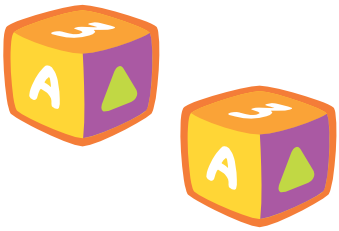

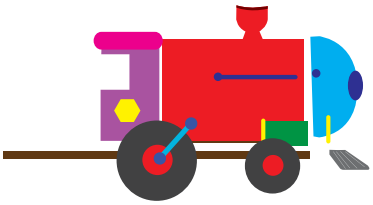

Count the objects and write the correct number.

© BUNNYMINDS SDN BHD

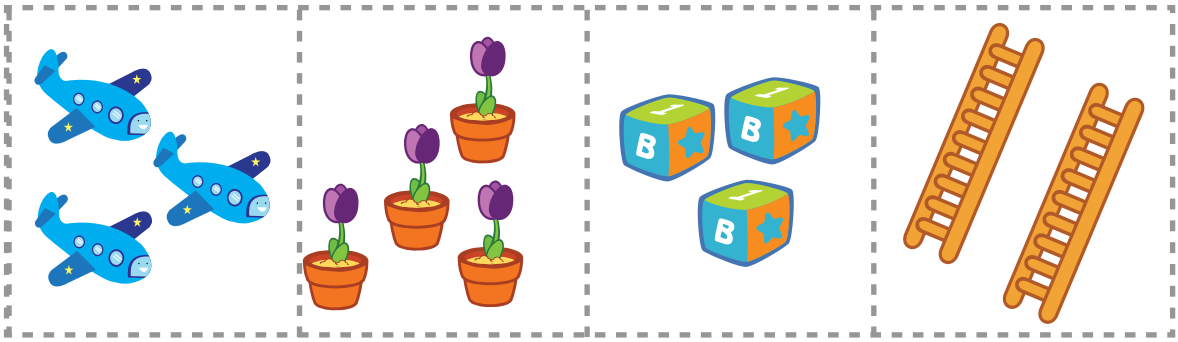

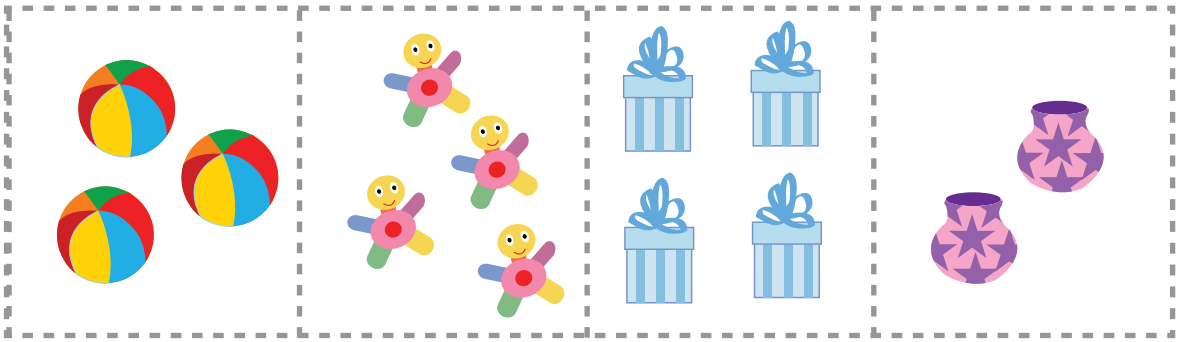

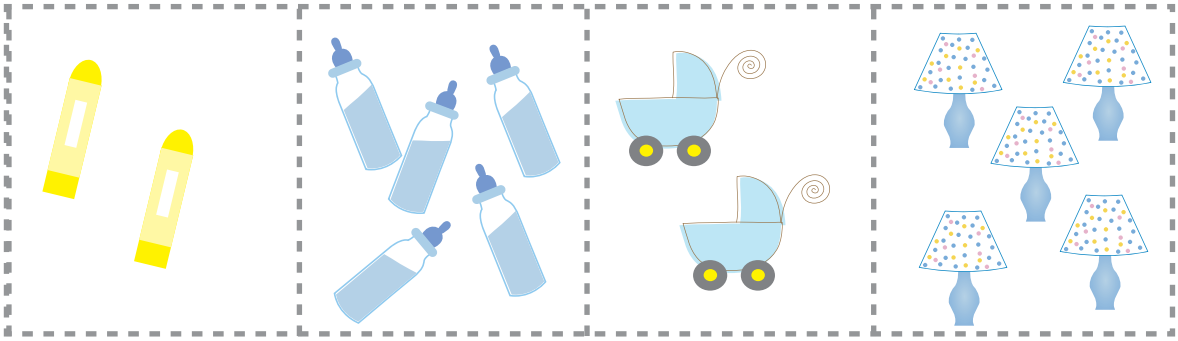

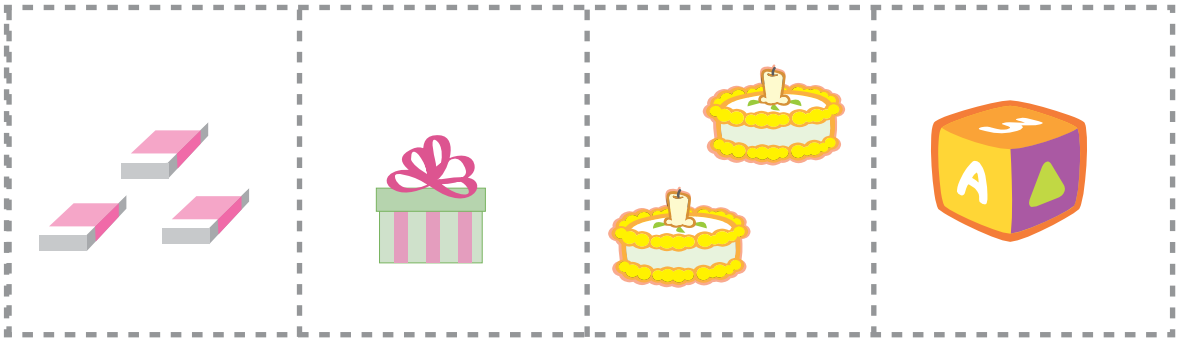

Circle the two groups with the same number of objects.

© BUNNYMINDS SDN BHD

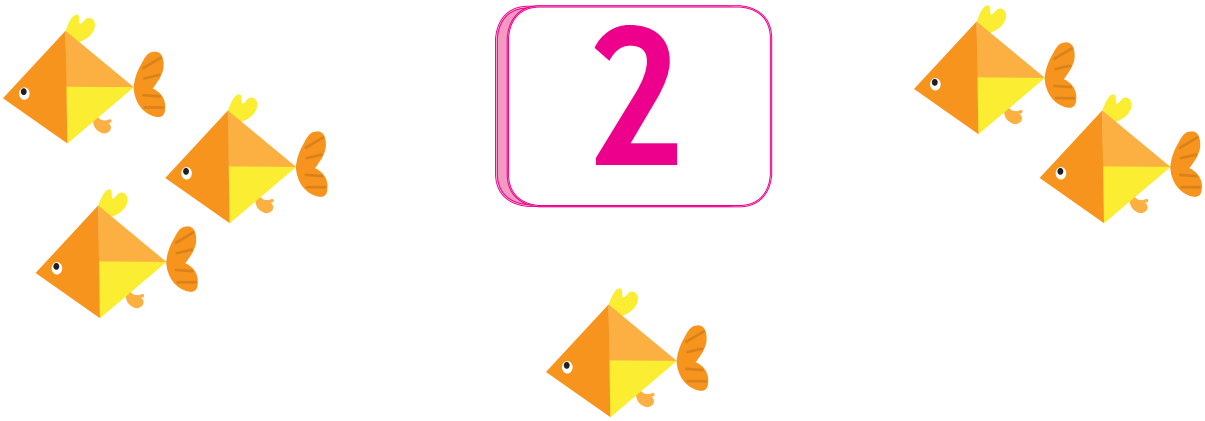

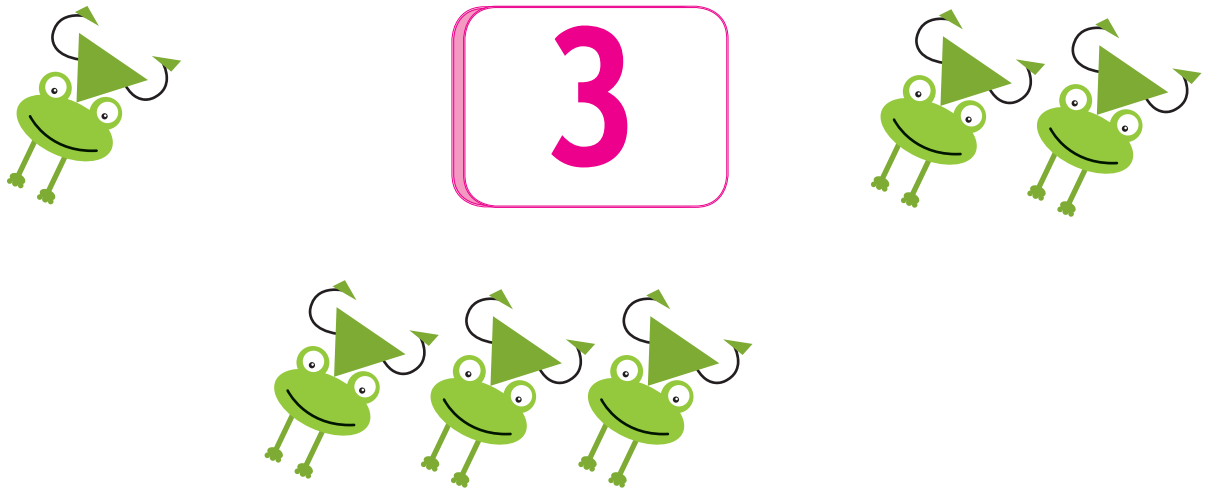

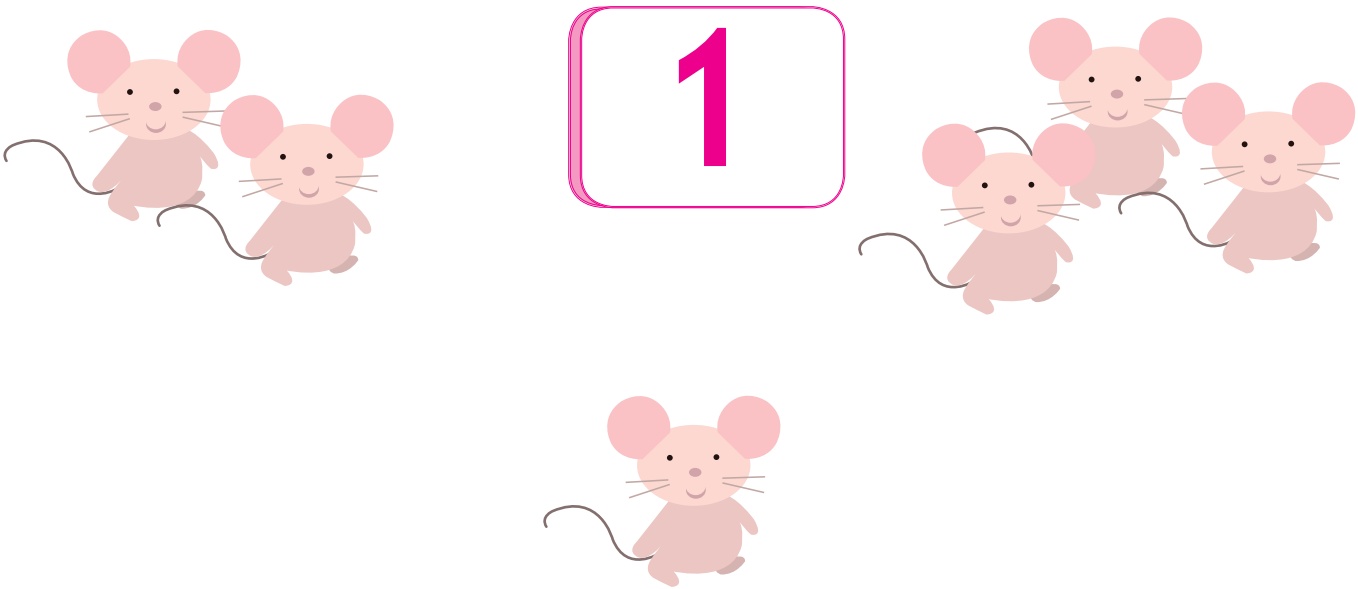

★ Look at the numbers given in the centre. Draw a line from the number to the group with the correct quantity.

© BUNNYMINDS SDN BHD

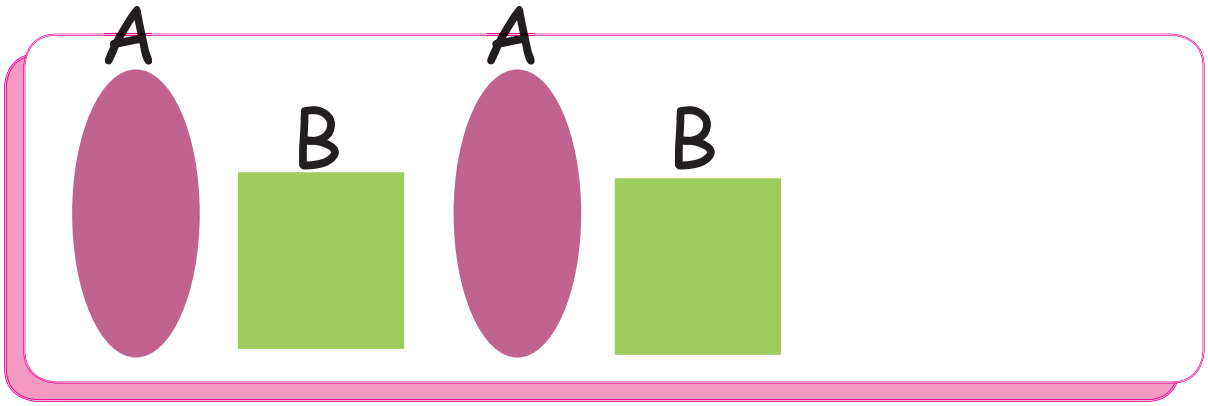

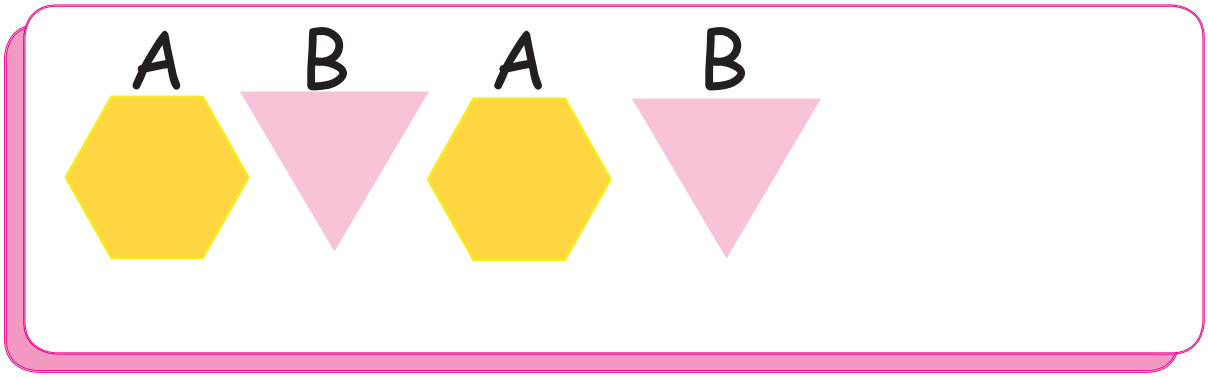

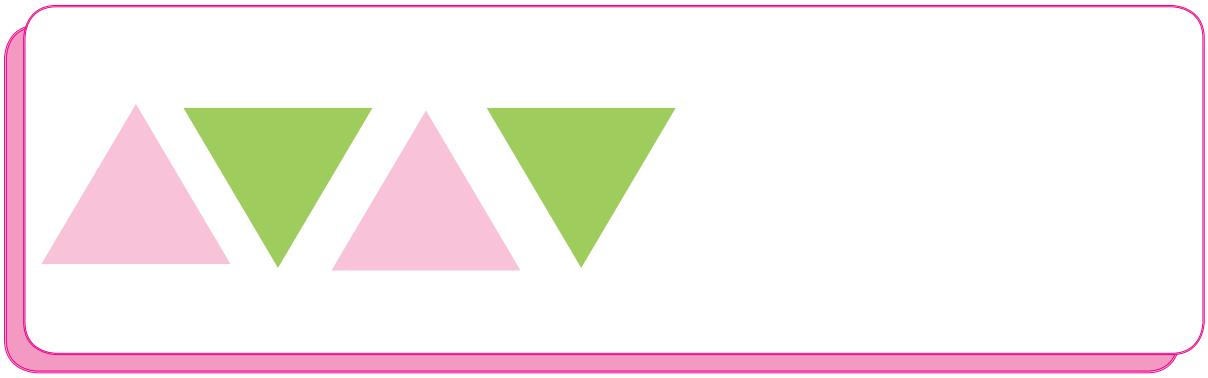

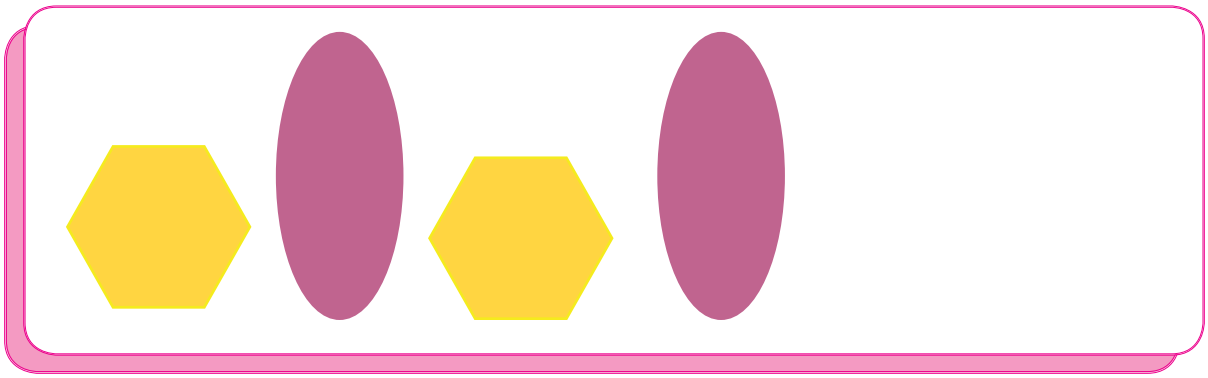

What comes next? Draw the shape that comes next (one only) and colour it in the correct colours.

© BUNNYMINDS SDN BHD

MIGHTY MATH KINDERGARTEN COURSE SERIES

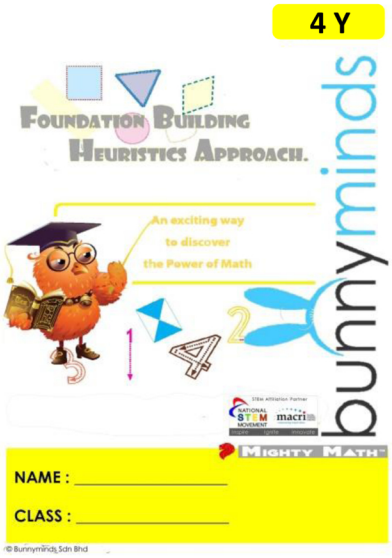

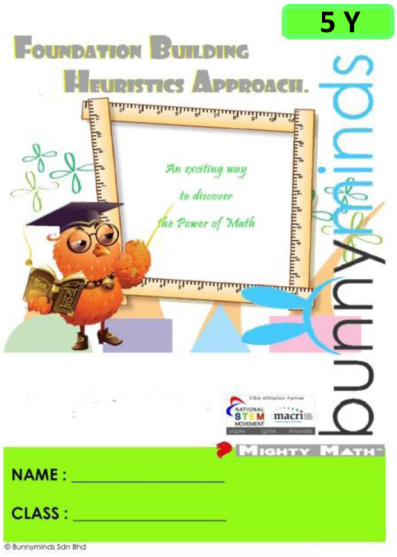

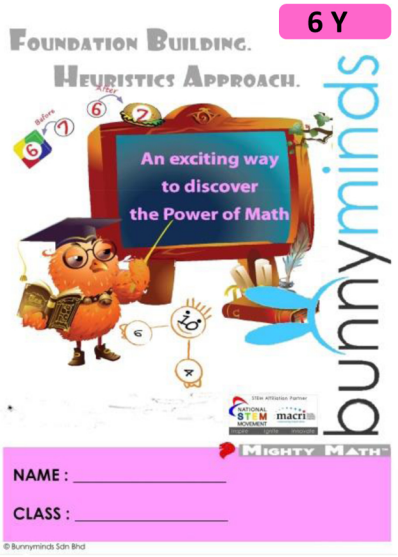

MATHEMATICS LEARNING OBJECTIVES

- Numbers, Number Systems and Number Relationships
- Computation and Estimation - Measurement and Estimation
- Statistics and Data Analysis - Probability and Predictions
- Algebra and Functions - Trigonometry - Calculus

© BUNNYMINDS SDN BHD