Conditional Probabilities

1. Use the table below to find each probability for a randomly selected employee:

EDUCATION AND SALARY OF EMPLOYEES	Under $20,000	$20,00 to $30,000	Over $30,000	Total
Less than high school	69	36	2	107
High School	112	98	14	224
Some College	102	193	143	438
College	13	173	245	431
Total	296	500	404	1200

a) P(employee has less than a high school education)

$\frac{107}{1200} = .0892$ 8.92%

b) P(employee earns under $20,000)

$\frac{296}{1200} = .2467$ 24.6%

c) P(employee earns over $30,000 and has less than a high school education)

$\frac{2}{1200} = .0017$ .17%

d) P(employee earns under $20,000 and has a college degree)

$\frac{13}{1200} = .0108$ 1.08%

e) P(employee earns over $30,000 | has only high school education)

$\frac{14}{224} = .0625$ 6.25%

f) P(employee has less than high school education | earns over $30,000)

$\frac{2}{404} = .0050$ .5%

Created with Doceri

2. Use the table to find each probability for a randomly chosen student.

GENDER AND COLLEGE MAJORS				
	Biology	Physics	Chemistry	Total
Male	40	16	35	91
Female	15	24	20	59
Total	55	40	55	150

a) *P*(male) $\frac{91}{150} = .6067 = 60.67\%$

b) *P*(male or majors in Chemistry)

$P(M \cup C) = \frac{91}{150} + \frac{55}{150} - \frac{35}{150} = \frac{111}{150}$

75%

c) *P*(majors in Physics | male)

$\frac{16}{91} = .176 = 17.6\%$

3. Use the sample space {5, 6, 7, 8, 9, 10, 11, 12, 13, 14} to find the probability for a randomly selected #.

a) *P*(integer)

$\frac{10}{10} = 1 = 100\%$

b) *P*(less than 10 | less than 13)

$\frac{5}{8} = .625 = 62.5\%$

c) *P*(greater than 8 | less than 11)

$\frac{2}{6} = \frac{1}{3} = .33\overline{3} = 33.\overline{3}\%$

d) *P*(greater than 7 | greater than 12)

$\frac{2}{2} = 1 = 100\%$

Created with Doceri

4. a)

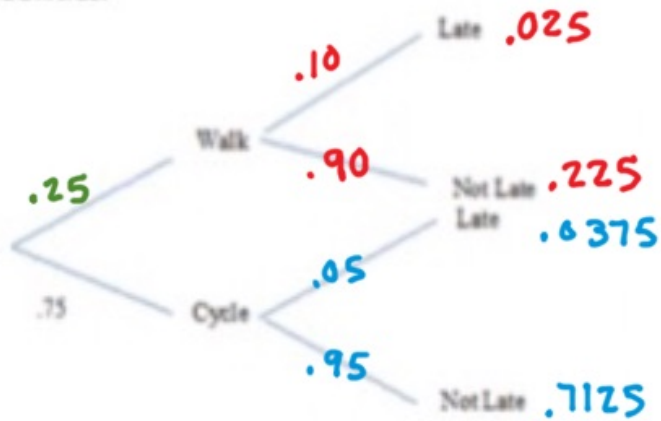

Complete the tree diagram below showing the appropriate probabilities.

Maria travels to school either by walking or by bicycle. The probability she cycles to school is 0.75. If she walks, the probability that she is late for school is 0.1 and if she cycles, the probability that she is late for school is 0.05.

b) Find the probability that Maria is late for school.

.025 + .0375

.0625 6.25%

5. a)

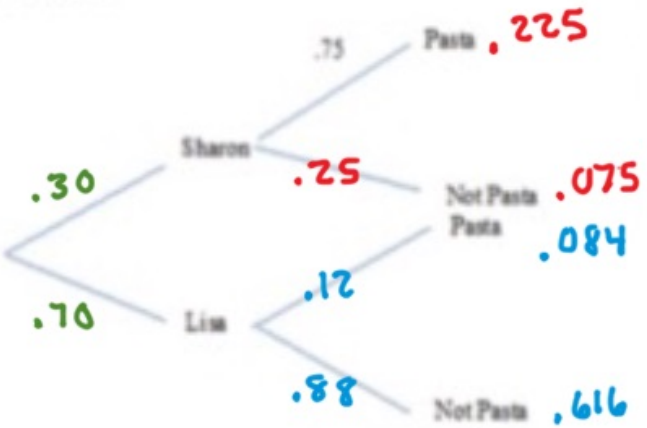

Complete the tree diagram below showing the appropriate probabilities.

Sharon and Lisa share an apartment. Sharon cooks dinner three nights out of ten. If Sharon does not cook dinner, then Lisa does. If Sharon cooks dinner the probability that they have pasta is 0.75. If Lisa cooks dinner the probability that they have pasta is 0.12.

b) Find the probability that Lisa cooks dinner and they do not have pasta.

.616 61.6%

c) Find the probability they do not have pasta.

.075 + .616 = .691 69.1%

d) Given that they do not have pasta, find the probability that Lisa cooked dinner.

$\frac{.616}{.691}$ = .8915 = 89.15%

Created with Doceri

A B C D E F G H I J K L M | N O P Q R S T U V W X Y Z

½

6. The letters in the word **AARDVARK** are printed on square pieces of cardboard with one letter per card. The eight letters are placed in a hat and one letter is chosen at random. Find the following probabilities.

a) P(the letter chosen is a vowel | the letter falls in the first half of the alphabet)

$\frac{3}{5} = .60 = 60\%$

b) P(the letter falls in the first half of the alphabet | letter chosen is a vowel)

$\frac{3}{3} = 1 = 100\%$

Draw a tree diagram. Find each probability.

7.

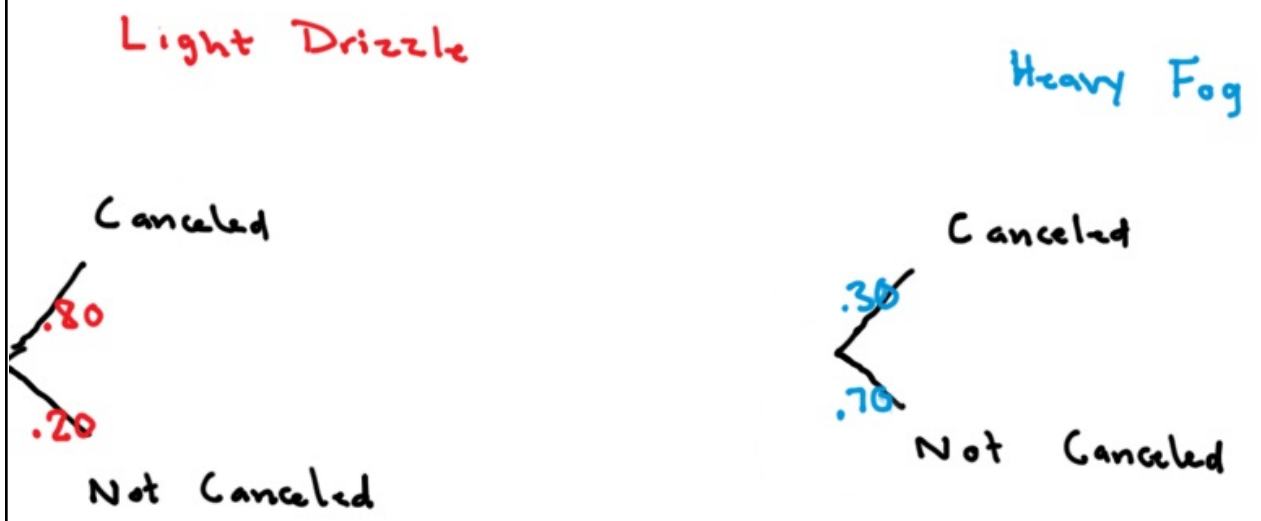

A softball game has an 80% chance of being canceled for a light drizzle and a 30% chance of being canceled for a heavy fog when there is no drizzle. There is a 70% chance of heavy fog and a 30% chance

a) Find the probability that the game will be canceled.

b) Find the probability there will be a light drizzle and the game will not be canceled.

Created with Doceri

Created with Doceri

8.

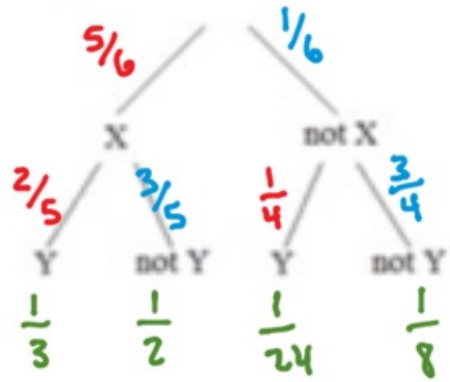

Given two events X and Y: Event X has probability $\frac{5}{6}$. If event X happens, then the probability of event Y is $\frac{2}{5}$. If event X does not happen, then the probability of event Y is $\frac{3}{4}$.

a) Label each branch of this tree diagram with a probability. (Any probabilities that are not already stated can be figured out from the given information.)

Find these probabilities.

b) $P(\text{not } X) = \frac{1}{6}$

c) $P(Y \mid (\text{not } X)) =$

d) $P((\text{not } Y) \mid X) =$

e) $P(X \text{ and } Y) =$

f) $P((\text{not } X) \text{ and } (\text{not } Y)) =$

$$\frac{\frac{1}{2}}{\frac{5}{6}} \quad \frac{1}{\cancel{2}_{1}} \cdot \frac{\cancel{6}^{3}}{5} = \boxed{\frac{3}{5}}$$

$$c) \quad \frac{\frac{1}{24}}{\frac{1}{6}} \quad \frac{1}{\cancel{24}_{4}} \cdot \frac{\cancel{6}^{1}}{1} = \boxed{\frac{1}{4}}$$

$$E) \quad P(X \cap Y) = \frac{\cancel{5}}{\cancel{6}_{3}} \cdot \frac{\cancel{2}^{1}}{\cancel{5}_{1}} = \boxed{\frac{1}{3}}$$

$$f) \quad P(\text{not } X \cap \text{not } Y) = \frac{1}{6} \cdot \frac{3}{4} = \frac{3}{24} = \boxed{\frac{1}{8}}$$

Created with Doceri

9. High school students in one school chose their favorite leisure activity. Find each probability. Round to the nearest tenth of a percent.

Favorite Leisure Activities

	Sports	Hiking	Reading	Texting	Shopping	Other	
Female	39	48	85	62	71	29	334
Male	67	58	76	54	68	39	362
	106	106	161	116	139	68	696

a) P(sports | female)

$\frac{39}{334}$ .1168 11.68%

b) P(female | sports)

$\frac{39}{106}$ .3679 36.79%

c) P(reading | male)

$\frac{76}{362}$ .2099 20.99%

d) P(male | reading)

$\frac{76}{161}$ .4220 42.2%

e) P(hiking | female)

$\frac{48}{334}$ .1437 14.37%

f) P(hiking | male)

$\frac{58}{362}$ .1602 16.02%

g) P(male | shopping)

$\frac{68}{139}$ .4892 48.92%

h) P(female | shopping)

$\frac{71}{139}$ .5108 51.08%

10.

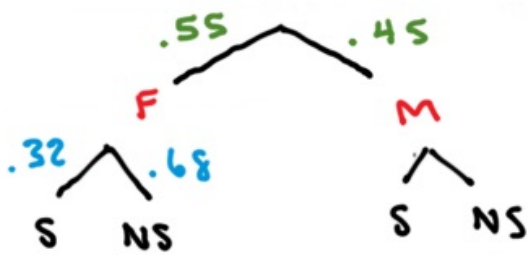

The senior class is 55% female, and 32% are females who play a competitive sport. Find the probability that a student plays a competitive sport, given that the student is female.

$\frac{.32}{.55}$ = .5818 58.18%

Created with Doceri