Adding With Ten Frames

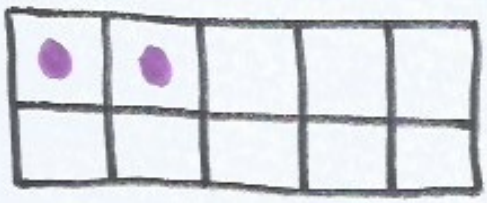

2 + 7 = ____

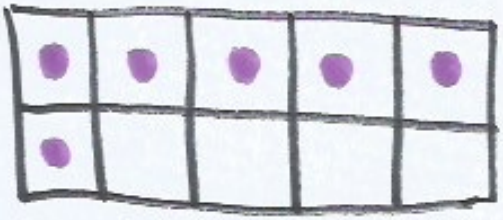

6 + 1 = ____

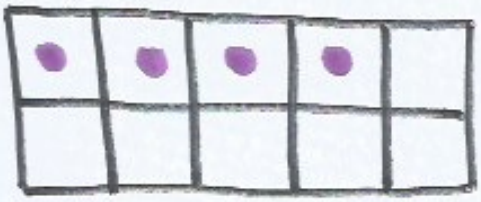

4 + 4 = ____

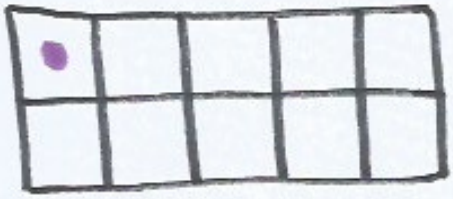

1 + 3 = ____

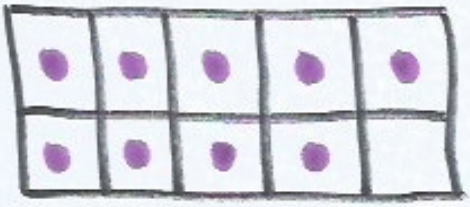

9 + 1 = ____

Subtracting With Ten Frames

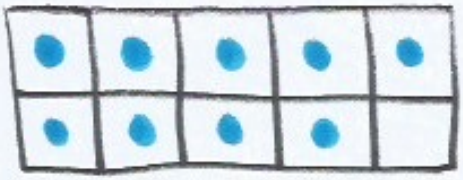

9 - 8 = ___

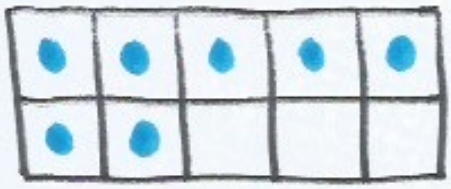

7 - 5 = ___

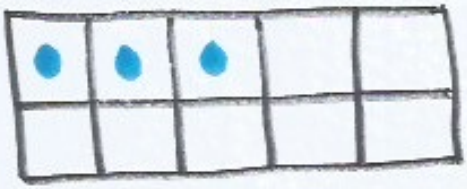

3 - 0 = ___

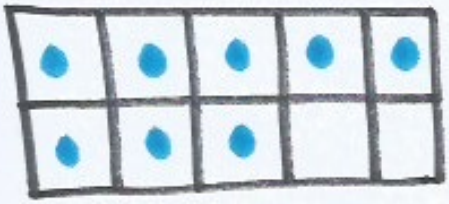

8 - 3 = ___

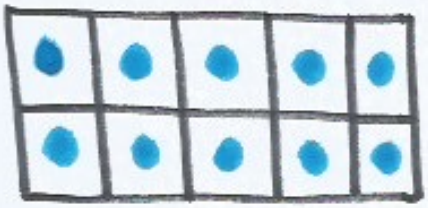

10 - 4 = ___

Counting Up To 20 With Ten Frames

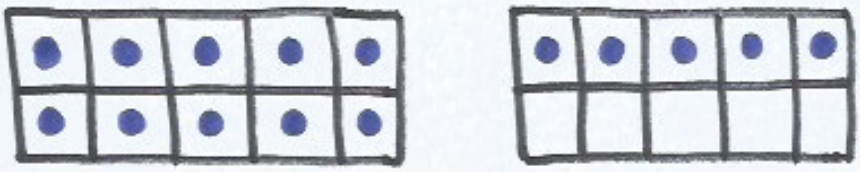

= _____

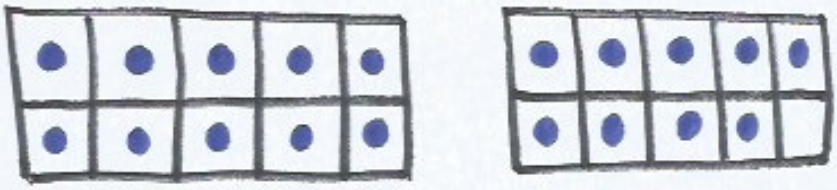

= _____

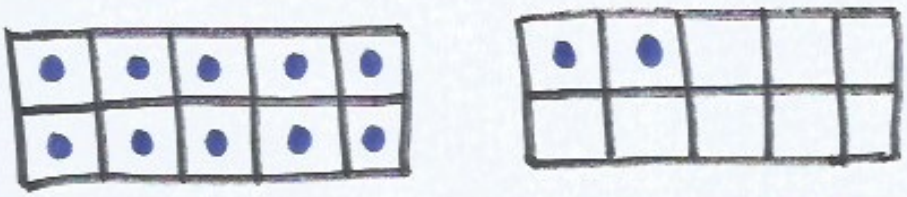

= _____

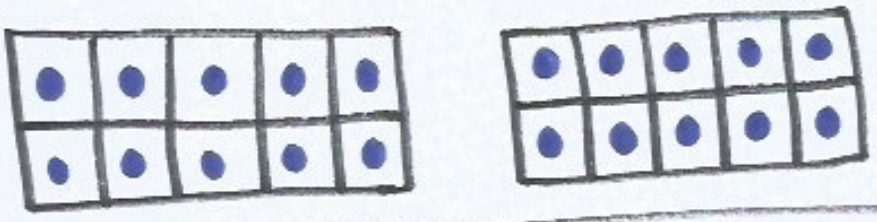

= _____

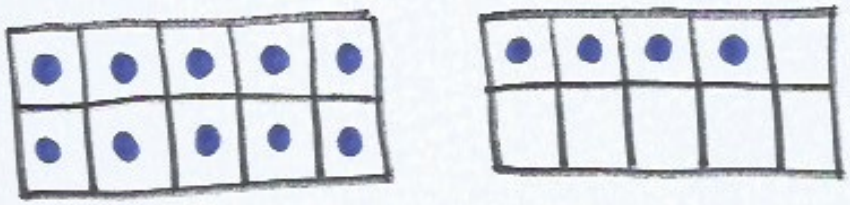

= _____