Name:

EDUCATION TO THE CORE

TOTAL THE VALUE

Directions: Find the total value for each set of coins and write it in the box.

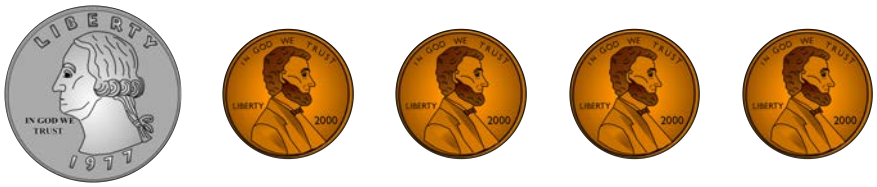	
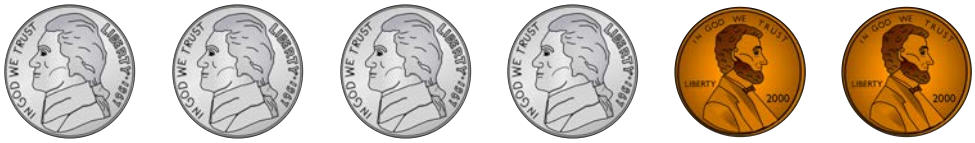	
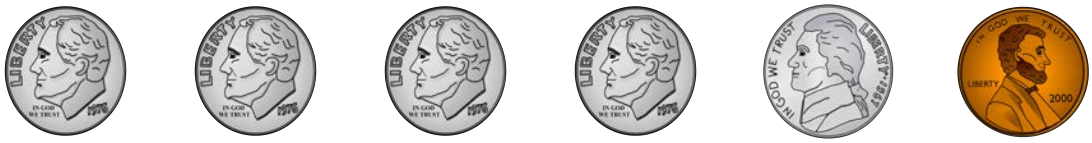	
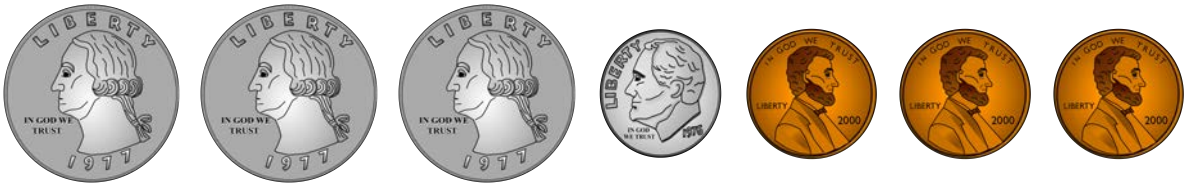	
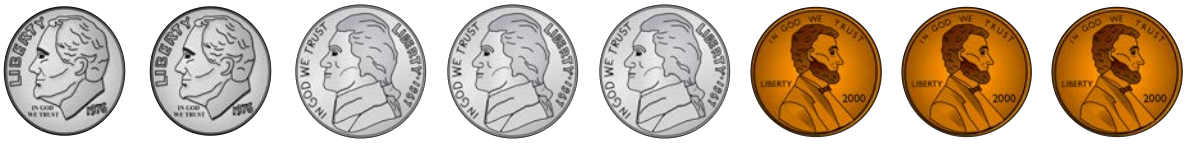	
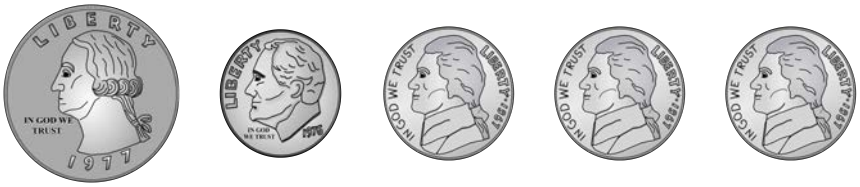	

Option 1

Name:

EDUCATION TO THE CORE

TOTAL THE VALUE

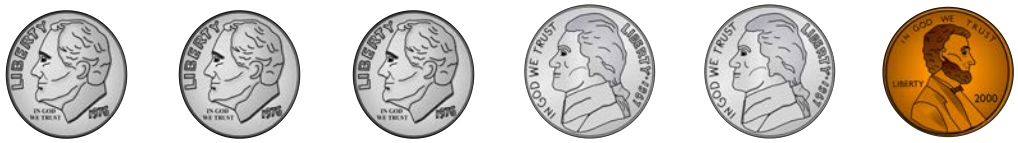

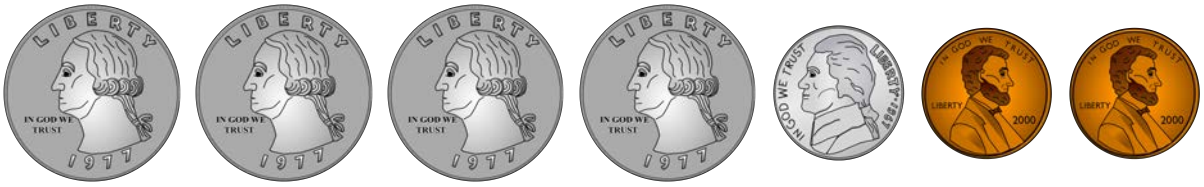

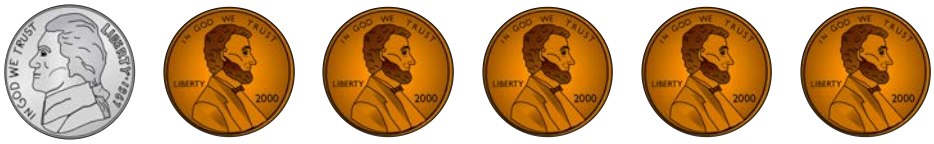

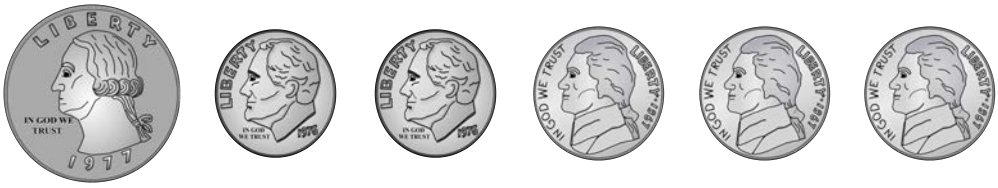

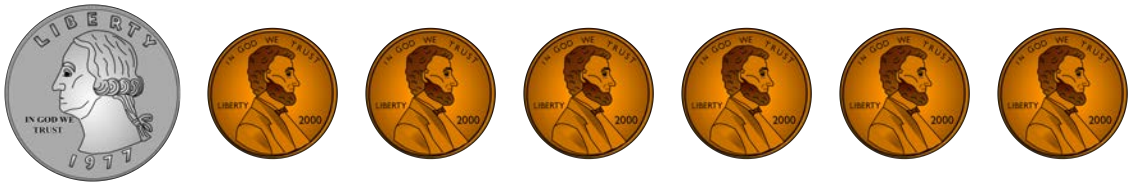

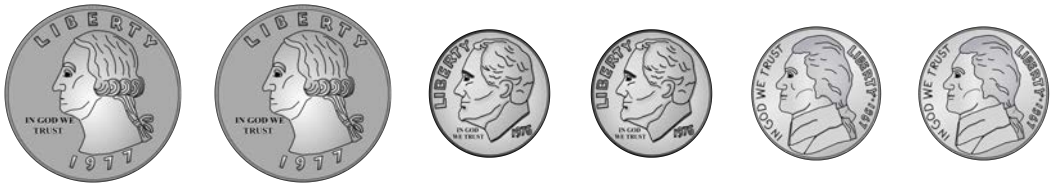

Directions: Find the total value for each set of coins and write it in the box.

Option 2

Name:

EDUCATION TO THE CORE

TOTAL THE VALUE

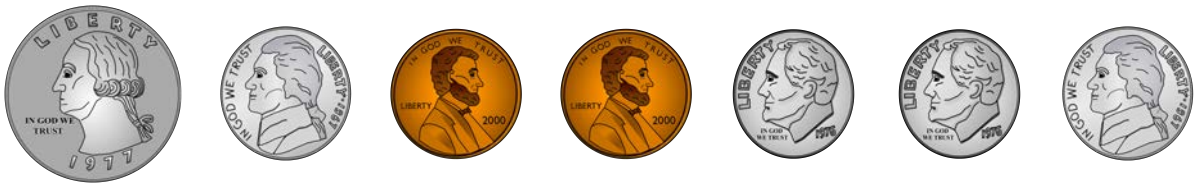

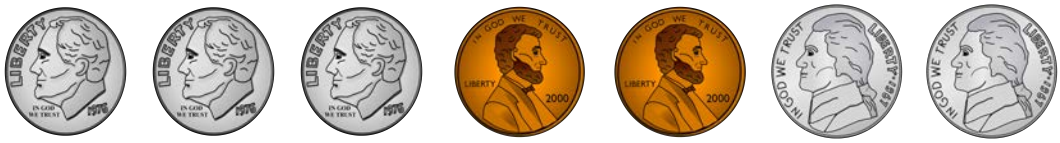

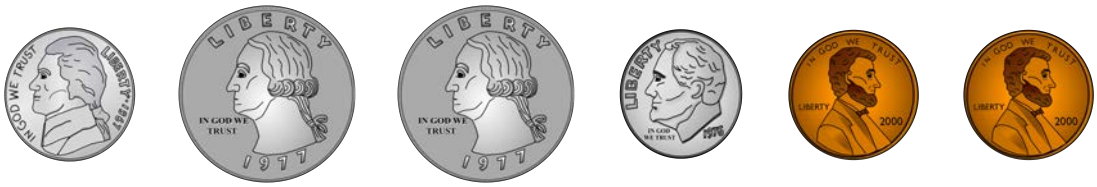

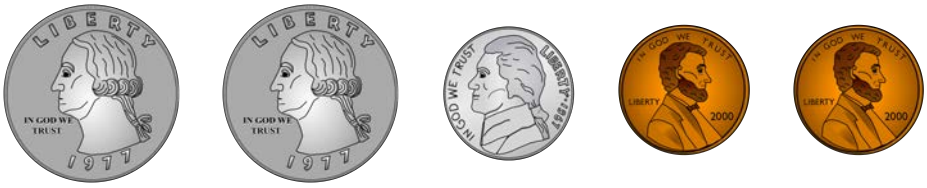

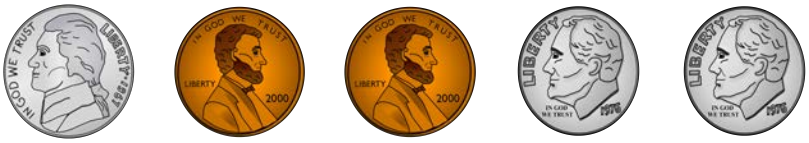

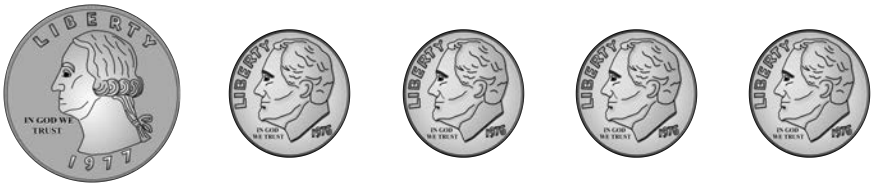

Directions: Find the total value for each set of coins and write it in the box.

Option 3

Name:

EDUCATION TO THE CORE

TOTAL THE VALUE

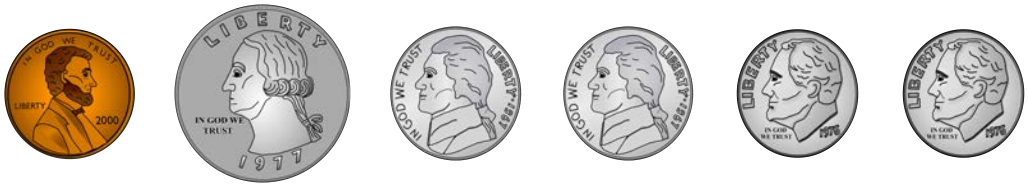

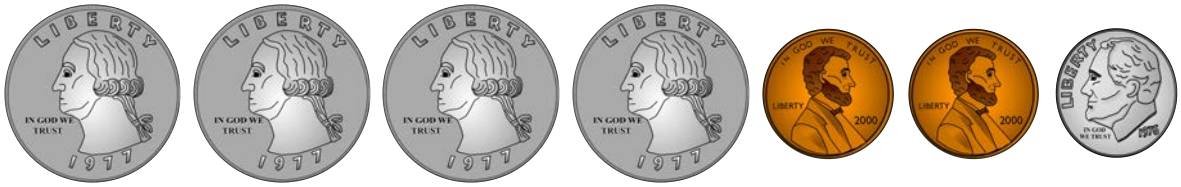

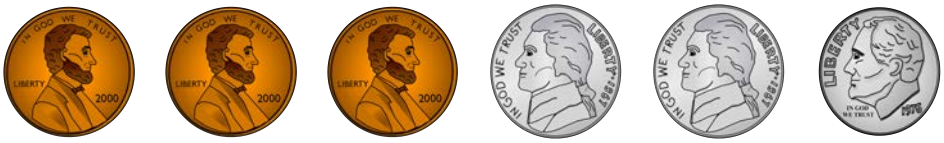

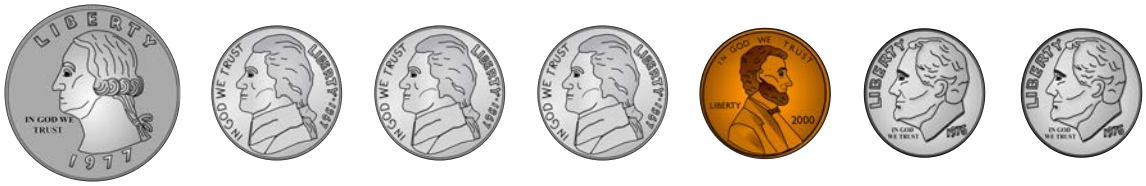

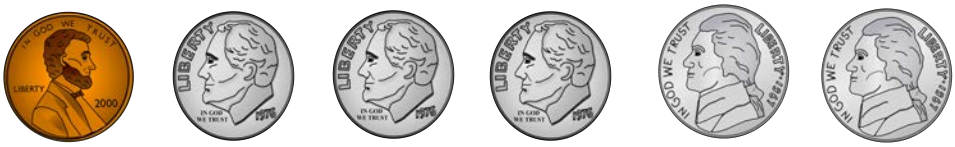

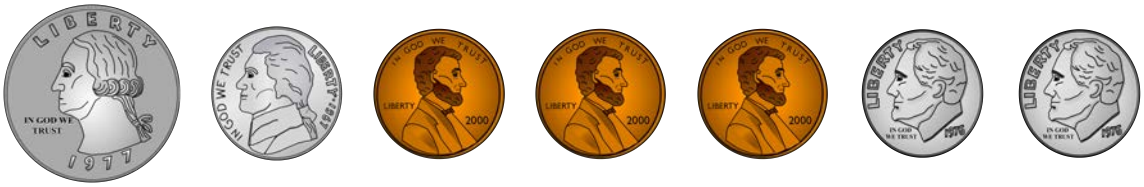

Directions: Find the total value for each set of coins and write it in the box.

Option 4

Name:

EDUCATION TO THE CORE

TOTAL THE VALUE

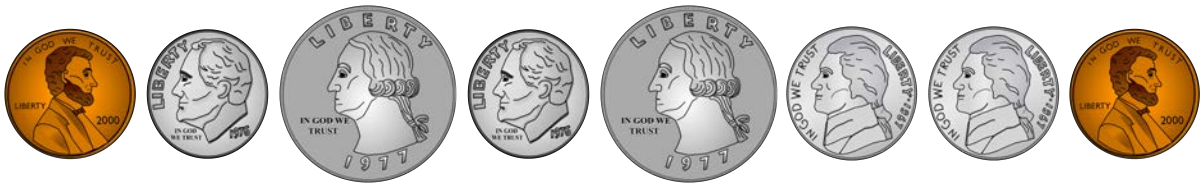

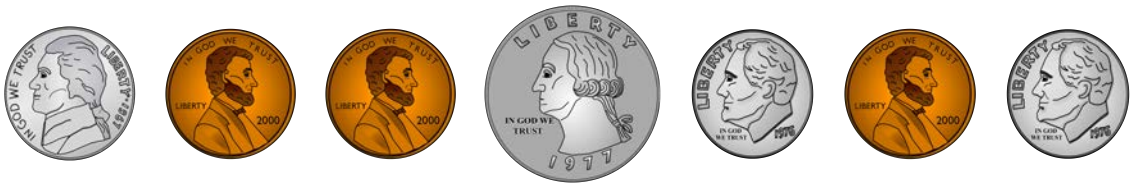

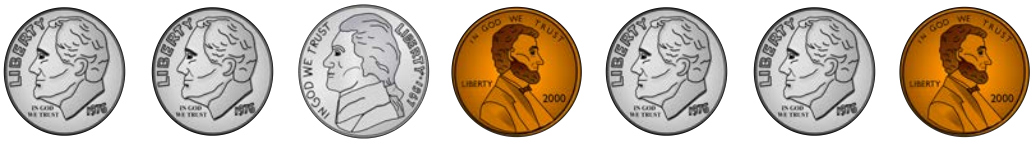

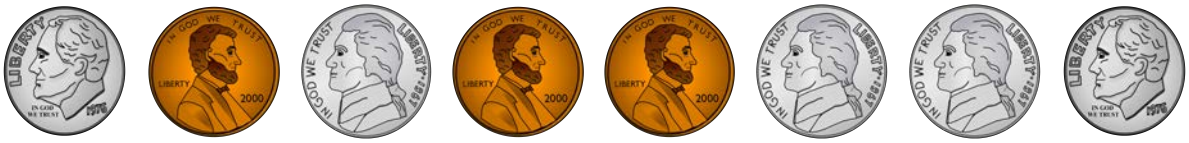

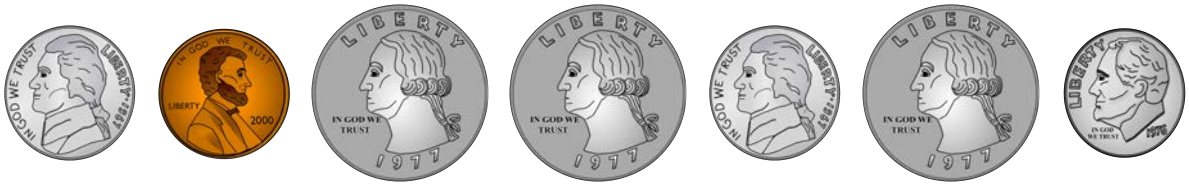

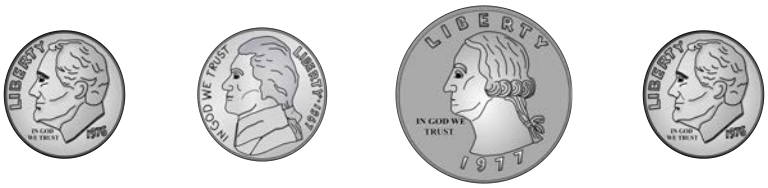

Directions: Find the total value for each set of coins and write it in the box.

Option 5

Name:

EDUCATION TO THE CORE

TOTAL THE VALUE

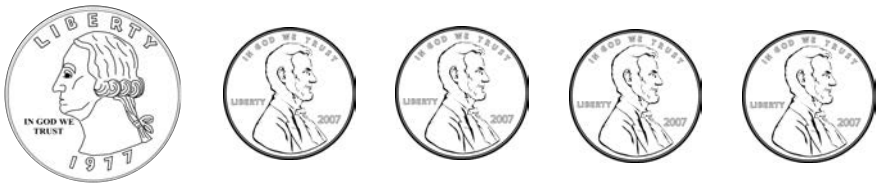

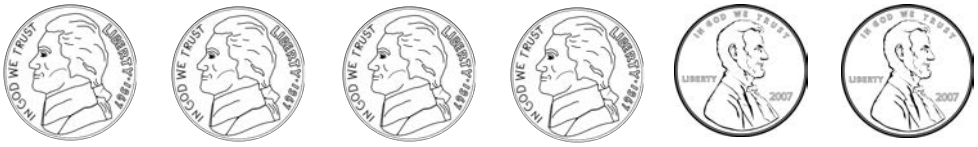

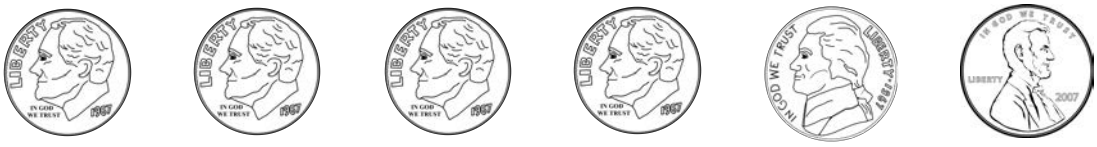

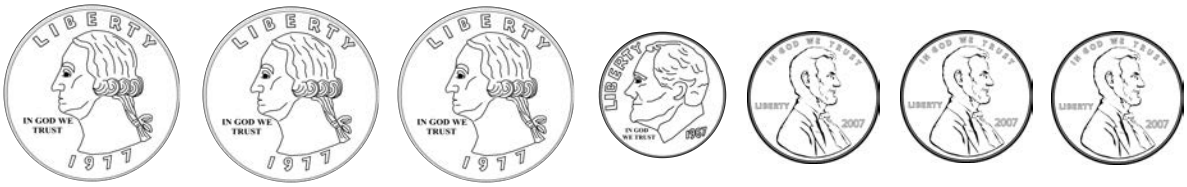

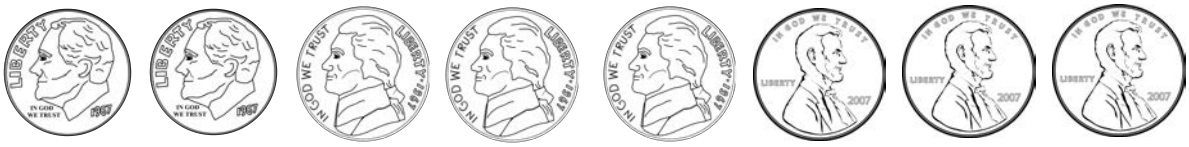

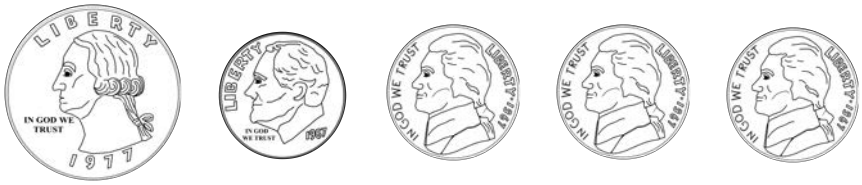

Directions: Find the total value for each set of coins and write it in the box.

Option 1

Name:

EDUCATION TO THE CORE

TOTAL THE VALUE

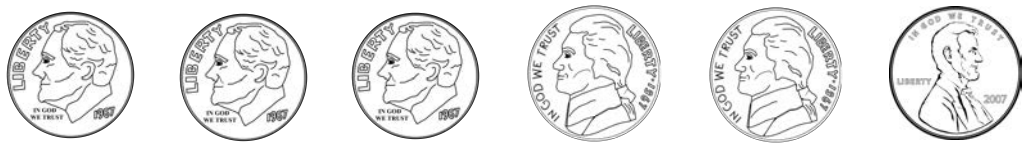

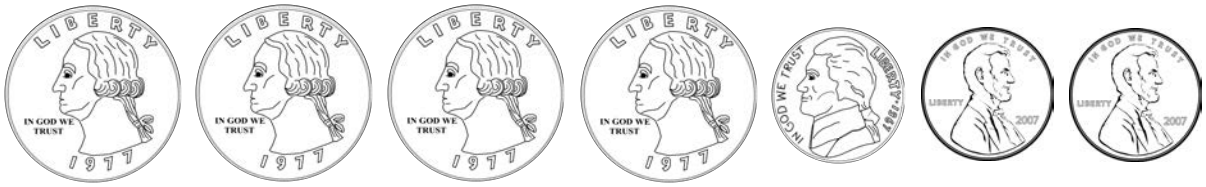

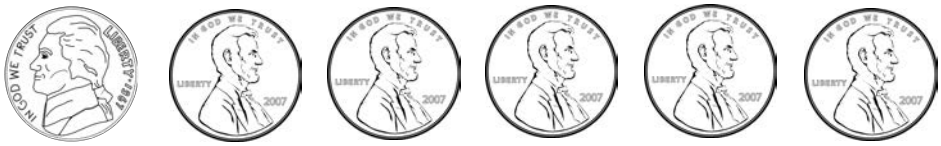

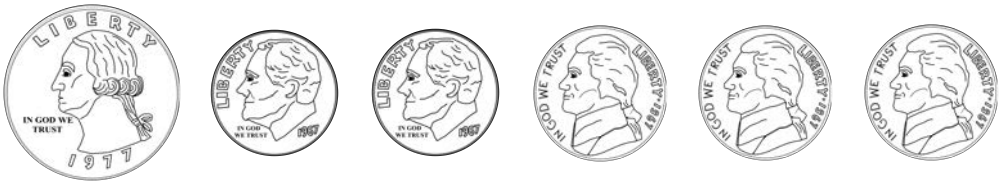

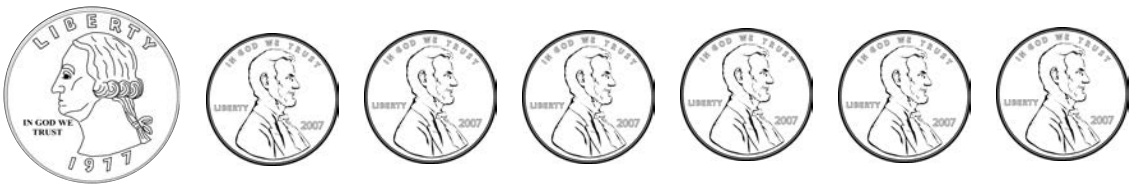

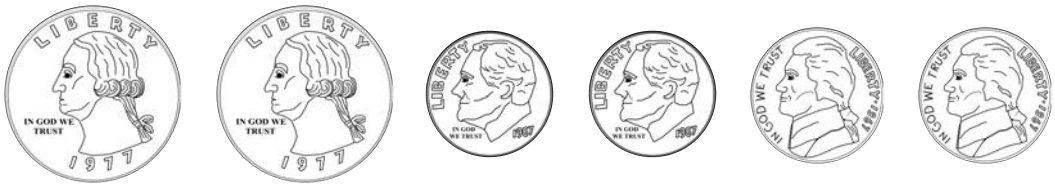

Directions: Find the total value for each set of coins and write it in the box.

Option 2

Name:

EDUCATION TO THE CORE

TOTAL THE VALUE

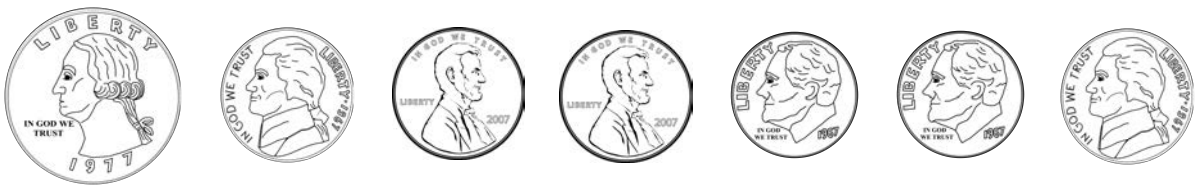

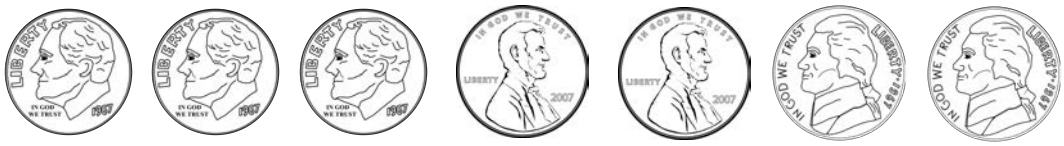

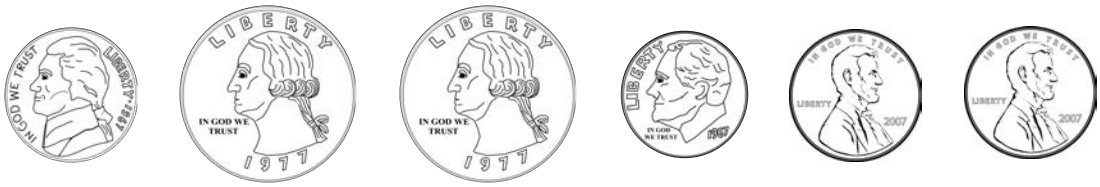

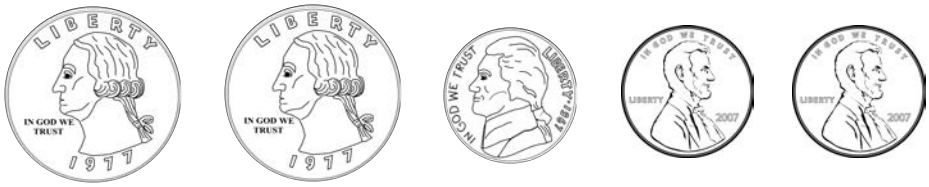

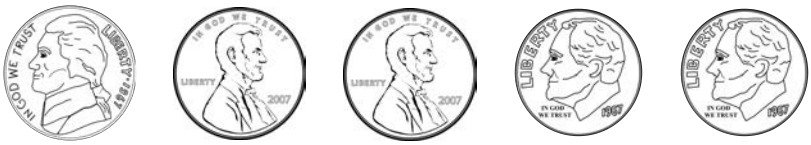

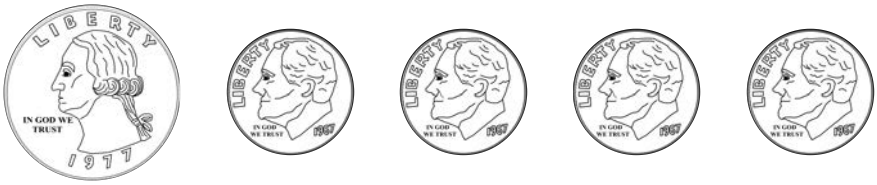

Directions: Find the total value for each set of coins and write it in the box.

Option 3

Name:

EDUCATION TO THE CORE

TOTAL THE VALUE

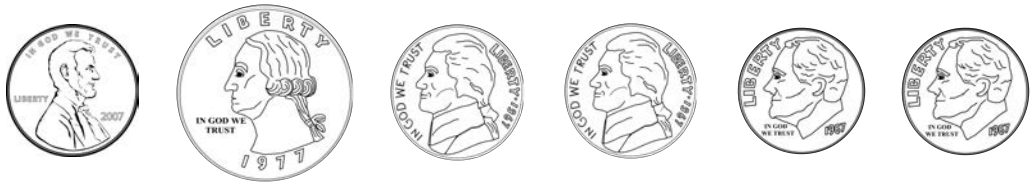

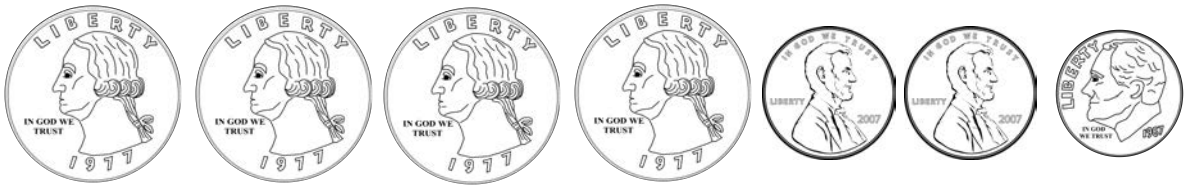

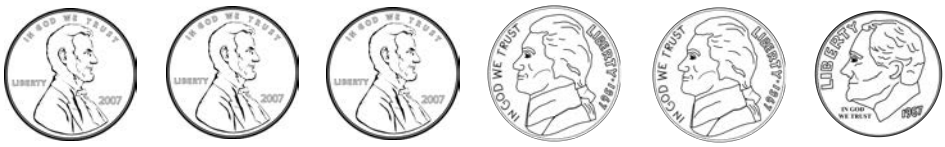

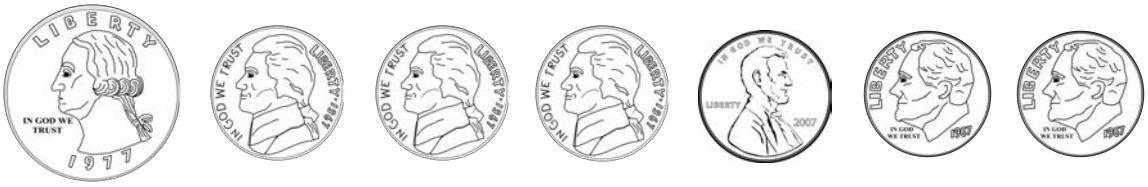

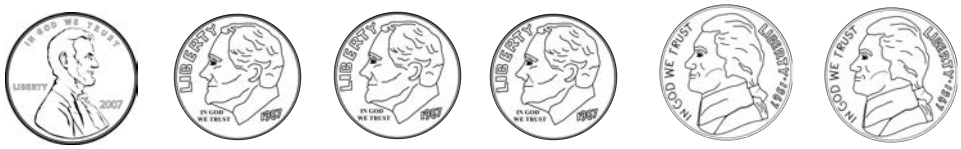

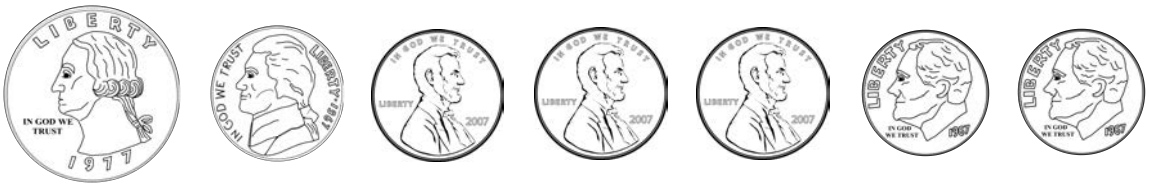

Directions: Find the total value for each set of coins and write it in the box.

Option 4

Name:

EDUCATION TO THE CORE

TOTAL THE VALUE

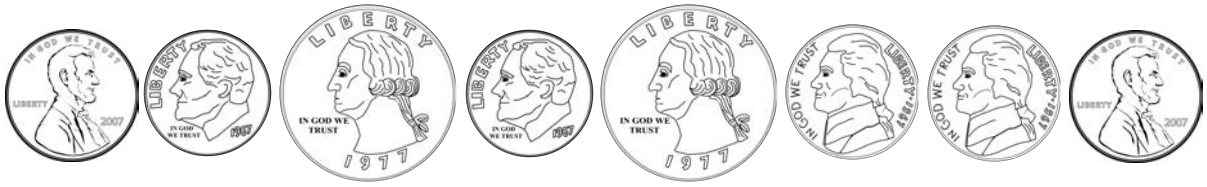

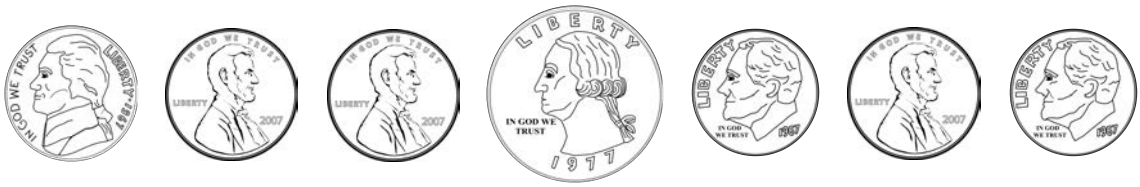

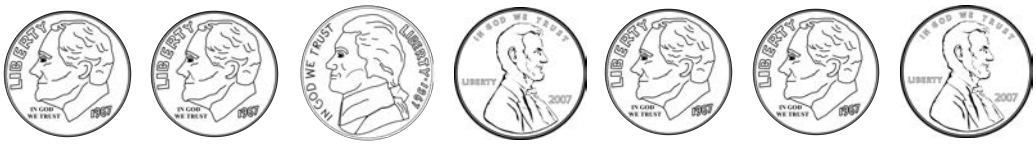

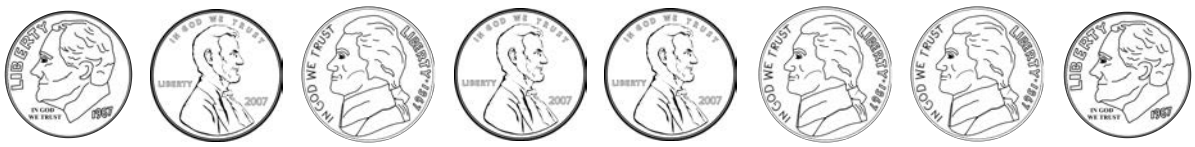

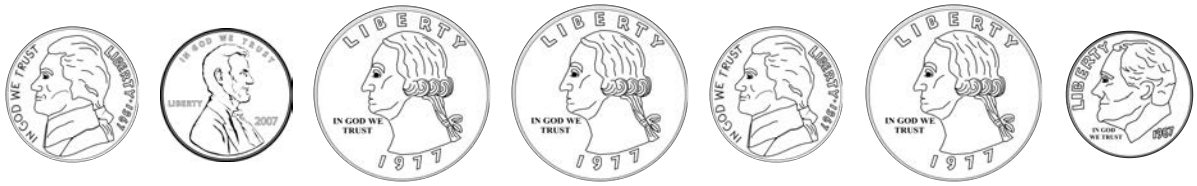

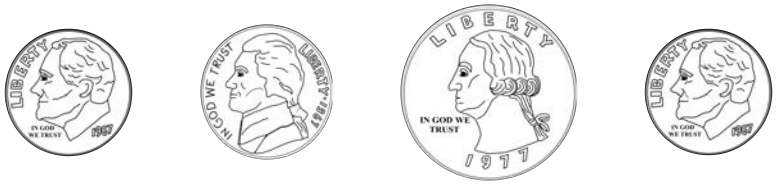

Directions: Find the total value for each set of coins and write it in the box.

Option 5