Name: _____ Time to the Quarter Hour

WHAT TIME IS IT?

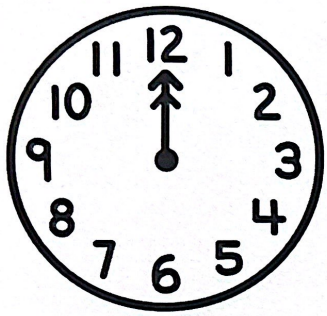

: _____

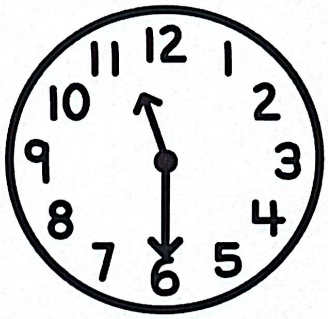

: _____

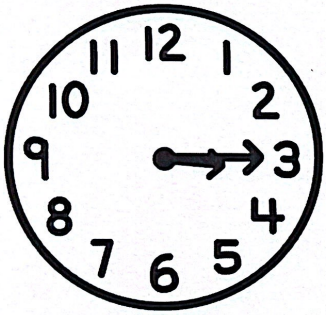

: _____

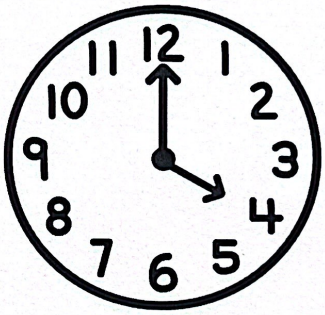

: _____

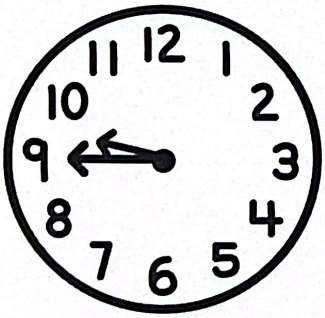

: _____

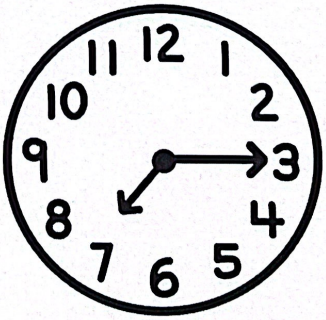

: _____

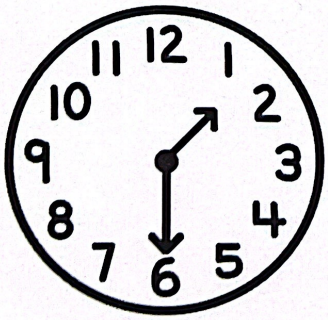

: _____

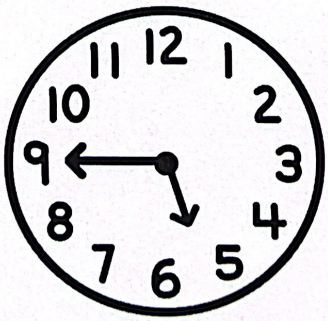

: _____

© Second Grade Circus

Name: _____ Time to the Quarter Hour

WHAT TIME IS IT?

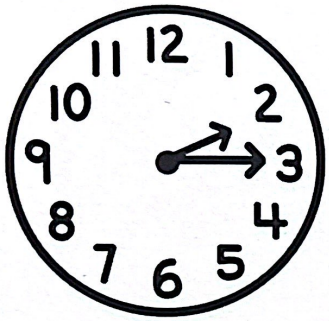

: _____

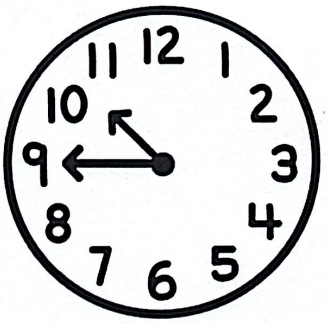

: _____

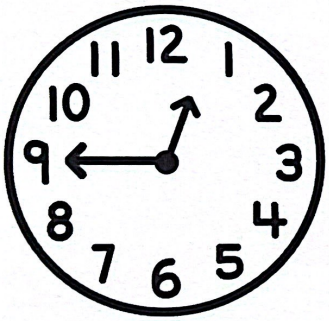

: _____

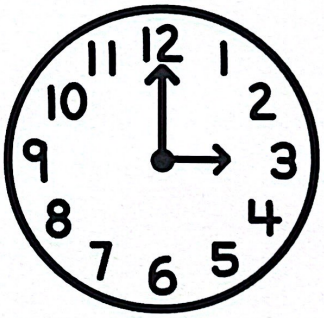

: _____

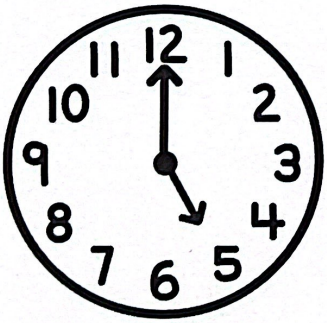

: _____

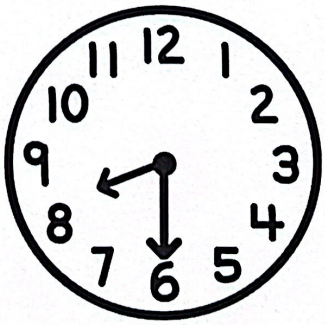

: _____

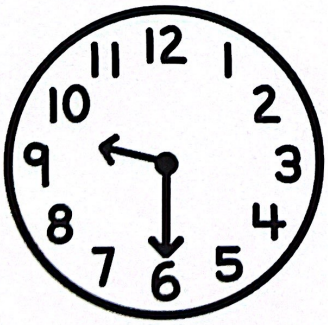

: _____

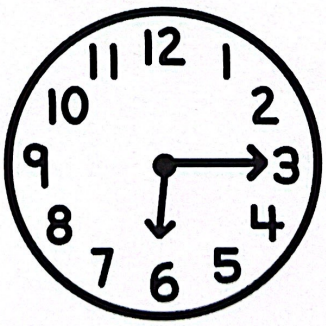

: _____

© Second Grade Circus

Name: _____ Time to the Quarter Hour

WHAT TIME IS IT?

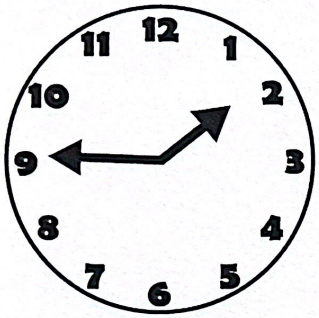

:

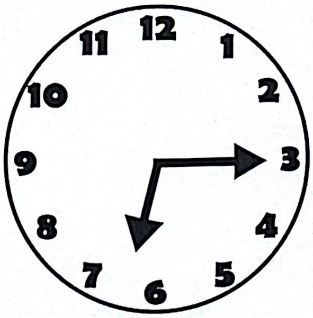

:

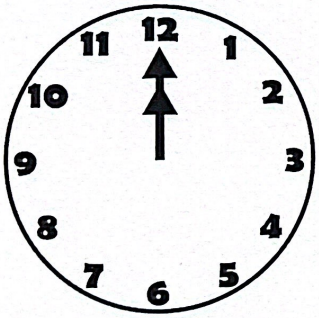

:

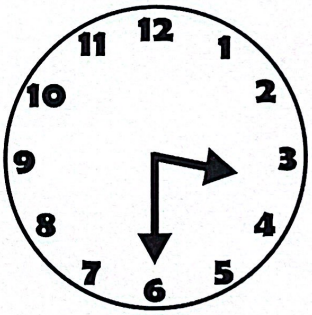

:

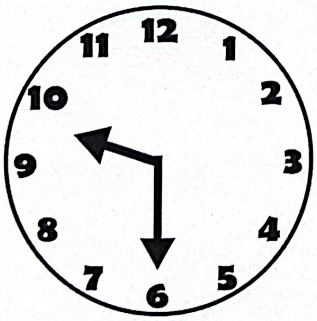

:

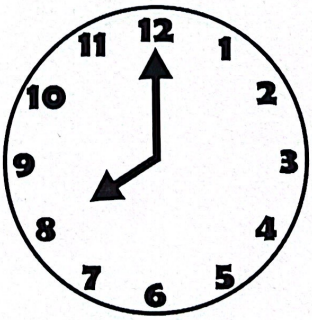

:

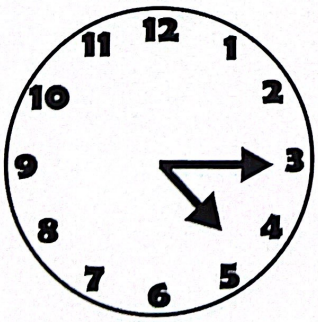

:

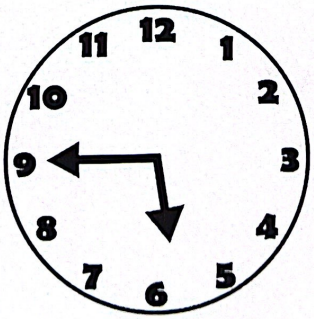

:

© Second Grade Circus

Name: _____ Time to the Quarter Hour

WHAT TIME IS IT?

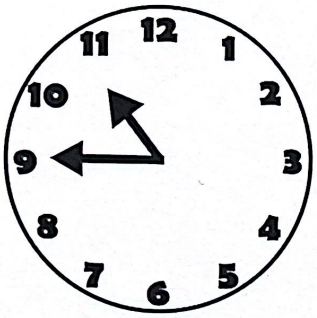

: _____

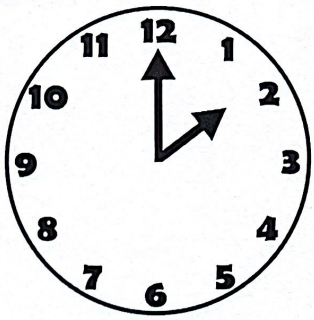

: _____

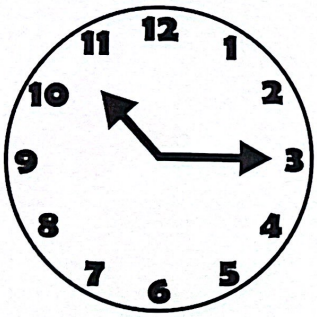

: _____

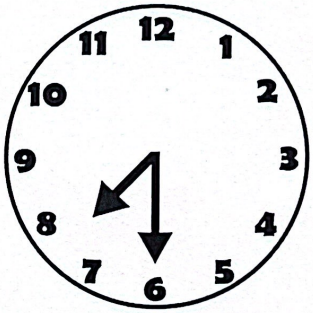

: _____

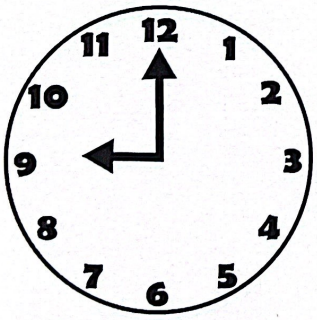

: _____

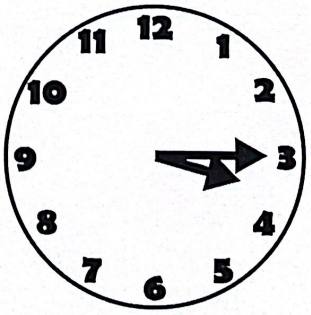

: _____

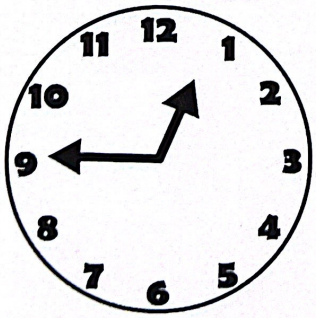

: _____

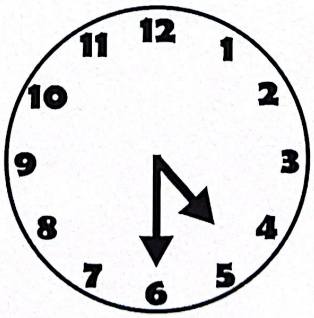

: _____

© Second Grade Circus

Name: _____ Time to the Quarter Hour

SORT THE CLOCKS

6:45	12:15	7:00	9:45

10:15	4:30	11:00	8:30

© Second Grade Circus

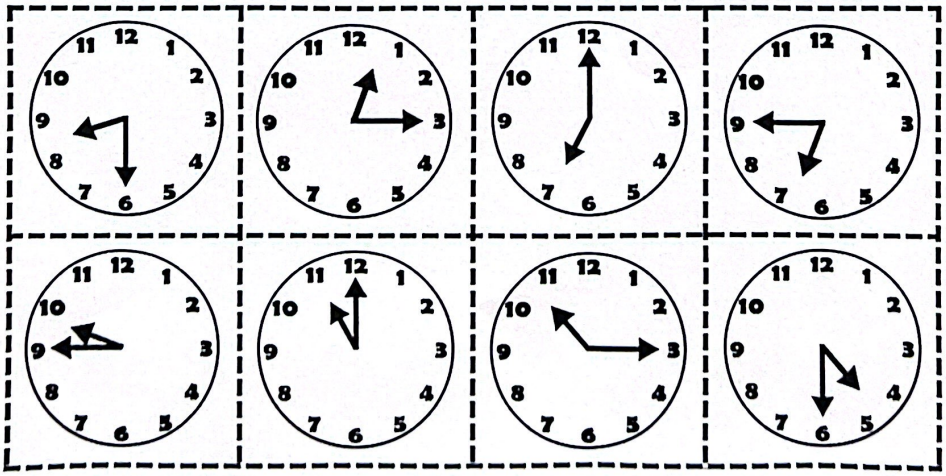

Name: _____ Time to the Nearest 5 Minutes

WHAT TIME IS IT?

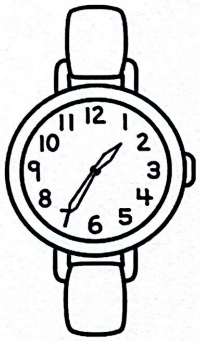

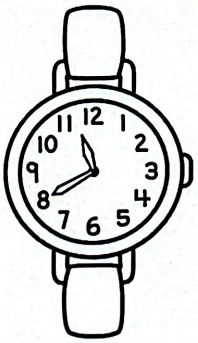

:

:

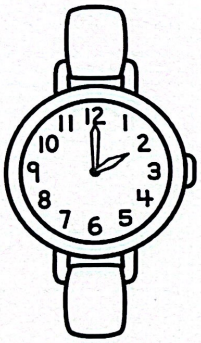

:

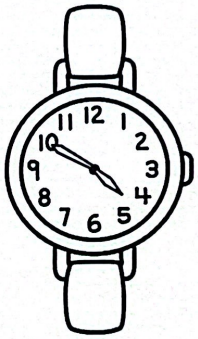

:

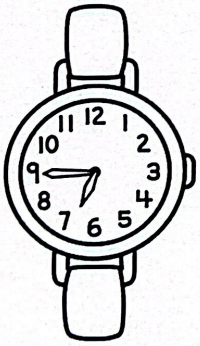

:

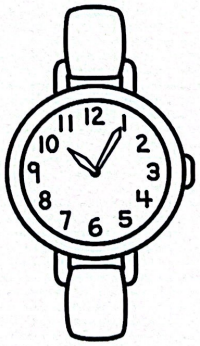

:

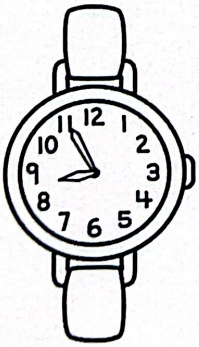

:

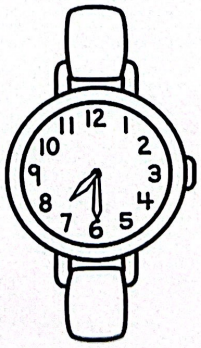

:

© Second Grade Circus

Name: _____ Time to the Quarter Hour

WHAT TIME IS IT?

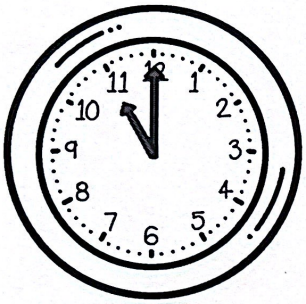

: _____

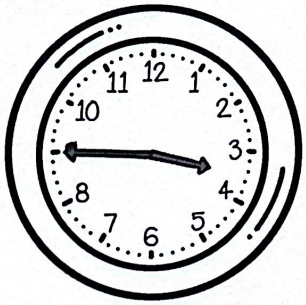

: _____

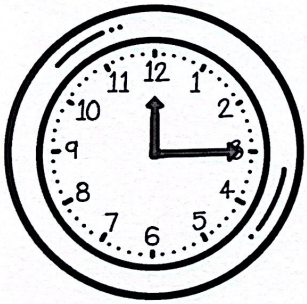

: _____

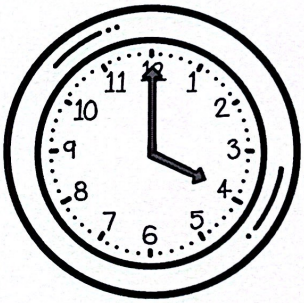

: _____

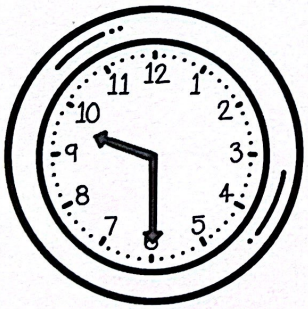

: _____

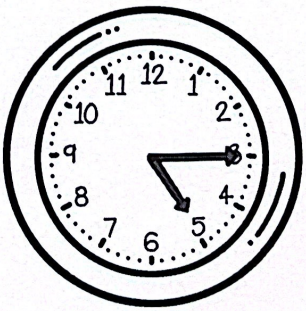

: _____

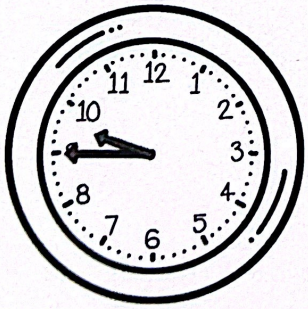

: _____

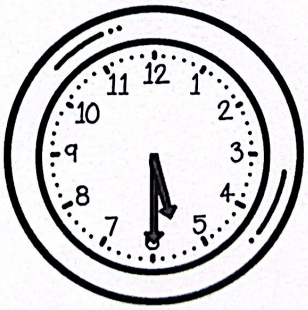

: _____

© Second Grade Circus

Name: _____ Time to the Quarter Hour

SORT THE TIME

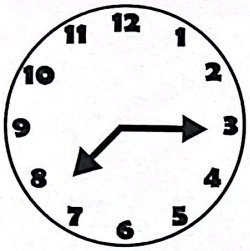

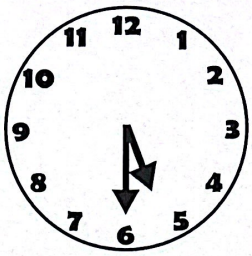

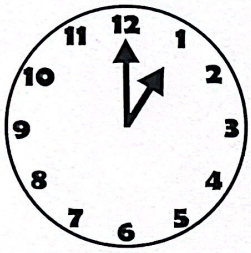

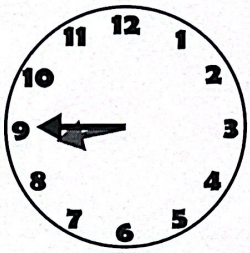

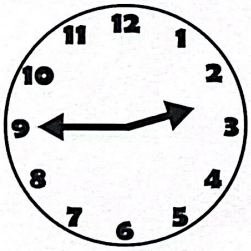

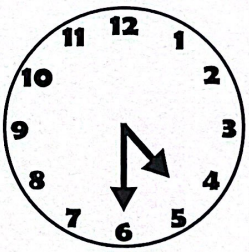

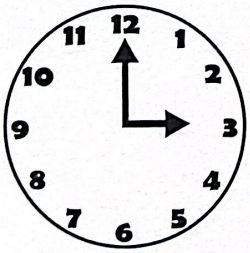

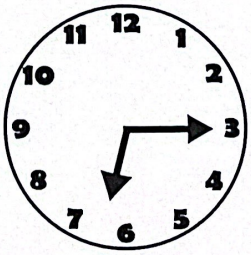

© Second Grade Circus

1:00	5:30	7:15	3:00
6:15	2:45	4:30	8:45

Name: _____ Time to the Nearest 5 Minutes

WHAT TIME IS IT?

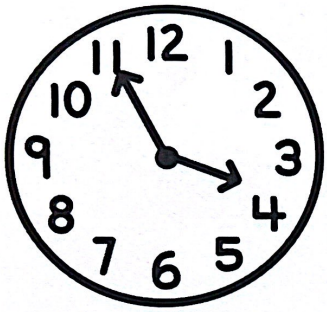

:

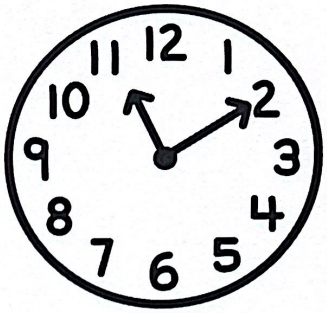

:

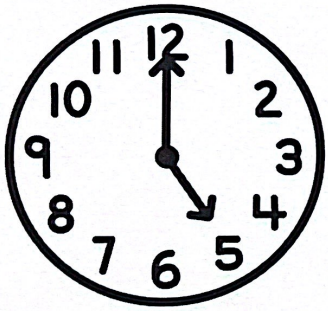

:

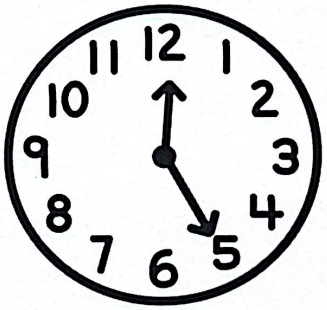

:

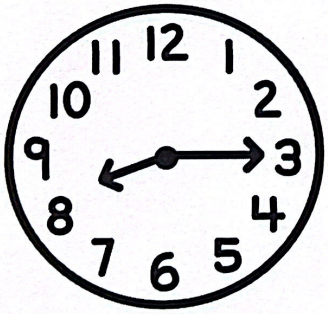

:

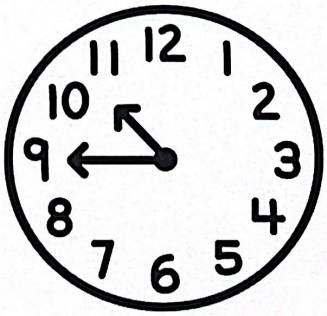

:

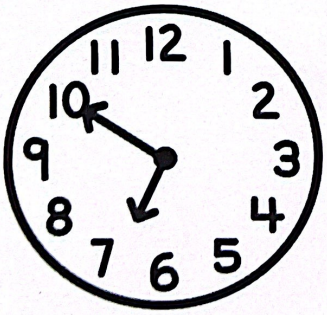

:

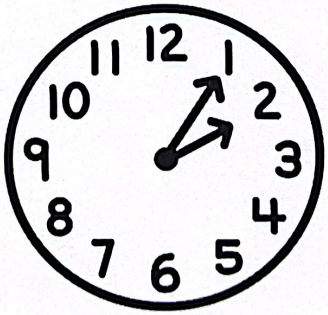

:

© Second Grade Circus

Name: _____ Time to the Nearest 5 Minutes

WHAT TIME IS IT?

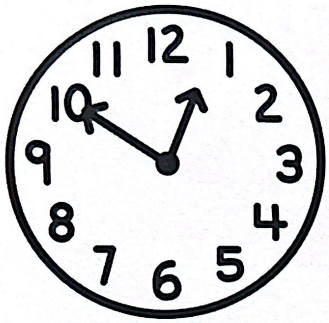

:

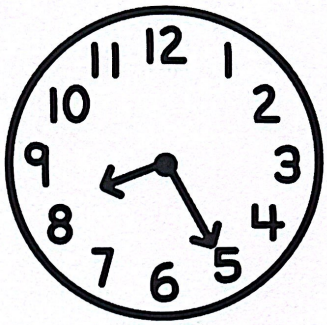

:

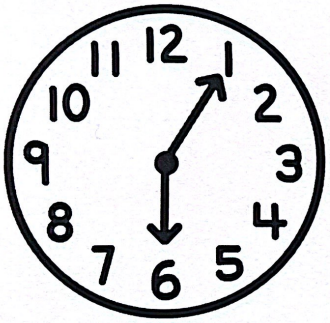

:

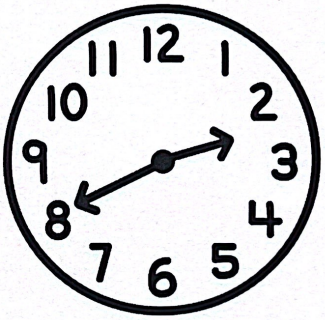

:

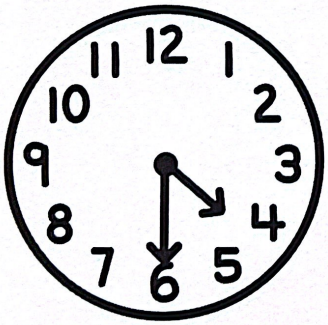

:

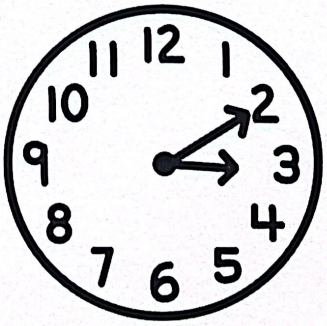

:

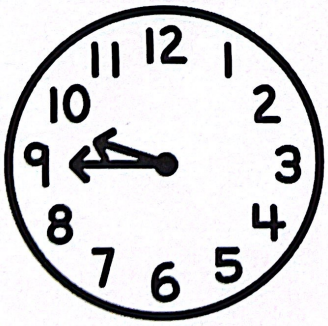

:

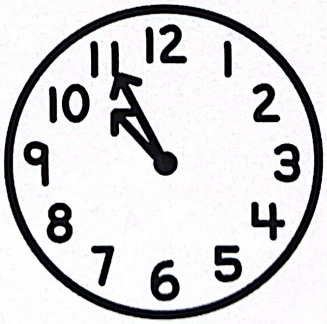

:

© Second Grade Circus

Name: _____ Time to the Nearest 5 Minutes

SORT THE TIME

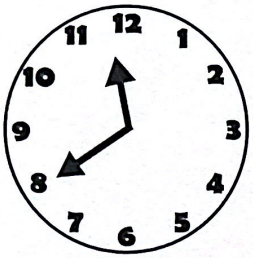

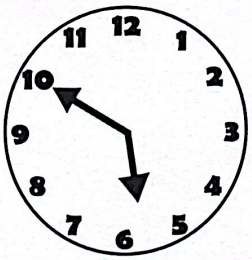

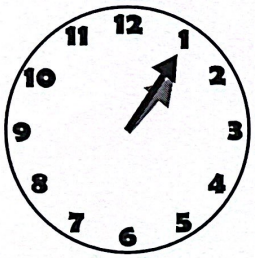

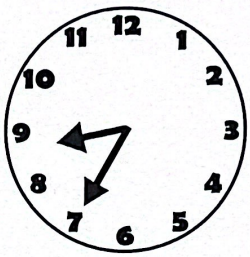

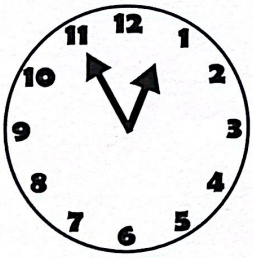

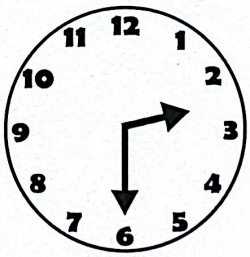

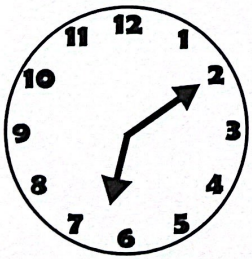

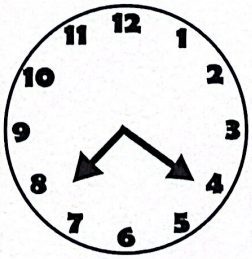

© Second Grade Circus

1:05	5:50	8:35	12:55
2:30	6:10	7:20	11:40

Name: _____

A TIMELINE OF OUR DAY

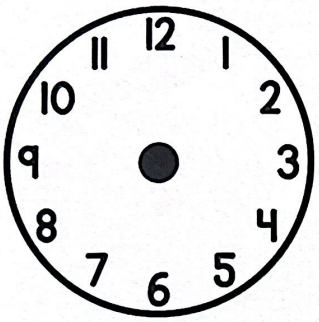

School Starts

:

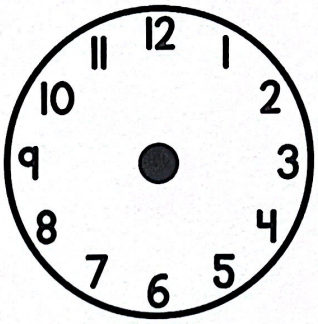

:

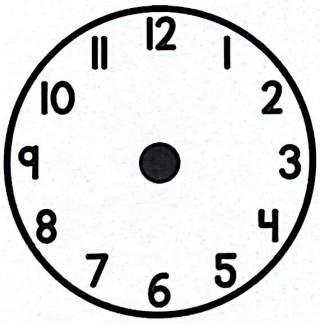

:

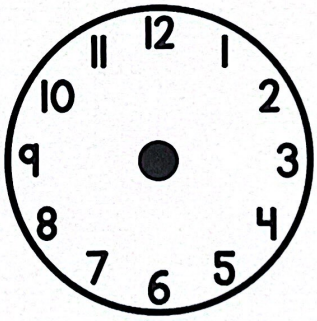

:

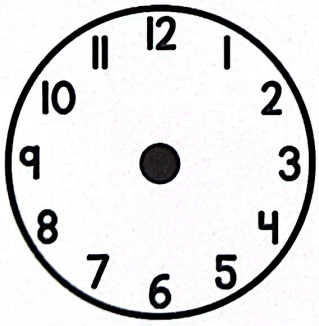

:

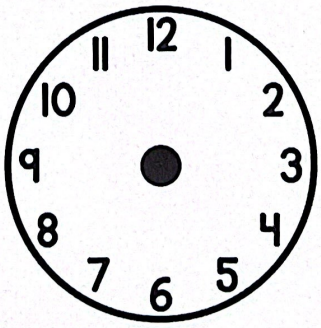

School Ends

:

© Second Grade Circus

Name: _____

ROLL AND READ THE TIME

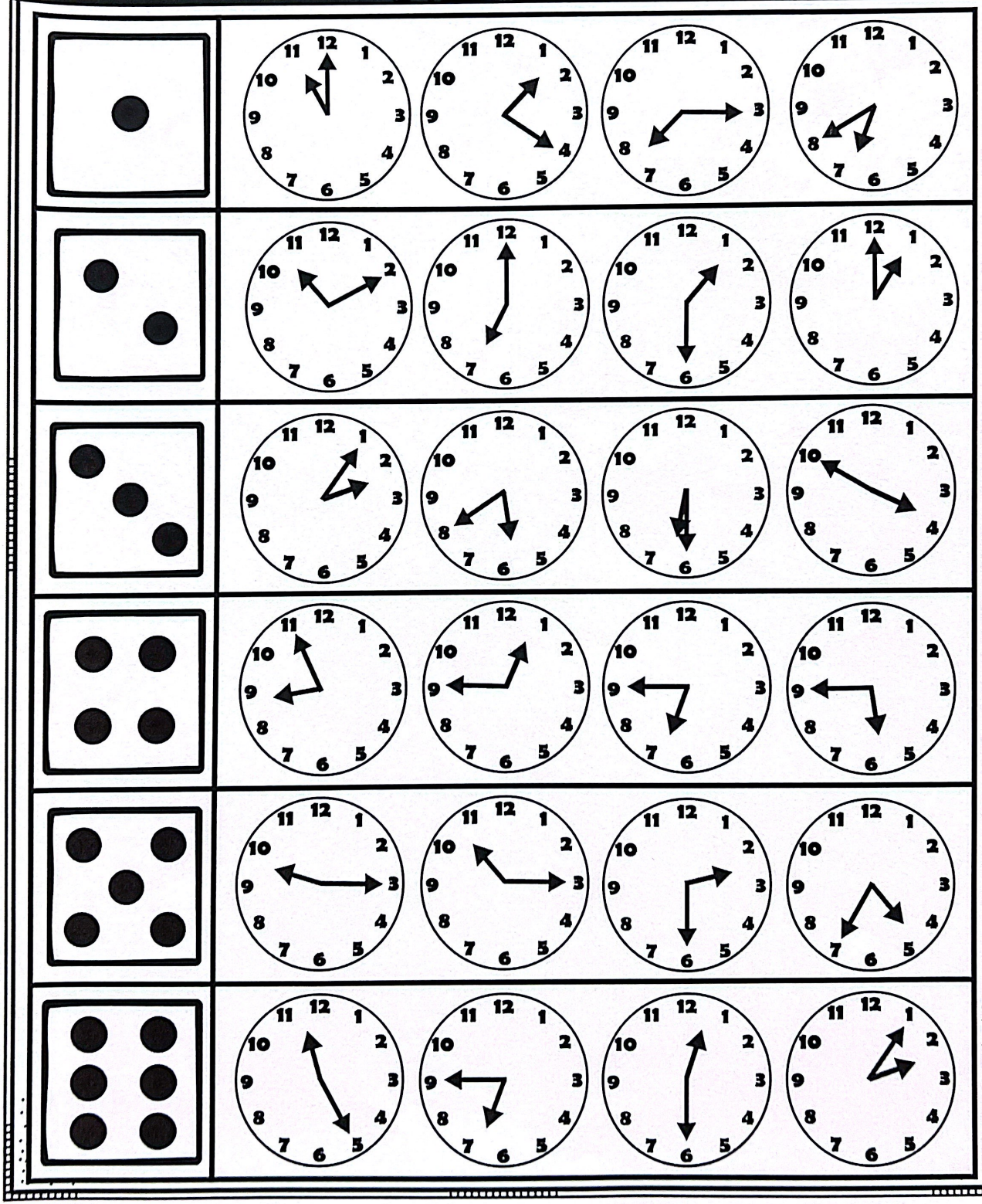

© Second Grade Circus

Name: _____ Time to the Nearest 5 Minutes

SORT THE CLOCKS

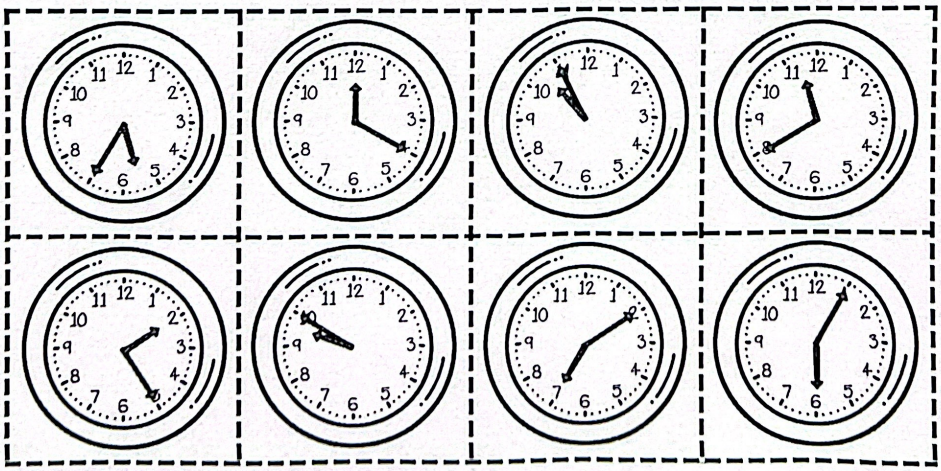

12:20	9:50	7:10	11:40

6:05	5:35	2:25	10:55

© Second Grade Circus

Name: _____ Time to the Nearest 5 Minutes

WHAT TIME IS IT?

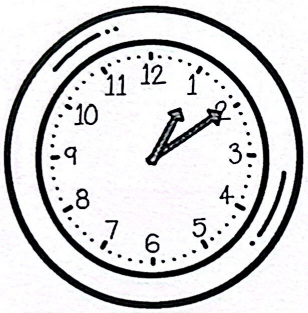

:

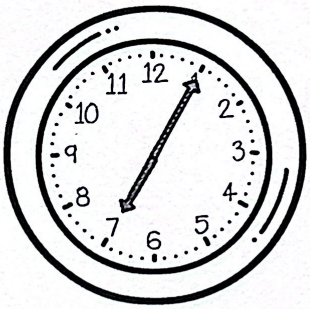

:

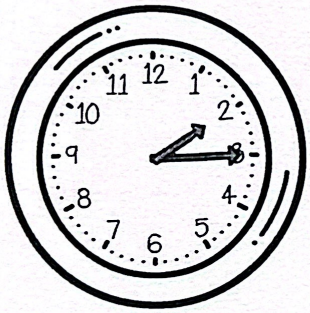

:

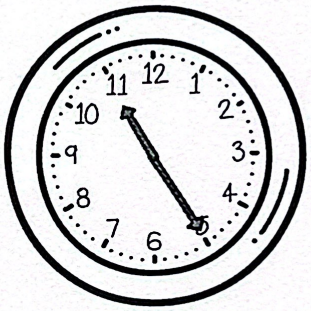

:

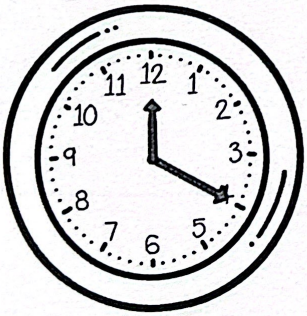

:

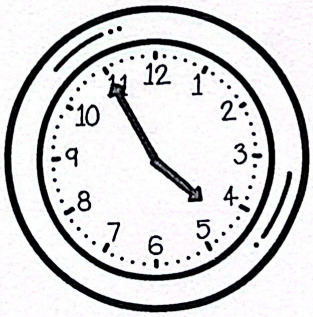

:

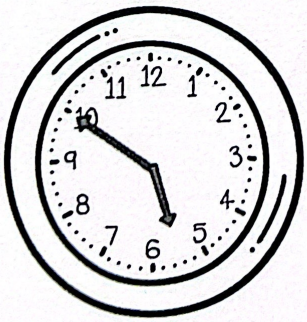

:

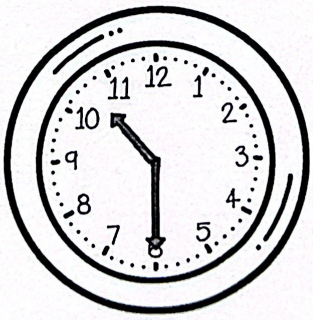

:

Name: _____ Time to the Quarter Hour

WHAT TIME IS IT?

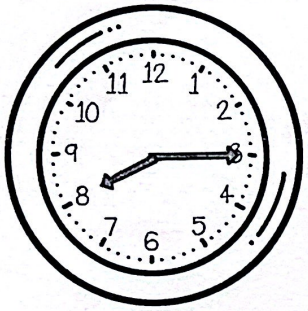

:

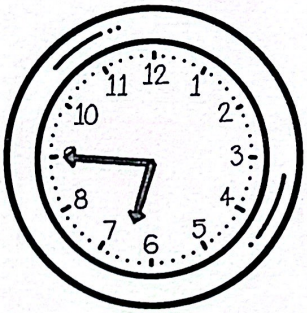

:

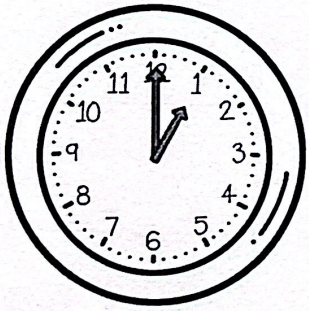

:

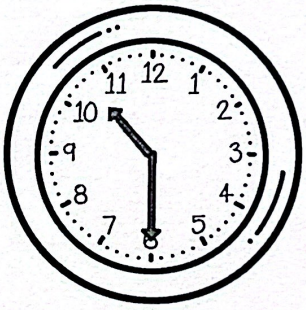

:

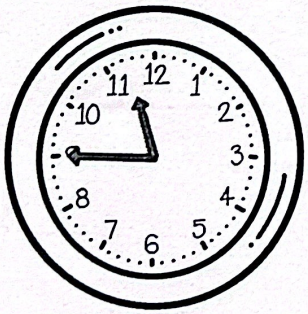

:

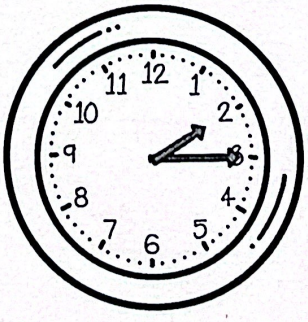

:

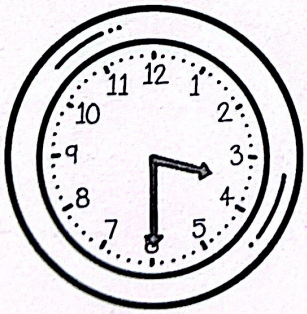

:

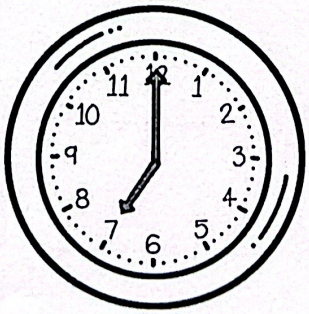

:

© Second Grade Circus