Name:_____ Date:_____

Notes: Linear Equations in Different Forms

Do Now: Find the equation of each linear relation in $y = mx + b$ form.

1) Find the equation of a line that passes through the point $(1,4)$ and has a slope of -2 in $y = mx + b$ form.

2)

A typical cell phone plan has a fixed base fee that includes a certain amount of data and an overage charge for data use beyond the plan. A cell phone plan charges a base fee of \$62 and an overage charge of \$30 per gigabyte of data that exceed 2 gigabytes. If C represents the cost and g represents the total number of gigabytes of data, which equation could represent this plan when more than 2 gigabytes are used?

(1) $C = 30 + 62(2 - g)$

(2) $C = 30 + 62(g - 2)$

(3) $C = 62 + 30(2 - g)$

(4) $C = 62 + 30(g - 2)$

WE CAN WRITE EQUATIONS IN SO MANY DIFFERENT WAYS!!!!!

$$\mathbf{4 - 2y = 2x}$$

1) Slope-Intercept Form:

2) Standard Form

---

3) Point-Slope Form

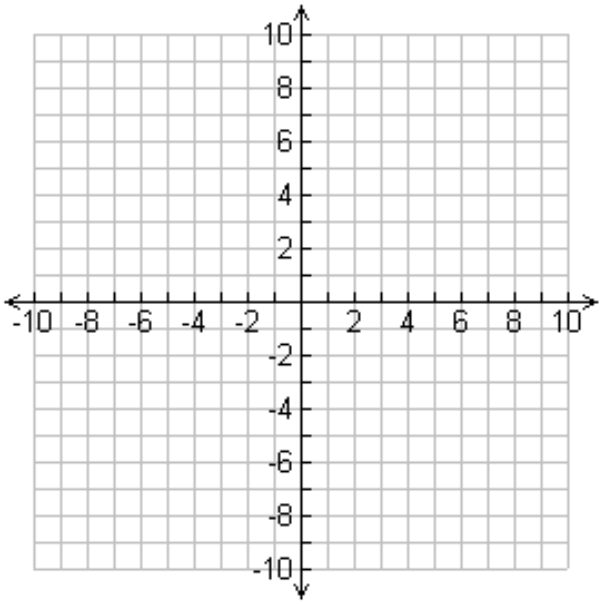

Ex: A line that passes through $(2,1)$ and $m = 2$.

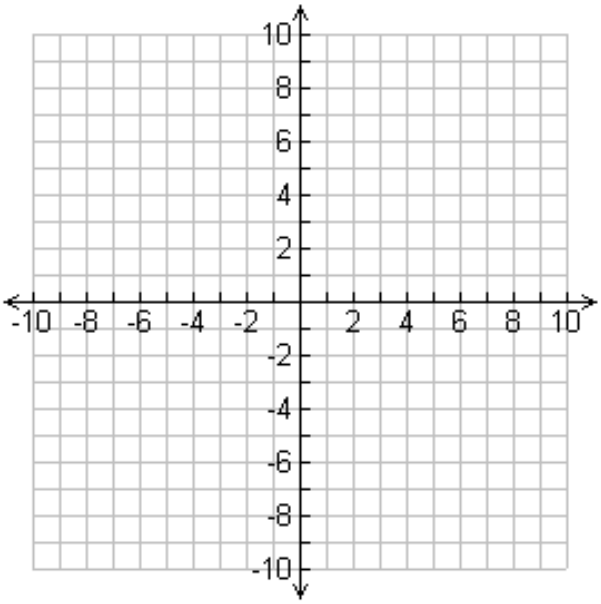

A line that passes through the point $(4, -2)$ and has a slope of -1.

Slope-Intercept Form

Point-Slope Form

Using your equation, graph the line.

Standard Form

Sue and Kathy were doing their algebra homework. They were asked to write the equation of the line that passes through the points $(-3,4)$ and $(6,1)$. Sue wrote $y - 4 = -\frac{1}{3}(x + 3)$ and Kathy wrote $y = -\frac{1}{3}x + 3$. Justify why both students are correct.

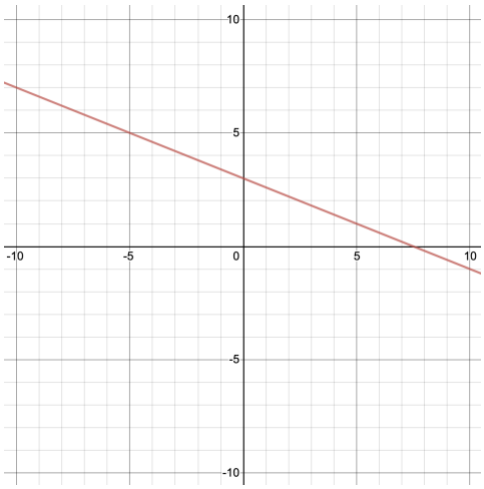

What is the equation to the following line?

Point-Slope Form:

Slope-Intercept Form:

Standard Form:

Name: _____ Date: _____

Classwork: Linear Equations in Different Forms

1) A line that passes through the point $(-9,12)$ and has a slope of $-\frac{3}{4}$. Find the equation of this line in all three forms.

a) Point-Slope Form **b) Slope-Intercept Form** **c) Standard Form**

2) A line that passes through the points $(-1,-10)$ and $(2,10)$. Find the equation of this line in all three forms.

a) Point-Slope Form **b) Slope-Intercept Form** **c) Standard Form**

3) The two points $(-2,5)$ and $(4,8)$ lie on the given line. Which point also lies on the line? (You may solve graphically or algebraically)

a) $(0,7)$

b) $(6,8)$

c) $(8,10)$

d) $(2,6)$

4) Write the equation of the relation in the following table in all three forms.

x	y
6	96.4
8	89.6
10	82.8
12	76
14	69.2

a) Point-Slope Form **b) Slope-Intercept Form** **c) Standard Form**

5)

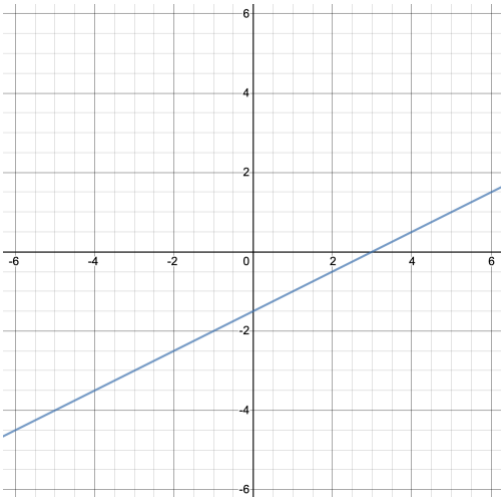

What is the equation to the following line in all three forms?

a)Point-Slope Form **b) Slope-Intercept Form** **c) Standard Form**

6) Latrell and Patrick were doing their algebra homework. They were asked to write the equation of the line that passes through the points $(-5,8)$ and $(10,2)$. Latrell wrote $y = -\frac{1}{5}x + 6$ and Patrick wrote the equation $y + 8 = -\frac{1}{5}(x - 5)$. Who is incorrect? Explain your reasoning.

7) In 2013, the United States Postal Service charged \$0.46 to mail a letter weighing up to 1 oz. and \$0.20 per ounces for each additional ounce. Which function would determine the cost, in dollars, *y*, of mailing a letter weighing *x* ounces where *x* is an integer greater than 1?

(1) $y = 0.46x + 0.20$ (3) $y = 0.46(x - 1) + 0.20$
(2) $y = 0.20x + 0.46$ (4) $y = 0.20(x - 1) + 0.46$