Name:_____ Date:_____

Notes: All Linear Equations Practice

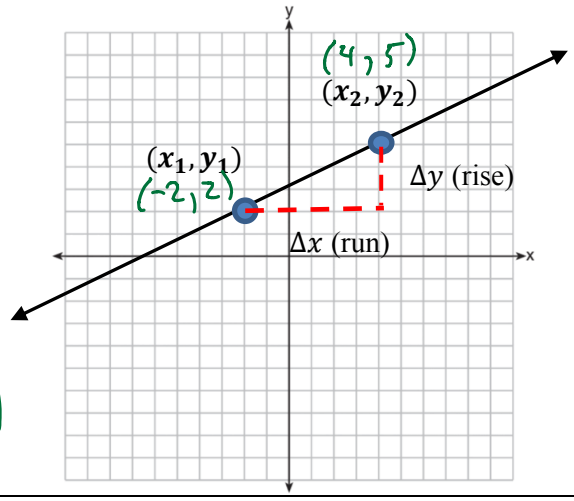

Rate of Change / Slope: The rate of change or slope between two distinct points (x_1, y_1) and (x_2, y_2) is

$$\frac{Change\ of\ dependent\ variable}{Change\ of\ independent\ variables} = \frac{Change\ of\ y}{Change\ of\ x} = \frac{\Delta y}{\Delta x} = \frac{Vertical\ Change}{Horizontal\ Change} = \frac{Rise}{Run}$$

$$\frac{y_2 - y_1}{x_2 - x_1} \quad \frac{5-2}{4-(-2)} = \frac{3}{6} = \boxed{\frac{1}{2}}$$

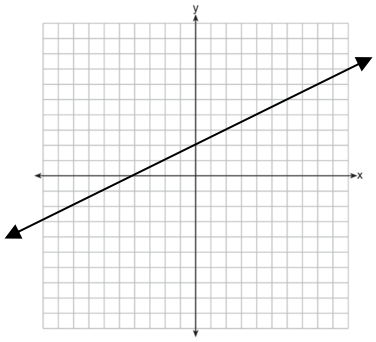

Slope-Intercept Form of a Line: $y = mx + b$

m: slope $\left(\frac{y_2 - y_1}{x_2 - x_1}\right)$

b: y-intercept

x and y: all the points (x, y) on the line

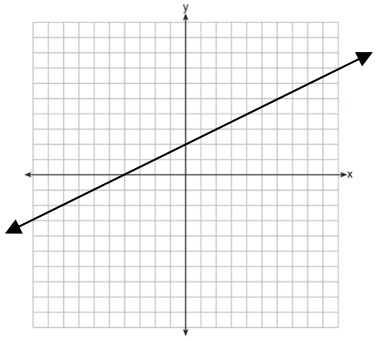

Point-Slope Form of a Line: $y - y_1 = m(x - x_1)$

m: slope $\left(\frac{y_2 - y_1}{x_2 - x_1}\right)$

x_1 and y_1: a specific point (x_1, y_1) on the line

x and y: all the points (x, y) on the line

What Should I Be Able to Do?

- I can write a linear equation in slope-intercept form from a mathematical description, an x-y table, a graph, or a real-world description.

- I can graph a linear equation.

- I can find the rate of change of any linear relation.

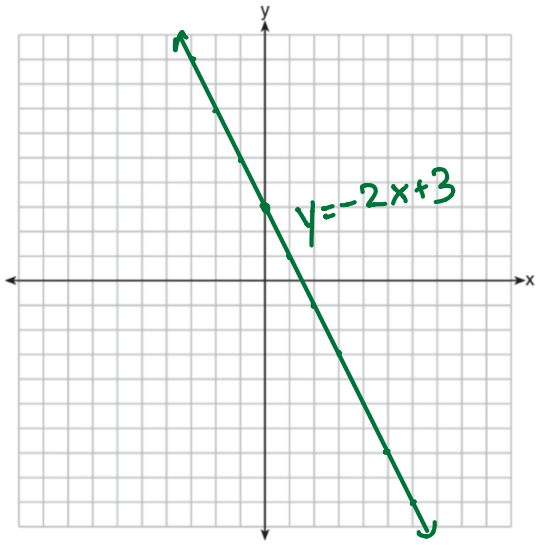

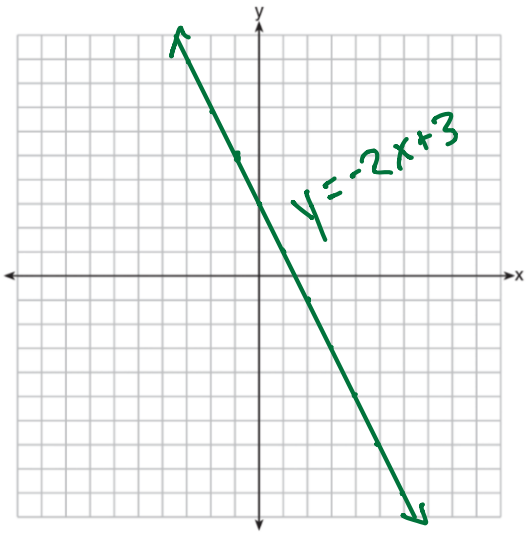

Without a Calculator: Graph $y = -2x + 3$.

$m = -2 \quad b = 3$

x	$-2x + 3$	y
-1	$-2(-1)+3$	5
0	$-2(0)+3$	3
1	$-2(1)+3$	1
2	$-2(2)+3$	-1

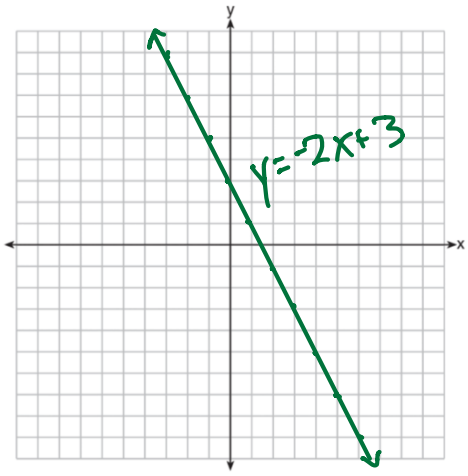

With a Calculator

X	Y
-1	5
0	3
1	1
2	-1

Is the point $(-24,59)$ a solution to the equation?

$59 \neq -2(-24)+3$

$59 \neq 51$

NO

Is the point $(-24,59)$ on the line?

NO

Do Now: Find the equation of each linear relation in $y = mx + b$ form.

1) $4x - 6y = 17$

$-4x \quad -4x$

$\frac{-6y}{-6} = \frac{-4x + 17}{-6}$

$\boxed{y = \frac{2}{3}x - \frac{17}{6}}$

2) *the output is three less than twice the input*

$\boxed{y = 2x - 3}$

3) *passes through* $(-4,7)$ *with slope* $= 3$

$x, y \qquad m$

$7 = 3(-4) + b$

$7 = -12 + b$

$+12 \quad +12$

$b = 19$

$\boxed{y = 3x + 19}$

4) *A line that passes through* $(2,5)$ *and* $(4,9)$.

$y = mx + b$

$m = \frac{9-5}{4-2} = \frac{4}{2} = 2$

$y = 2x + b$

$5 = 2(2) + b$

$5 = 4 + b$

$-4 \quad -4$

$b = 1$

$\boxed{y = 2x + 1}$

5)

x	-1	0	3	5	10
y	-9	-4	11	21	46

$+1$

$+5$

$m = \frac{\Delta y}{\Delta x} = \frac{5}{1} = 5$

b (when $x = 0$)

$\boxed{y = 5x - 4}$

6)

A car leaves Albany, NY, and travels west toward Buffalo, NY. The equation $D = 280 - 59t$ can be used to represent the distance, D, from Buffalo after t hours. In this equation, the 59 represents the

(1) car's distance from Albany

(2) speed of the car

(3) distance between Buffalo and Albany

(4) number of hours driving

b) What does the y-intercept (280) represent?

The distance the car is away from its destination at the very beginning of the trip

7) In 2013, the United States Postal Service charged \$0.46 to mail a letter weighing up to 1 oz. and \$0.20 per ounces for each additional ounce. Which function would determine the cost, in dollars, y, of mailing a letter weighing x ounces where x is an integer greater than 1?

~~(1)~~ $y = 0.46x + 0.20$

(2) $y = 0.20x + 0.46$

~~(3)~~ $y = 0.46(x - 1) + 0.20$

(4) $y = 0.20(x - 1) + 0.46$

Name: _____ Date: _____

Classwork: All Linear Equations Practice

Find the equation of each linear relation in $y = mx + b$ form.

1) *passes through* $(-3,11)$ *with slope* $= -\frac{1}{2}$

x, y m

$y = -\frac{1}{2}x + b$

$11 = -\frac{1}{2}(-3) + b$

$11 = 1.5 + b$

$-1.5 \quad -1.5$

$b = 9.5$

$\boxed{y = -\frac{1}{2}x + 9.5}$

2) *passes through* $(3,0)$ *and* $(0,-5)$

x_1, y_1 x_2, y_2 b

$m = \frac{-5-0}{0-3} = \frac{-5}{-3} = \frac{5}{3}$

$\boxed{y = \frac{5}{3}x - 5}$

3)

x	y
-3	-5
-1	-6
1	-7
3	-8

$+2$ -1

$m = \frac{\Delta y}{\Delta x} = \frac{-1}{2}$

$y = -\frac{1}{2}x + b$

$-7 = -\frac{1}{2}(1) + b$

$-7 = -0.5 + b$

$+0.5 \quad +0.5$

$-6.5 = b$

$\boxed{y = -\frac{1}{2}x - 6.5}$

4)

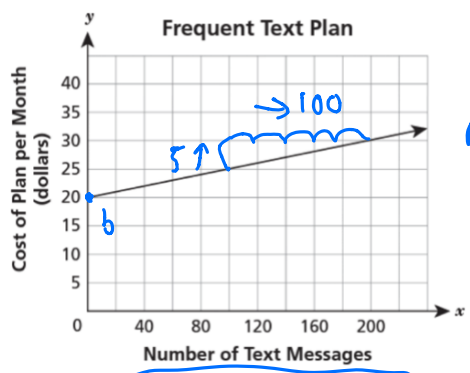

$m = \frac{5}{100} = \frac{1}{20}$

$\boxed{y = \frac{1}{20}x + 20}$

5)

The graph of a linear equation contains the points $(3,11)$ and $(-2,1)$. Which point also lies on the graph?

(1) $(2,1)$ (3) $(2,6)$

(2) $(2,4)$ (4) $(2,9)$

$(2,9)$

$m = \frac{11-1}{3-(-2)} = \frac{10}{5} = 2$

$y = 2x + b$

$11 = 2(3) + b$

$11 = 6 + b$

$-6 \quad -6$

$b = 5$

$y = 2x + 5$

$y = 2(2) + 5$

$y = 9$

6) Latrell and Patrick were doing their algebra homework. They were asked to write the equation of the line that passes through the points $(-5,8)$ and $(10,2)$. Latrell wrote $y = -\frac{2}{5}x + 10$ and Patrick wrote the equation $y + 8 = -\frac{2}{5}(x - 5)$. Who is incorrect? Explain your reasoning.

Patrick is incorrect because he wrote the point-slope equation of the line incorrectly. It should be $y-8=-\frac{2}{5}(x+5)$

$m = \frac{2-8}{10-(-5)} = \frac{-6}{15} = \frac{-2}{5}$

$y = \frac{-2}{5}x + b$

$2 = \frac{-2}{5}(10) + b$

$2 = -4 + b \quad b = 6$

Latrell is also incorrect as the y-intercept is 6 not 10.

7)

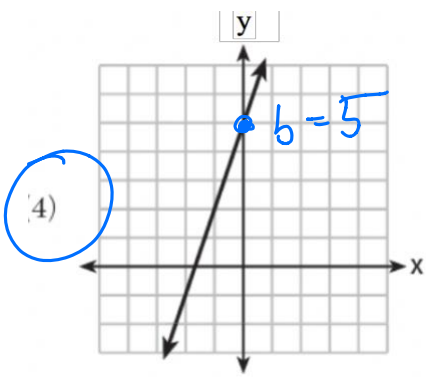

Which equation has the greatest y-intercept?

(1) $y = 3x$ ← $b=0$

(2) $2x + 3y = 12$ $\quad \frac{3y}{3} = \frac{-2x+12}{3} \quad y = \frac{-2}{3}x + 4$ ← b

(3) the line that has a slope of 2 and passes through $(1, -4)$

(4)

$y = 2x + b$

$-4 = 2(1) + b$

$-4 = 2 + b$

$-2 \quad -2$

$b = -6$

8) In your own words, describe what a means for a line to have a constant rate of change.

Between any two points on the line, there is always the same rate of change.

9) Each day, a local dog shelter spends an average of \$2.40 on food per dog. The manager estimates the shelter's daily expenses assuming there is at least one dog in the shelter, using the equation $y = 30 + 2.40x$.

Which statement regarding the equation $y = 30 + 2.40x$ are correct?

I. x represents the number of dogs at the shelter per day.
~~II.~~ x represents the number of volunteers at the shelter per day.
~~III.~~ 30 represents the shelter's total expenses per day.
IV. 30 represents the shelter's nonfood expenses per day

(1) I and III
(2) II and III
(3) I and IV
(4) II and IV

10)

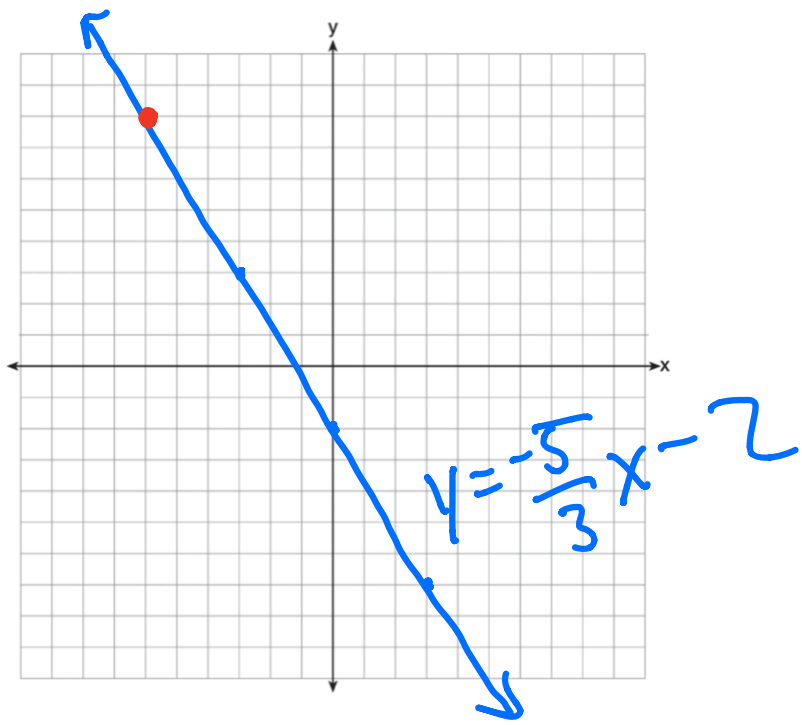

On the set of axes below, graph the function $y = -\frac{5}{3}x - 2$.

Is the point (-6,8) a solution to the equation? Explain your answer based on the graph drawn.

Yes, (-6,8) is a solution to the equation because it lies on the graphed line.

11)

The table below shows the year and the number of households in a building that had high-speed broadband internet access.

Number of Households	11	16	23	33	42	47	Y
Year	2002	2003	2004	2005	2006	2007	X

$\frac{23-11}{2004-2002} = \frac{12}{2} = 6$

For which interval of time was the average rate of change the *smallest*?

(1) 2002 – 2004
(2) 2003 – 2005
(3) 2004 – 2006
(4) 2005 – 2007

$\frac{42-23}{2006-2004} = \frac{19}{2} = 9.5$

$\frac{33-16}{2005-2003} = \frac{17}{2} = 8.5$

$\frac{47-33}{2007-2005} = \frac{14}{2} = 7$

12)

The solution of an equation with two variables, x and y, is

(1) the set of all x values that make $y = 0$
(2) the set of all y values that make $x = 0$
(3) the set of all ordered pairs, (x,y), that make the equation true
(4) the set of all ordered pairs, (x,y), where the graph of the equation crosses the y-axis

13) The table below represents the height of a bird above the ground during flight, with y representing height in feet and x representing time in seconds.

x	y
0	6.71
3	6.26
4	6
9	3.41

Calculate the average rate of change from 3 to 9 seconds, in feet per second.

$\frac{6.26-3.41}{3-9} = \frac{2.85}{-6}$

$\boxed{-0.475 \text{ ft/sec}}$

14) Write a linear equation that is perpendicular to the line $y = \frac{3}{2}x - 5$.

$y = -\frac{2}{3}x + 8$

15) Write a linear equation that is parallel to the line $3x - 8y = 24$.

$-3x \quad -3x$

$\frac{-8y}{-8} = \frac{-3x + 24}{-8}$

$y = \frac{3}{8}x - 3$

$\boxed{y = \frac{3}{8}x + 1}$

16) A grocery store sells packages of meat by the pound. What is the most appropriate set of numbers to use to measure the pounds?

(1) integers
(2) rational numbers
(3) positive integers
(4) positive rational numbers

17)

The width of a rectangle is 4 less than half the length. If ℓ represents the length, which equation could be used to find the width, w?

(1) $w = \frac{1}{2}(4 - \ell)$
(2) $w = \frac{1}{2}(\ell - 4)$
(3) $w = \frac{1}{2}\ell - 4$
(4) $w = 4 - \frac{1}{2}\ell$

ℓ = length

$\frac{1}{2}\ell - 4 = w$

18)

When solving $p^2 + 5 = 8p - 7$, Kate wrote $p^2 + 12 = 8p$. The property she used is

$+7 \quad +7$

(1) the associative property
(2) the commutative property
(3) the distributive property
(4) the addition property of equality

19)

The table below shows the average diameter of a pupil in a person's eye as he or she grows older.

Age (years)	Average Pupil Diameter (mm)
20	4.7
30	4.3
40	3.9
50	3.5
60	3.1
70	2.7
80	2.3

$$\frac{4.7-2.3}{20-80} = \frac{2.4}{-60} = -0.04$$

What is the average rate of change, in millimeters per year, of a person's pupil diameter from age 20 to age 80?

(1) 2.4
(2) 0.04
(3) −2.4
(4) −0.04

20)

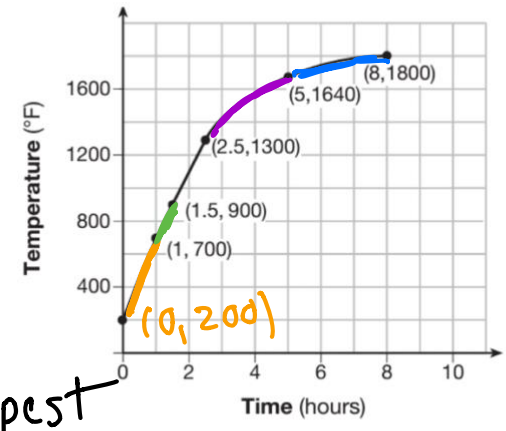

Firing a piece of pottery in a kiln takes place at different temperatures for different amounts of time. The graph below shows the temperatures in a kiln while firing a piece of pottery after the kiln is preheated to 200°F.

$$\frac{700-200}{1-0} = 500$$

$$\frac{900-700}{1.5-1} = 400$$

steepest

During which time interval did the temperature in the kiln show the greatest average rate of change?

(1) 0 to 1 hour
(2) 1 hour to 1.5 hours
(3) 2.5 hours to 5 hours
(4) 5 hours to 8 hours

21)

$3(x+4) = 5x-2$

Three times the sum of a number and four is equal to five times the number, decreased by two. If x represents the number, which equation is a correct translation of the statement?

(1) $3(x + 4) = 5x - 2$
(2) $3(x + 4) = 5(x - 2)$
(3) $3x + 4 = 5x - 2$
(4) $3x + 4 = 5(x - 2)$

22) Find the equation and slope of each line.

a)

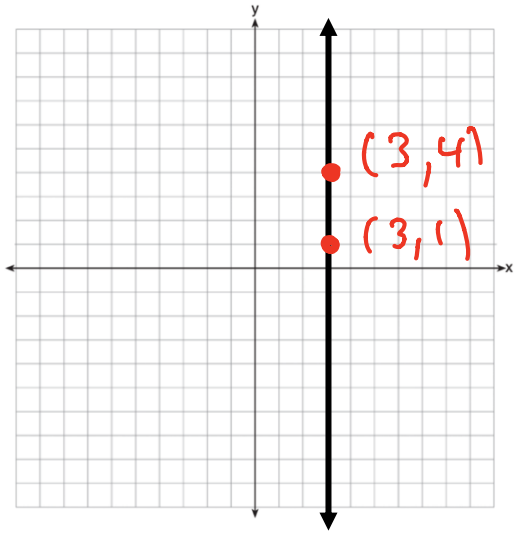

$\frac{4-1}{3-3} = \frac{3}{0}$ $\boxed{\emptyset}$

b)

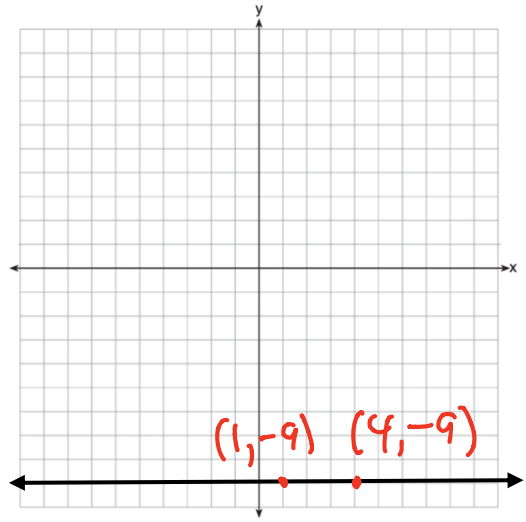

$\frac{-9-(-9)}{4-1} = \frac{0}{3}$ $\boxed{0}$

23)

In 2008, the leading cell phone company had a plan that charged a fixed base fee which included calls and texts while including an overage charge for the amount of texts used beyond the plan. The cell phone plan charged a base fee of \$85 and an overage charge of \$0.10 per text that exceeded 100 texts. If C represents the cost and t represents the total number of texts, which equation could represent this plan when more than 100 texts are used?

$t - 100$

(1) $C = 85 + 0.10(100 - t)$
(2) $C = 100 + 85(0.10t)$
(3) $C = 85 + 0.10(t - 100)$
(4) $C = 85 + 10(100 - t)$

24)

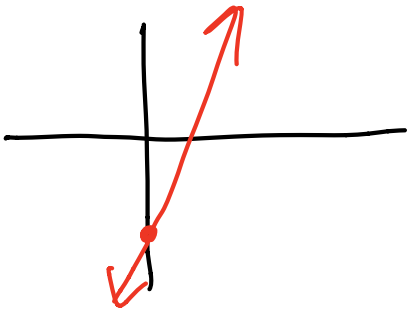

What are all of the quadrants of the standard (x, y) coordinate plane that contain points on the graph of the equation $-14x + 7y = -19$

$+14x \quad +14x$

$\frac{7y}{7} = \frac{14x - 19}{7}$

$y = 2x - \frac{19}{7}$

$\boxed{\text{I, III, IV}}$

25)

Which equation represents a line that is parallel to the y-axis?

(1) $x = 5$ 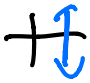

(2) $x = 5y$

(3) $y = 5$

(4) $y = 5x$

26)

Which equation represents a line parallel to the x-axis?

(1) $y = -5$ 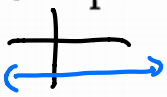

(2) $y = -5x$

(3) $x = 3$

(4) $x = 3y$

27)

Which expression results in a rational number?

(1) $\sqrt{2} \bullet \sqrt{18}$ $\sqrt{36} = 6$

~~(2)~~ $5 \bullet \sqrt{5}$

~~(3)~~ $\sqrt{2} + \sqrt{2}$

~~(4)~~ $3\sqrt{2} + 2\sqrt{3}$

28) Algebraically prove that ΔABC is a right triangle given the vertices $A\ (4,9), B(-1,1)$, and $C(7, -4)$.

$m_{\overline{AB}}: \frac{9-1}{4-(-1)} = \frac{8}{5}$

$m_{\overline{AC}}: \frac{9-(-4)}{4-7} = -\frac{13}{3}$

$m_{\overline{BC}}: \frac{1-(-4)}{-1-7} = -\frac{5}{8}$

Because $\overline{AB}$ and $\overline{BC}$ are perpendicular, the two sides of the triangle form a right angle making ΔABC a right triangle.

$$\rightarrow -\frac{\sqrt{7.2}}{\sqrt{5}}\frac{(\sqrt{5})}{(\sqrt{5})} = \frac{\sqrt{36}}{\sqrt{25}} = \frac{6}{5}$$

29)

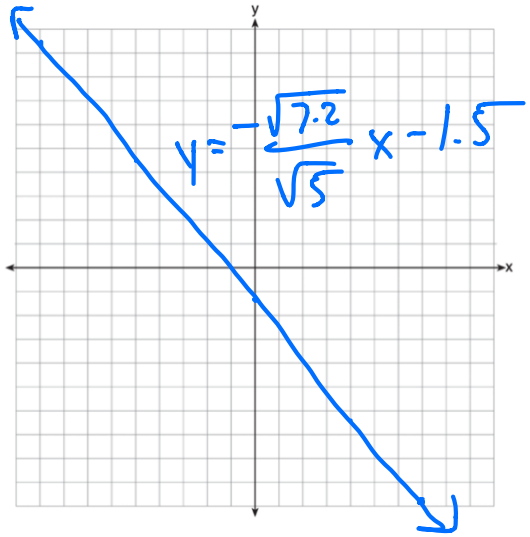

On the set of axes below, graph the function $y = -\frac{\sqrt{7.2}}{\sqrt{5}}x - 1.5$.

$$y = \frac{-6}{5}x - 1.5$$

x	y
-9	9.3
-5	4.5
0	-1.5
4	-6.3
7	-9.9

Is the point (12,-12.9) a solution to the equation? Justify or explain your answer.

$$-12.9 = \frac{-6}{5}(12) - 1.5$$

$$-12.9 \neq -15.9$$

$\boxed{\text{NO}}$

30) For some real number W, the graph of the line $y = (W + 3)x - 8$ in the standard (x, y) coordinate plane passes through (8,10). What is the slope of this line?

x,y

$$10 = (W+3)8 - 8$$

$$10 = 8W + 24 - 8$$

$$10 = 8W + 16$$

$$-16 \qquad -16$$

$$\frac{-6}{8} = \frac{8W}{8}$$

$$\frac{-3}{4} = W$$

$$\frac{-3}{4} + 3 = \boxed{\frac{9}{4}}$$

31) Suppose that the graph of balloon's height over a certain period of time is a linear relation. How is the balloon's height effected if the slope of the line is positive?

The balloon's height is rising at a constant rate.

How is the balloon's height effected if the slope of the line is negative?

The balloon's height is decreasing at a constant rate.

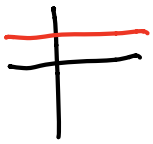

How is the balloon's height effected if the slope of the line is zero?

The balloon's height is staying the same.

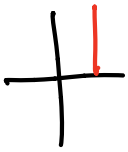

How is the balloon's height effected if the slope of the line is undefined?

The balloon was popped.

32) Write the following linear equation in slope-intercept form.

$$y\left(\frac{81}{16}\right)^{-3/4} + x\left(\frac{9-\sqrt{10}}{-3+\sqrt{6}}\right) = 1$$

$$\left(\frac{16}{81}\right)^{3/4} = \sqrt[4]{\frac{16}{81}}^{\,3} = \left(\frac{2}{3}\right)^3 = \frac{8}{27}$$

$$\frac{(9-\sqrt{10})(-3-\sqrt{6})}{(-3+\sqrt{6})(-3-\sqrt{6})} = \frac{-27-9\sqrt{6}+3\sqrt{10}+\sqrt{60}}{9+3\sqrt{6}-3\sqrt{6}-6} = \frac{-27-9\sqrt{6}+3\sqrt{10}+2\sqrt{15}}{3}$$

$$\frac{8}{27}y + \left(\frac{-27-9\sqrt{6}+3\sqrt{10}+2\sqrt{15}}{3}\right)x = 1$$

$$\left(\frac{27}{8}\right)\frac{8}{27}y = \left(\frac{27+9\sqrt{6}-3\sqrt{10}-2\sqrt{15}}{3}x + 1\right)\frac{27}{8}$$

$$y = \left(\frac{729+243\sqrt{6}-81\sqrt{10}-54\sqrt{15}}{24}\right)x + \frac{27}{8}$$

$$\boxed{y = \left(\frac{243+81\sqrt{6}-27\sqrt{10}-18\sqrt{15}}{8}\right)x + \frac{27}{8}}$$

32)

Tanya is making homemade greeting cards. The data table below represents the amount she spends in dollars, y, in terms of the number of cards she makes, x.

x	y
4	7.50
6	9
9	11.25
10	12

+4 +3

$m = \frac{\Delta y}{\Delta x} = \frac{3}{4}$

Write a linear equation that represents the data.

$y = \frac{3}{4}x + b$

$9 = \frac{3}{4}(6) + b$

$9 = 4.5 + b$

$-4.5 \quad -4.5$

$b = 4.5$

$\boxed{y = 0.75x + 4.5}$

Explain what the slope and y-intercept of your equation mean in the given context.

The slope, 0.75, is the amount each card costs to make.

The y-intercept, 4.5, is the cost of supplies before Tanya starts making the cards. For example, \$4.50 could be the cost of markers.