Counting

Name_____ Date_____

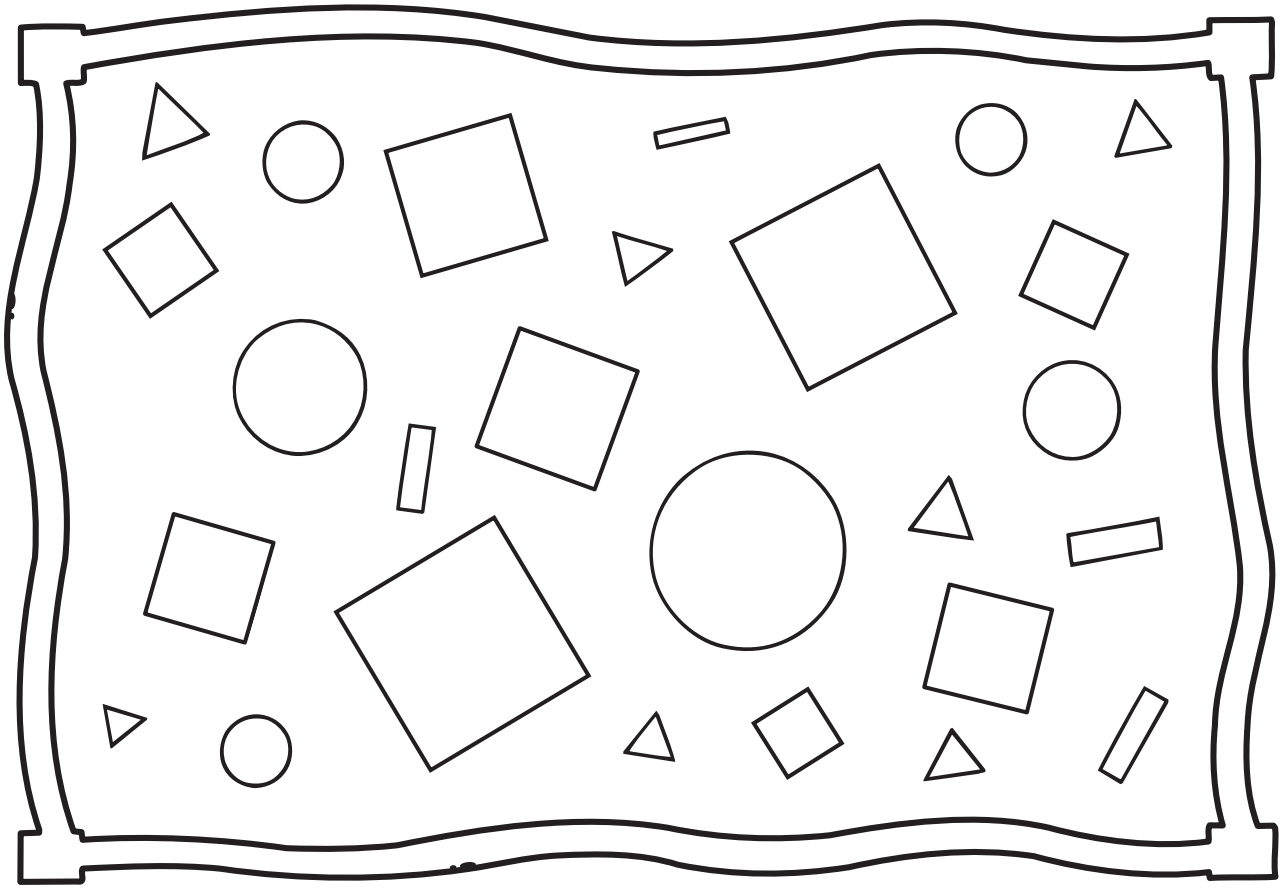

Count the shapes. Write how many.

1. How many ▭s? _____

2. How many △s? _____

3. How many ○s? _____

4. How many ▭s? _____

© Learning Horizons Inc.

Bar Graphs (I)

Name_____ Date_____

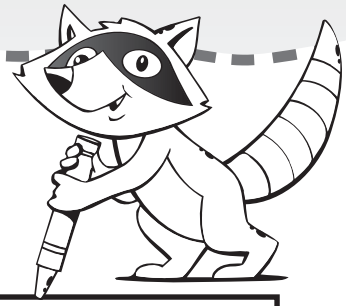

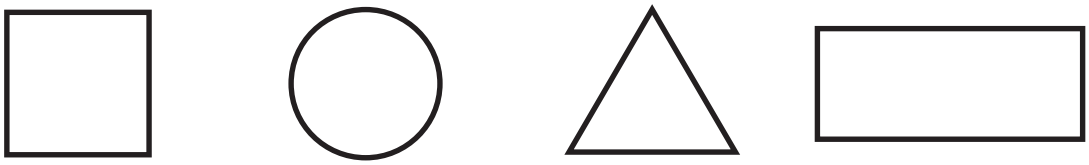

Color the graph.
Show how many of each shape you counted on page 1.

10				
9				
8				
7				
6				
5				
4				
3				
2				
1				

© Learning Horizons Inc.