ANGEL'S PUBLIC SCHOOL WISHES YOU

A

HAPPY NEW YEAR 2023

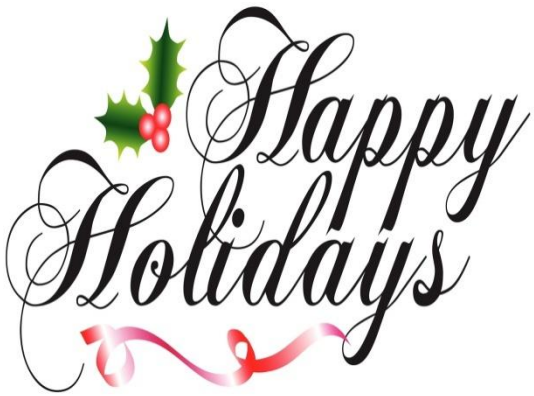

HOLIDAY HOMEWORK

Dear Parents,

The vacations are back again. It is the time to bond and spend quality time with your family and stay warm in this winter season. While you do so, also make it a point to share your childhood stories with them and keep those beautiful eyes away from electronic gadgets as much as possible. Along with creating memories do take out time for these fun holiday activities to keep them mentally active and curious.

Instructions:

1. Parents are requested to encourage their ward to do the homework independently. Original drawings/ illustrations and creative use of material, wherever required, will be appreciated.

2. The Holiday Homework has been designed to not burden the children with too many assignments and encourage practical learning and creative exhibition of their skills; thus providing ample time to students for leisure activities as well.

3. Worksheets should be done neatly.

4. Devote a fixed amount of time to your homework every day, so that it does not pile up.

5. All homework must be submitted by **Friday, January 6, 2023** to the respective teachers. All assignments are to be done in the school assignment file or as instructed.

6. The project assignment must be completed independently by the students; parents may provide assistance only wherever necessary.

7. A copy of the holiday homework will be available on the school web site : www.angels-school.com

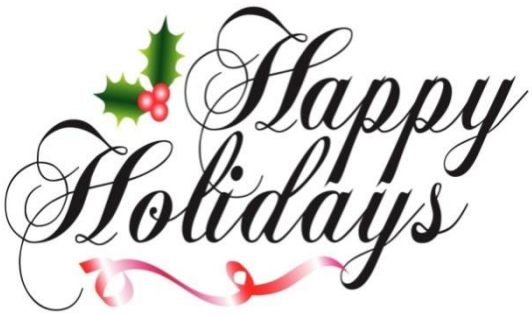

ANGEL'S PUBLIC SCHOOL

CLASS – I HOLIDAY HOMEWORK FOR WINTER VACATIONS SESSION 2022 – 23

SUBJECTS	SYLLABUS
English	**(1)** Complete the given worksheet. **[WORKSHEET ATTACHMENT – I]** **(2)** Complete the given worksheet. **[WORKSHEET ATTACHMENT – II]**
Hindi	**(1)** पौष्टिक भोजन हमारे लिए कैसे उपयोगी है। इय विष्य पर पाँच पंक्तियाँ लिखो। **(2)** Complete the given worksheet. **[WORKSHEET ATTACHMENT – III]** **(3)** Complete the given worksheet. **[WORKSHEET ATTACHMENT – IV]**
Maths	**(1) Project :-** Make a "Flower Clock"(picture given)using cardboard and coloured papers as shown in the picture. 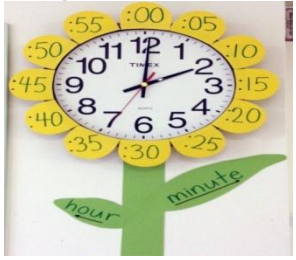 **(2)** Complete the given worksheet. **[WORKSHEET ATTACHMENT – V]** **(3)** Complete the given worksheet. **[WORKSHEET ATTACHMENT – VI]**
EVS	On a chart paper, collect and paste pictures of various things which we get from plants, material like paper, cotton, pulses etc. can also be pasted.
Art and Craft	Make an animal shaped paper mask with the help of A4 sheet and colourful papers. 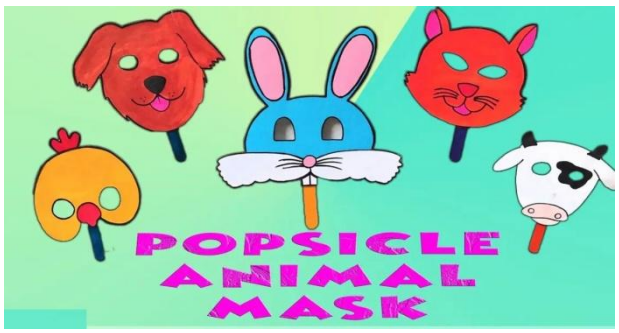

[WORKSHEET ATTACHMENT – I]

Describing Words

Describing words describe the size, colour, shape and other features of naming words.

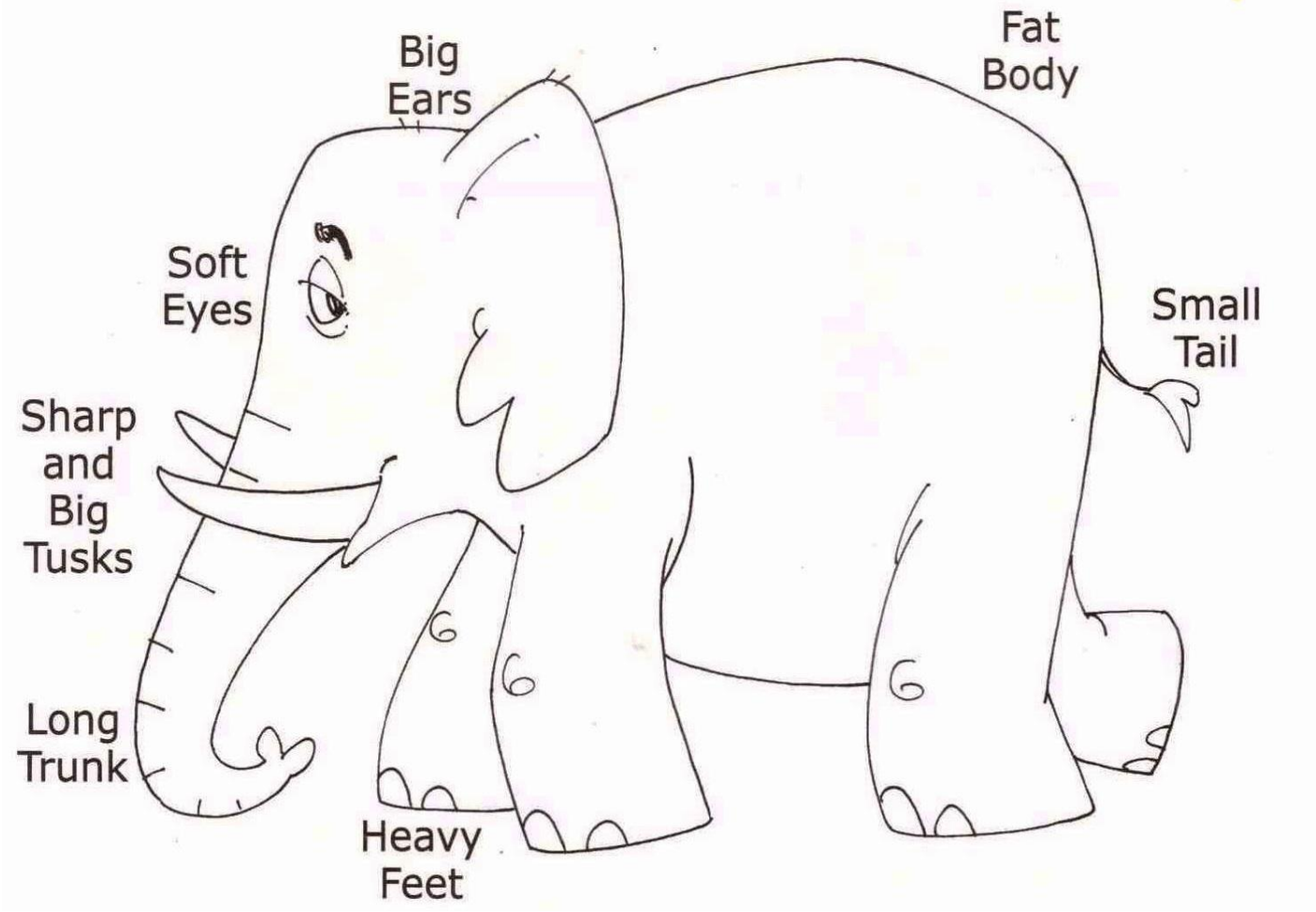

A. Circle the words that describe the elephant with blue and colour the elephant with brown.

[WORKSHEET ATTACHMENT – II]

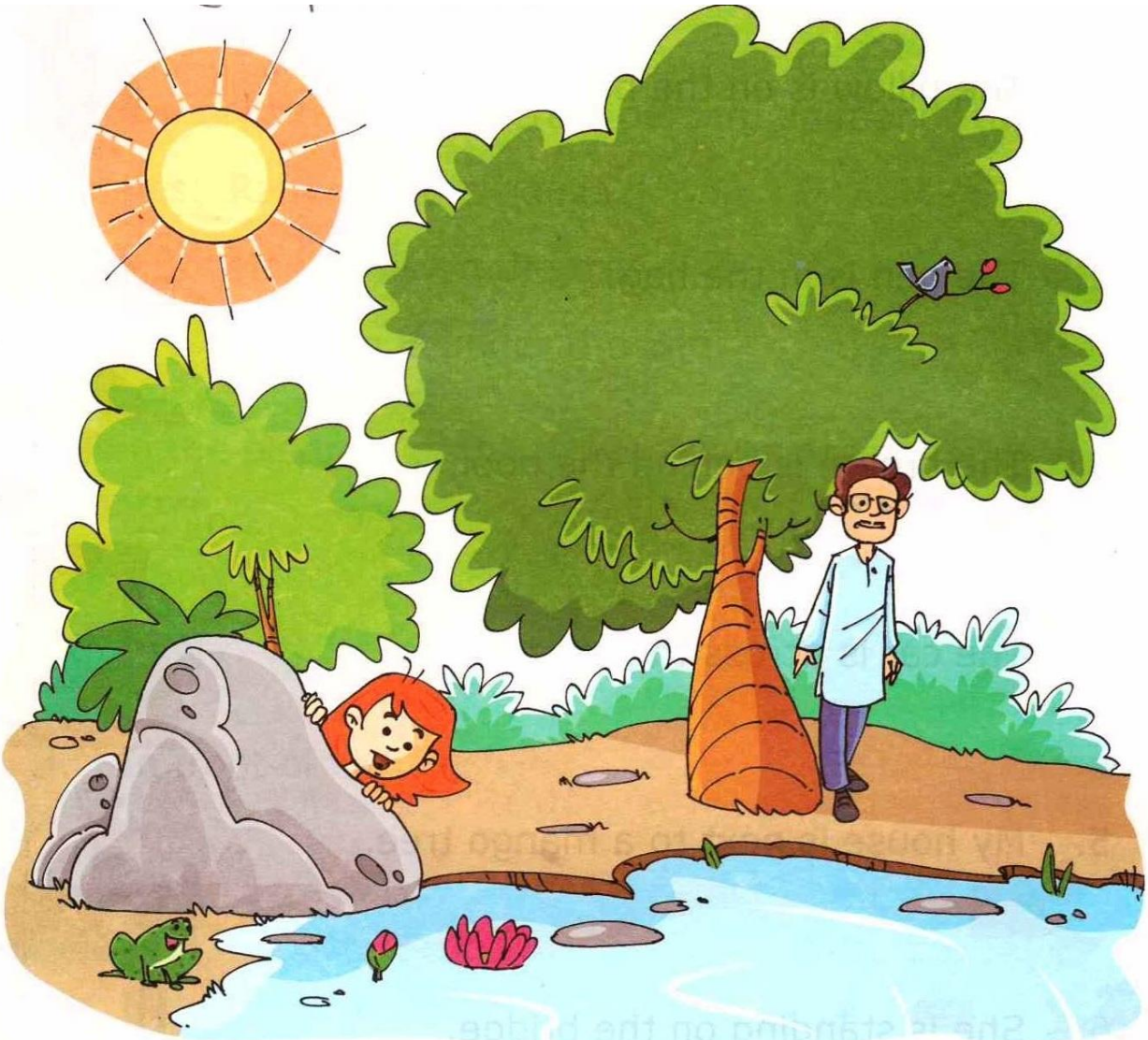

Look at the picture and fill in the blanks with position words. (Prepositions)

It is a hot day. The sun is shining _____ the sky. The bird is sitting _____ the branch of the tree. The man is feeling hot. He is standing _____ the tree. The frog is sitting _____ the pond. It will jump into the water. The girl is scared of the frog. She is hiding _____ the rock.

[WORKSHEET ATTACHMENT – III]

चित्र देखिए और उनके नाम लिखते समय बिंदु या चंद्रबिंदु में से किसका प्रयोग किया जाता है। रेखा द्वारा मिलाइए। चित्रों के नीचे उनके नाम भी लिखिए–

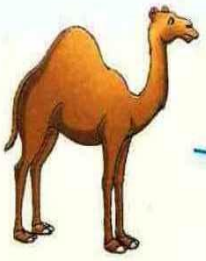

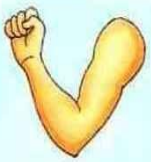

ं

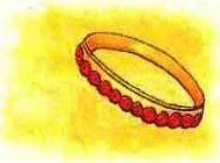

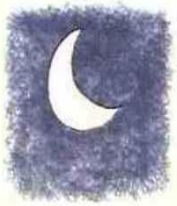

ँ

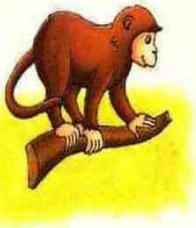

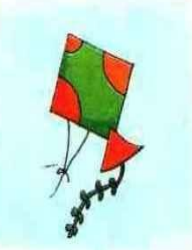

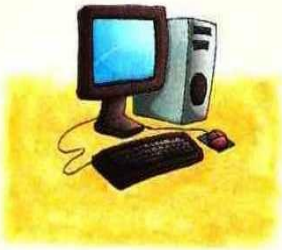

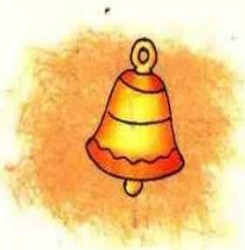

चाँद	बाँह	पतंग	घंटी	बंदर	ऊँट	कंगन	कंप्यूटर

[WORKSHEET ATTACHMENT – IV]

(1) पेड़ के अलग-अलग अंगों को पहचानिए व उनके नाम लिखिए–

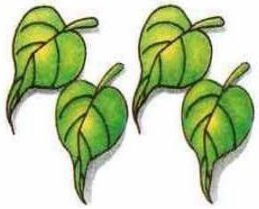

(क) _____

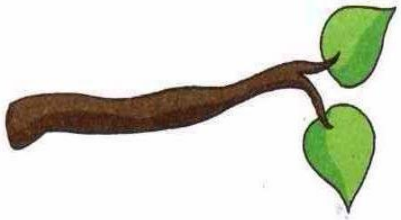

(ख) _____

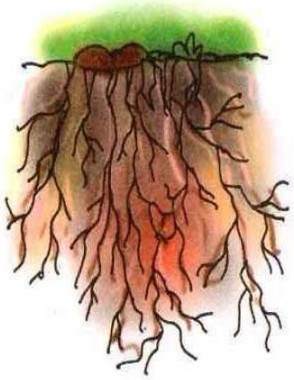

(ग) _____

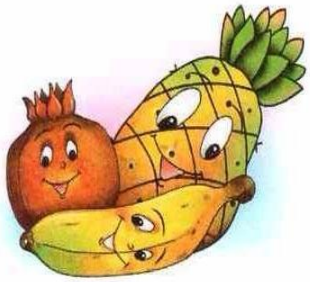

(घ) _____

(2) पेड़ों से हमें क्या-क्या प्राप्त होता है ? किन्हीं तीन चीजों के नाम लिखिए–

(क) _____ (ख) _____ (ग) _____

[WORKSHEET ATTACHMENT – V]

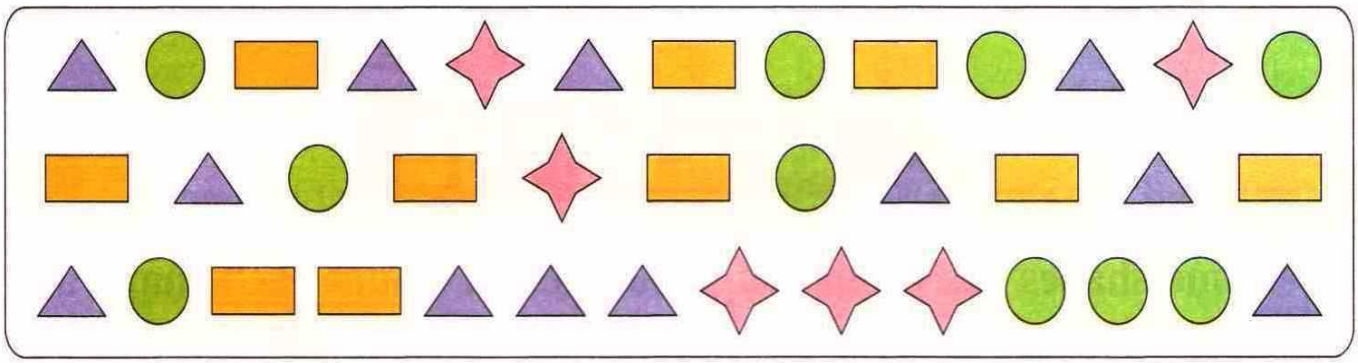

Some shapes are given in the box below. Count each shape and write its number in the given space.

(a) ▲ = ... (b) ● = ...

(c) ▬ = ... (d) ✦ = ...

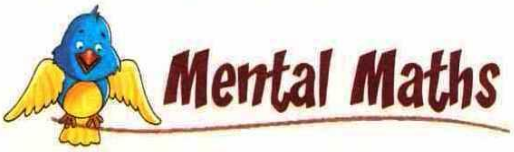

Trucks	Buses	Cars	Scooters	Bicycles
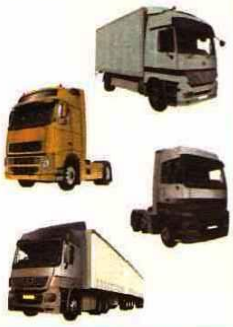	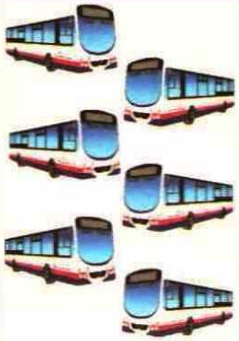	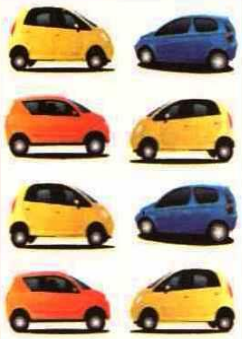	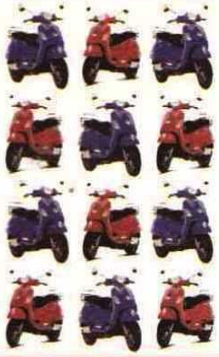	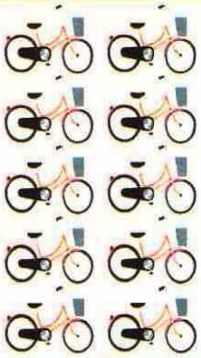
4	6	8	12	10

(a) Which vehicle is minimum in number? .....

(b) Which vehicle is maximum in number? .....

(c) How many more buses are there than trucks? .....

(d) How many more scooters are there than cars? .....

[WORKSHEET ATTACHMENT – VI]

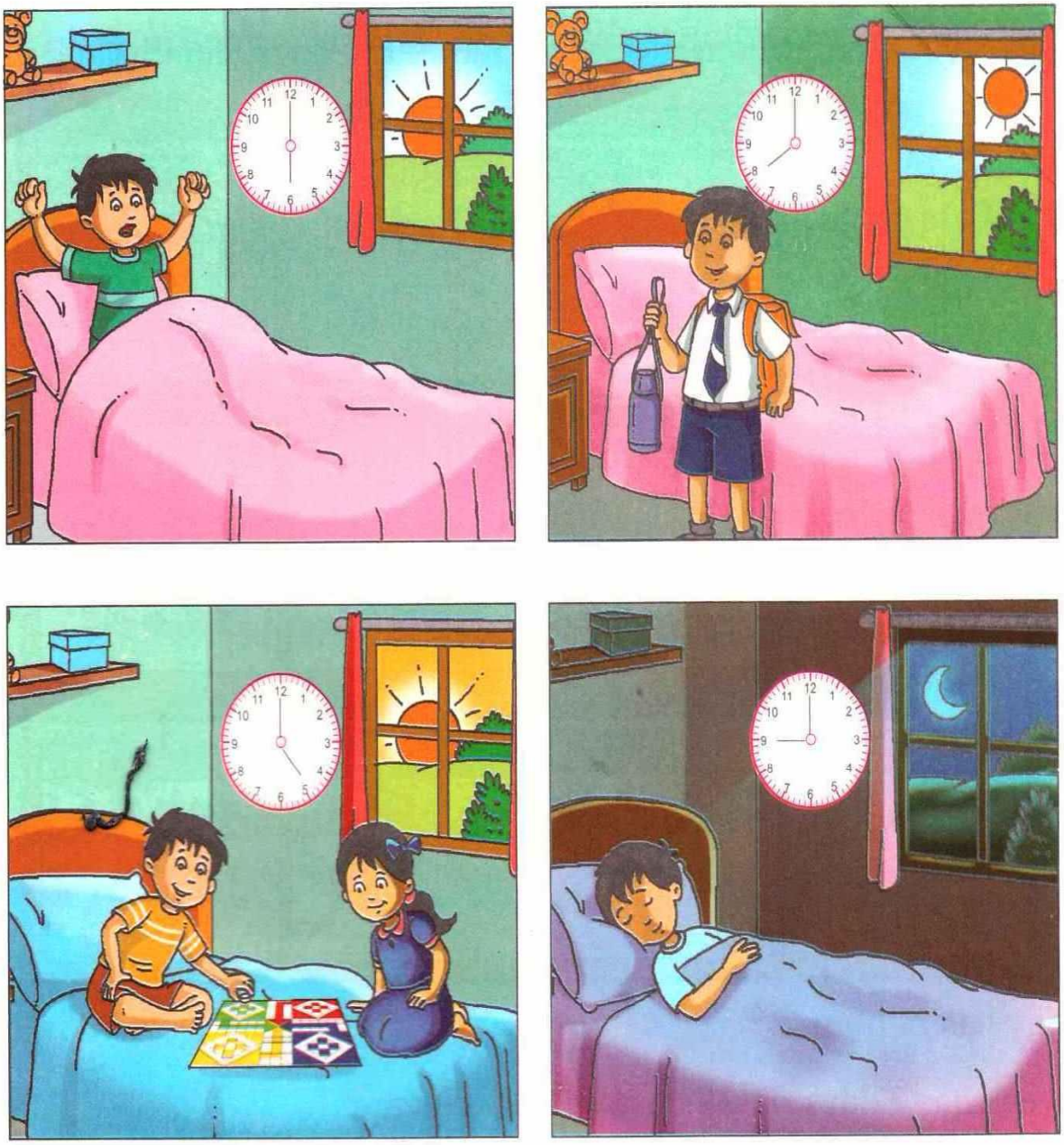

Look what Amar does during different times of the day.

Write the time.

- When does Amar get up?
- When does Amar go to school?
- When does Amar go to play?
- When does Amar go to bed?

FUN WORKSHEET

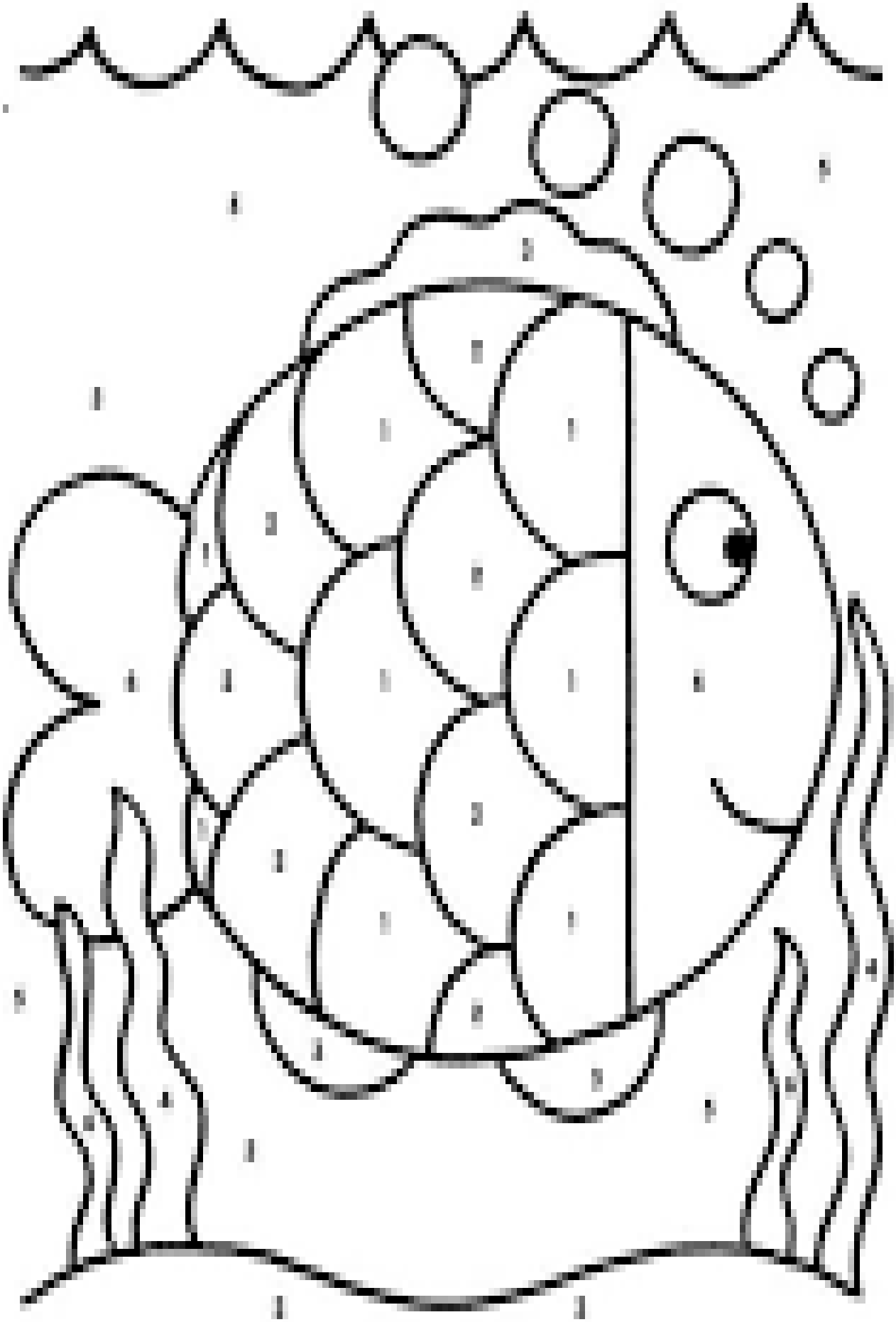