Name: Date:

1. Dan has made a number

Hundreds	Tens	Ones
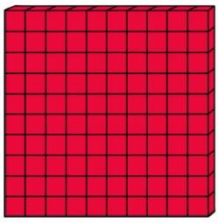	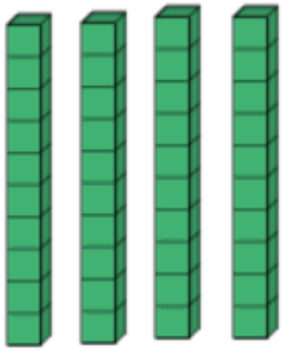	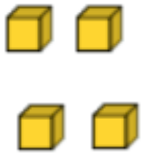

What number has Dan made?

Is the number odd or even?

2. Timmy has made a number

Hundreds	Tens	Ones
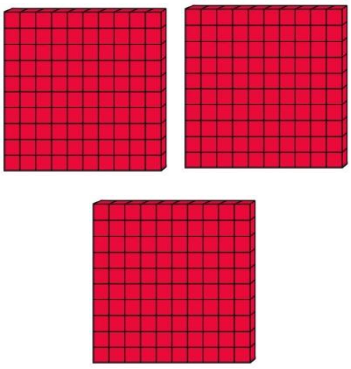	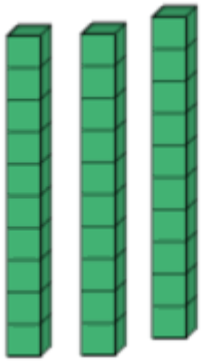	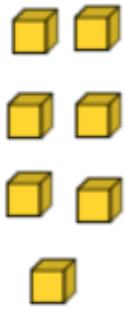

What number has Timmy made?

Is the number odd or even?

Copyright © 2022

Bright Sparks Education Centre

Name: Date:

3. Sam has made a number

Hundreds	Tens	Ones
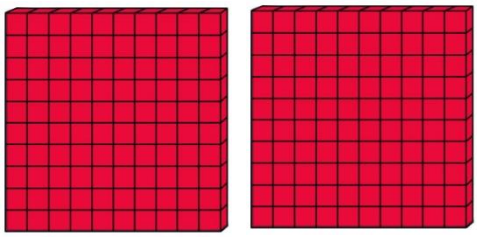	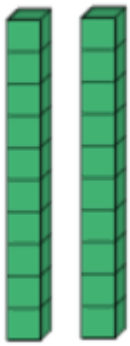	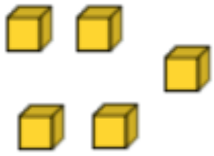

What number has Sam made?

Is the number odd or even?

4. Jim has made a number

Hundreds	Tens	Ones
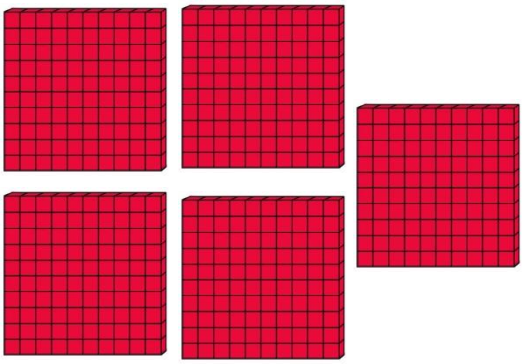	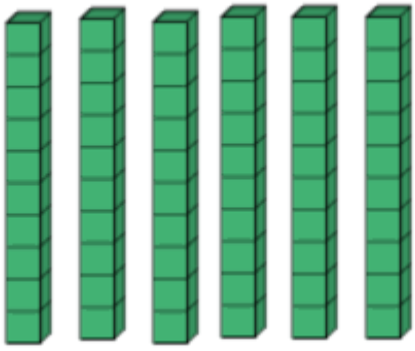	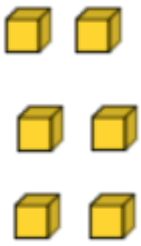

What number has Jim made?

Is the number odd or even?

Copyright © 2022

Bright Sparks Education Centre

Name: Date:

5. Daisy has made a number

Hundreds	Tens	Ones
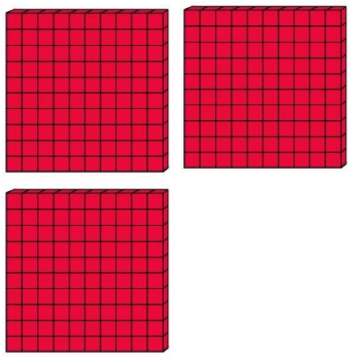	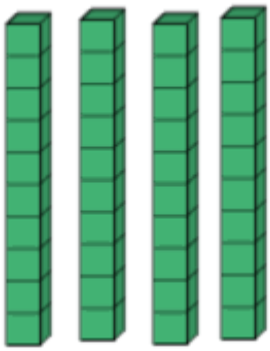	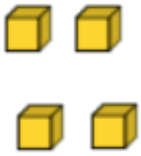

What number has Daisy made?

Is the number odd or even?

How do you know?

Copyright © 2022

Bright Sparks Education Centre

Name: Date:

Answers:

1) 144

Even

2) 337

Odd

3) 225

Odd

4) 566

Even

5) 344

Even

Because the number is divisible by 2

Copyright © 2022