Name: Date:

| Thousands | Hundreds | Tens | Ones |
|---|---|---|---|
| 1000 1000 | 100 | | 1 1 |

1a. What number is shown on the place value chart?

1b. Draw more counters to make the number 4206

| Thousands | Hundreds | Tens | Ones |
|---|---|---|---|
| 1000 1000 1000 1000 | 100 100 100 | 10 10 10 10 10 | 1 1 1 |

2a. What number is shown on the place value chart?

2b. Draw more counters to make the number 6678

| Thousands | Hundreds | Tens | Ones |
|---|---|---|---|
| 1000 1000 1000 | 100 100 100 100 100 100 | 10 10 10 | 1 1 1 1 |

3a. What number is shown on the place value chart?

3b. Draw more counters to make the number 4666

Copyright © 2022

Bright Sparks Education Centre