Name: _____ Date: _____

Observing Magnetic Fields

Identify the different types of magnets that you observe and draw a picture of their magnetic fields.

Magnet Type: _____

Magnet Type: _____

Magnet Type: _____

Magnet Type: _____

What parts of the magnetic field are the strongest? How can you tell?

What happens to magnetic fields when the poles of two magnets are placed near each other?